केंद्रीय विद्यालय संगठन, मुंबई संभाग

KENDRIYA VIDYALAYA SANGATHAN
MUMBAI REGION

तत् त्वं पूषन् अपावृणु
केन्द्रीय विद्यालय संगठन

EVS

GRADED WORKSHEETS

CLASS: II

SESSION: 2022-2023

****** CHIEF PATRON ******

Ms. NIDHI PANDEY, IIS

COMMISSIONER, KVS (HQ), NEW DELHI

***** PATRONS *****

Sh. N R MURALI
JOINT COMMISSIONER

Ms. AJEETA LONGJAM, IFS
JOINT COMMISSIONER

Dr. JAIDEEP DAS
JOINT COMMISSIONER

Dr. P DEVAKUMAR
JOINT COMMISSIONER

Ms. CHANDANA MANDAL
JOINT COMMISSIONER

Ms. SONA SETH
DEPUTY COMMISSIONER
KVS MUMBAI REGION

Mr. S V JOGALEKAR
ASSISSTANT COMMISSIONER
KVS MUMBAI REGION

*** COORDINATOR ***

Ms. SUREKHA NARKE
HM, KV GANESHKHIND, PUNE

TEAM OF EVS GRADED WORKSHEET

CLASS 2

SR. NO.	NAME	DES.	KV NAME	LESSONS
1	MR. J. J. BHATIA	HM	KV OF BHANDARA	1. My family
2	MR. MAROTI RANGATWAR	PRT	KV CHANDRAPUR	2. Festivals and Skills
3	MR. SANGAPAL WAGHMARE	PRT	KV WARDHA	
4	MR. AJAY NASARE	HM	KV AMBAJHARI	3. Our body
5	MR. ANSARI	PRT	KV NEW MAJRI	4. Food we eat
6	MS. SHELAR	PRT	KV VRDE AHMEDNAGAR	
7	MS. SONIKA	PRT	KV PONDA	
8	MR. SANJAY PATIL	HM	KV NO 2 AFS, PUNE	5. Water
9	MS. YASHODHARA U B	PRT	KV NO 2 AFS, PUNE	6. Our houses
10	MS KAVITA KHARE	PRT	KV NO 1 AFS, PUNE	
11	MS. SILVINA	PRT	KV MANDAVI	
12	MR. ARVIND	PRT	KV MUDKHED	
13	MR. SURESH NARHIRE	HM	KV OF BHUSAWAL	7.Occupations
14	MS. ARCHANA YAWATKAR	PRT	KV VARANGAON	8. Places of worship
15	MS. PAMA AHIRE	PRT	KV ISP NASHIK	
16	MR. SAGAR HOLE	PRT	KV KC MANMAD	
17	MR. YOGESH JADHAV	HM	KV NAD, KARANJA	9. Transport and means of communication
18	MS. SOOD	PRT	KV AMBERNATH	10. Clothes we wear
19	MS. SEEMA	PRT	KV MIRC AHMEDNAGAR	
20	MR. KIRAN PATIL	PRT	KV AFS 2, THANE	
21	MR. T. RAM	HM	KV AMBARNATH 1	11. Plants
22	MR. J. P. CHAUDHARI	HM	KV NO 3 COLABA	12. Animals
23	MS. KARUNA SINGH	PRT	KV IIT PAWAI	13. Air
24	MS. REETA JARVAL	PRT	KV BHANDUP 1	
25	MS. SABIHA S	HM	KV SOLAPUR	14. Living and non-living things
26	MS. PRIYANKA DAHIYA	PRT	KV ONGC PANVEL	15. Our Country: India
27	MR. PRAKASH SHIRSAT	PRT	KV AHMEDNAGAR 1	16 Our planet Earth
28	MR. NIVRUTTI SOLANKI	PRT	KV AURANGABAD 2	
29	MR. RANJIT HAJARE	PRT	KV SOLAPUR	
30	MS. MADHAVI RANADE	HM	KV CRPF, NAGPUR	17. Re-creation
31	MS. DEEPALI PATIL	PRT	KV PULGAON	18. Safety Rules
32	MS. SUMATHI MADHAVAN	PRT	KV KOLIWADA	19. Map reading
33	MR. SOPAN INGALE	PRT	KV WASHIM	

TEAM OF MODERATION

SR. NO.	NAME	DESG. & KV NAME	LESSONS
1.	MR. SANJAY PATIL	KV NO 2 AFS, PUNE	LESSONS 01 TO 02
2.	MR. PRABIR NAG	KV OF DEHU ROAD PUNE	LESSONS 03 TO 04
3.	MR. SURESH NARHIRE	KV OF BHUSAWAL	LESSONS 05 TO 06
4.	MR.T.RAM	KV AMBARNATH 1	LESSONS 07 TO 08
5.	MS. SABIHA S	KV SOLAPUR	LESSONS 09 TO 10
6.	MS. NANDA INGOLE	KV KAMAPTEE	LESSONS 11 TO 13
7.	MS. MADHAVI RANADE	KV CRPF NAGPUR	LESSONS 14 TO 16
8.	MR. J. J. BHATIA	KV OF BHANDARA	LESSONS 17 TO 19

COMPILED BY

SR. NO.	NAME	DESG. & KV NAME
1.	Mrs. APARNA MEDHI	H.M.K.V.NDA
2.	Mrs. KARUNA TORANE	PRT, K.V.NDA
3.	Mrs. VARSHA WAGHMARE	PRT, K.V.NDA

TECHNICAL EXPERTS

SR. NO.	NAME	DESG. & KV NAME
1.	MR. GORAKH MUSALE	HM, KV RHE PUNE
2.	MR. RAMNATH PANKHADE	PRT, KV GANESHKHIND

INDEX

SR. NO.	LESSON NAME	CONCEPT	PAGE NO.
1	**1. My family** Family and Friends	1.1 Me and My…. 1.2 Types of family 1.3 Importance of family members 1.4 Duties of family members	
2	**2. Festivals and Skills** Relationships	2.1 Days we celebrate 2.2 Harvest festivals 2.3 Religious festivals 2.4 Festivals and social skills 2.5 Festivals and creative skills 2.6 Festivals and emotional skills	
3	**3. Our body** Relationships	3.1 Our amazing body - Internal and External body parts 3.2 Sense organs and their functions. 3.3 Healthy body 3.4 Unhealthy body 3.5 Health and hygiene	
4	**4. Food we eat** Food	4.1 Food: Meaning/ Concept 4.2 Importance of food 4.3 Timing of food (Breakfast, Lunch, Dinner) 4.4 Good eating habits 4.5 Cooked food items 4.6 Raw food items **4.7 Body building, energy giving and protective food** 4.8 Sources of food – Animal and Plants	
5	**5. Water** Water	5.1 Drinking water sources 5.2 Salty water sources 5.3 Importance of water (plants, animals, human beings) 5.4 Methods of saving water 5.5 Safety measures while handling water	

6	**6. Our houses** Shelter	6.1 Concept: House and Home 6.2 Need of houses (Animals, Birds, Human beings) 6.3 Types of houses (pucca and kuchcha) 6.4 Material used for houses 6.5 Parts of a house 6.6 Qualities of good house	
7	**7.Occupations** Things we do	7.1 Occupation: Concept/ meaning 7.2 Different occupations and their work places 7.3 Dignity of Labour 7.4 Occupations and tools used by them	
8	**8. Places of worship**	8.1 Different places of worship 8.2 Religions and prayers 8.3 Holy books of different religions 8.4 Importance of worship	
9	**9. Transport and means of communicatio n** Travel	9.1 Types of transport based on wheels, speed fuel 9.2 Importance of means of transport 9.3 Means of communication: Concept and examples 9.4 Importance of means of communication.	
10	**10. Clothes we wear** Shelter	10.1 Types of clothing (summer, winter, rainy) 10.2 Material used to make clothes (summer, winter, rainy) 10.3 Indian traditional clothes 10.4 Uniform: Concept and examples	
11	**11. Plants** Plants	11.1 Importance of plants 11.2 Types of plants (trees, shrubs, herbs, climbers, creepers) 11.3 Medicinal plants 11.4 Care of plants	
12	**12. Animals** Animals	12.1 Land animals 12.2 Water animals 12.3 Animals and their young ones 12.4 Animals and their sounds 12.5 Animals and their homes	

13	13. Air Air	13.1 Uses of air 13.2 Fresh air 13.3 Dirty air (causes, effects and remedies)	
14	**14. Living and non-living things** Animals	14.1 Characteristics of Living things 14.2 Characteristics of non-living things	
15	**15. Our Country: India** Shelter	15.1 National flag 15.2 National anthem 15.3 National currency 15.4 National festivals 15.5 National fruit 15.6 National flower 15.7 National animal 15.8 National bird	
16	**16 Our planet Earth** Shelter	16.1 Earth: Land and Water 16.2 Earth: Physical features (Plains, Mountains, Hills, Rivers, Lakes, Seas and Oceans, Deserts)	
17	**17. Re-creation** Things we make and do	17.1 Recreation: Concept / meaning 17.2 Recreational activities (games, good hobbies, Celebrations, Group activities)	
18	**18. Safety Rules** Shelter	18.1 Safety at Home 18.2 Safety in the school 18.2 Safety on the Road (Traffic rules, Zebra crossing)	
19	**19. Map reading** Travel	19.1 Main directions 19.2 Map: Concept 19.3 Directions on the map	

KENDRIYA VIDYALAYA SANGATHAN, MUMBAI REGION

GRADED WORKSHEET

CLASS: 2 **SUBJECT : EVS** **CHALLENGE : A**

Name of the KV :- _____Lesson : MY FAMILY

Name of the Student: _____Roll No.: -_____Section: _____

Date:_____ **Sign of Teacher : _____**

Q.1.

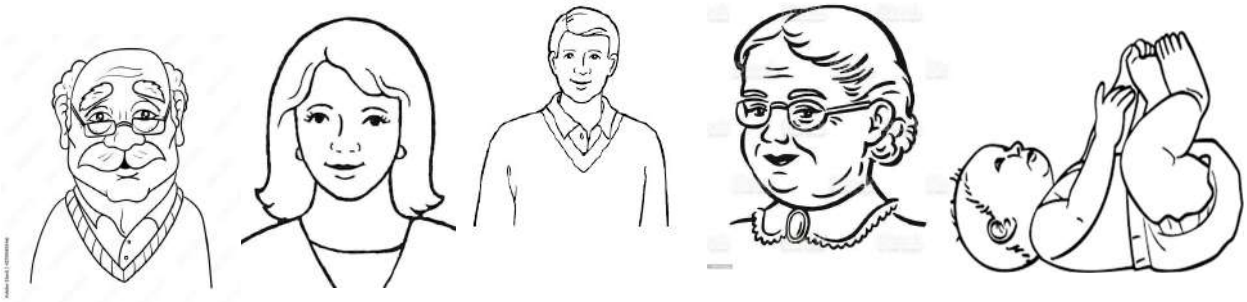

Match the pairs.

Father	Grandfather	Grandmother	Mother	Baby

Q.2. Fill in the blanks-(uncle, mother, father , aunt)

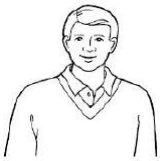

Father's brother is your…… .

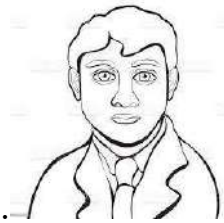

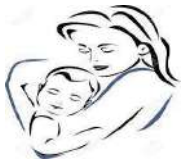

Mother's sister is your ……

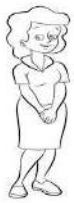

Q.3.

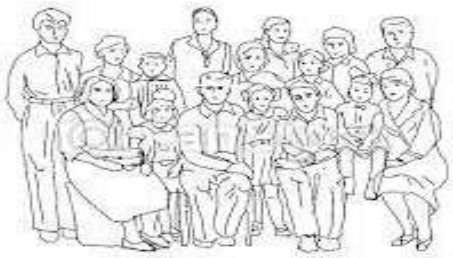

In a family there are following members-
Father, Mother, four children, grandmother, grandfather, uncle aunt.

i) Total members in the family are-…….

ii) It is a …….. family. (small/ large)

Q.4

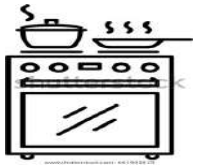

In your family who -

i) Cooks food …….. (Father/ Mother)

ii)

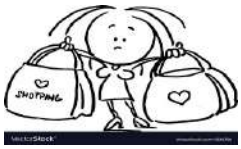

Takes you out for shopping …….. (Father/ Mother)

iii)

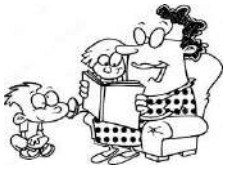

Tells you stories ……Father/Mother/Grandparents)

Q.5

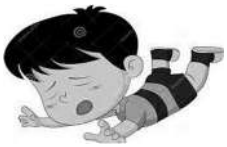

You are playing in a garden. If you fell down and get hurt who will first rush to help you.

FRIEND MOTHER BALLOON MAN

KENDRIYA VIDYALAYA SANGATHAN, MUMBAI REGION

GRADED WORKSHEET

CLASS: 2 **SUBJECT : EVS** **CHALLENGE - B**

Name of the KV :- _____Lesson : MY FAMILY

Name of the Student: _____Roll No.: -_____Section: _____

Date:_____ **Sign of Teacher : _____**

Q.1. Match the followings:

Uncle's sister.	Siblings 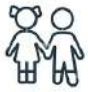
Father's mother.	Parents 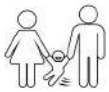
Mother's brother	Aunt 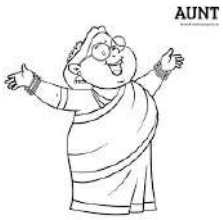
Father & mother.	Grandmother 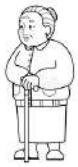
Brothers & sisters.	Uncle

Q.2. Fill in the blanks with help of given words.
(help, small, love, joint)

a.

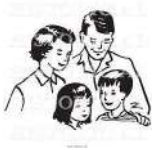

The family with only parents & children is known as _____family.

b.

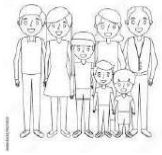

The family with more than one family is known as _____ family.

c. We get _____ from our family.

d. We should _____ our grandparents.

Q.3. Find & mark the family members words in given square grid.

M	N	K	I	N	A	U	N	T	D	V
Y	I	U	T	K	L	T	Y	F	R	E
S	V	N	E	P	E	R	S	A	O	B
E	A	C	A	A	S	I	S	T	E	R
L	E	L	T	E	V	A	H	H	N	O
F	T	E	H	S	T	R	O	E	N	T
A	S	C	M	O	T	H	E	R	G	H
D	I	S	L	U	T	I	M	R	P	E
G	R	A	N	D	M	O	T	H	E	R
G	R	A	N	D	F	A	T	H	E	R

MYSELF
GRANDMOTHER
GRANDFATHER
UNCLE
FATHER
BROTHER

Q.4 Rohit is 12 years old. His younger sister Rani is 2 years smaller than him.

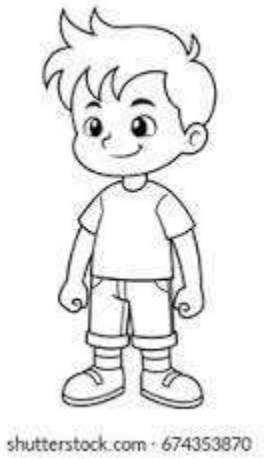

Rohit- 12 years

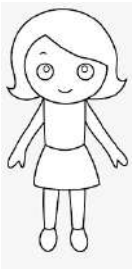

Rani 2 years smaller than Rohit

So, Rani is ……..years old.

Q.5 A family works like a team. Write in your family who –
Father/Mother/Grandparents

i) Cooks food …….. 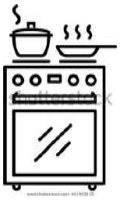

ii) Takes you out for shopping ……..

iii) Tells you stories …… 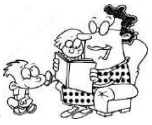

KENDRIYA VIDYALAYA SANGATHAN, MUMBAI REGION

GRADED WORKSHEET

CLASS: 2 SUBJECT : EVS CHALLENGE -C

Name of the KV :- _____Lesson : MY FAMILY

Name of the Student: _____Roll No.: -_____Section: _____

Date:_____ Sign of Teacher : _____

Q.1. Fill the blanks to show relations-

a) Father's mother - G……..

b) Mother's Sister- A…….

c) Uncle's Son- C…….

d) Father's Daughter S……..

Q.2 Rohan has a small family. Guess how many members are there in his family.

a) 12 b) 4 c) 10

Q. 3

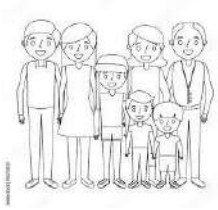

Rani has a joint family. Guess few family members with whom she lives.

……. ……

…….. …….

Q.4 You went out for playing with your friends. If you are late then …… starts worrying.

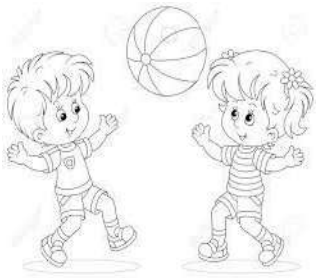

a) Neighbour b) Milkman c) Mother

Q.5 Ashok wants to help his family members. Write any two ways by which he can do so.

For ex. By keeping his room clean.

……..

……

Q.6

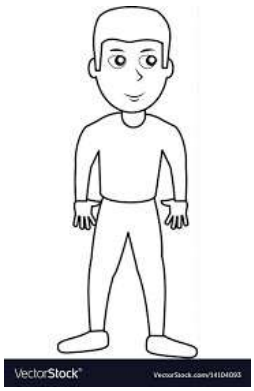

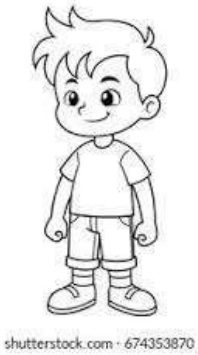

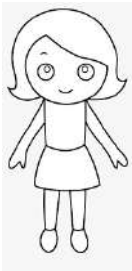

Rohit is 12 years old. His younger sister Rani is 2 years smaller than him. He also has a elder brother Sunil.

SUNIL	ROHIT	RANI
Elder brother	12 years	2 years smaller

So,

Rohit is ……. years old.

Rani is …….years old.

Sunil is …….. years old. (12, less than 12 , more than 12)

Q.7 Tell about your family-

In your family

i) Who teaches you good habit-……

ii) Who takes you for shopping/ picnic- ……..

iii) Who cooks food- ……..

KENDRIYA VIDYALAYA SANGATHAN, MUMBAI REGION

GRADED WORKSHEET

CLASS: 2 **SUBJECT : EVS** **CHALLENGE -A**

Name of the KV :- _____Lesson : FESTIVALS AND SKILLS

Name of the Student: _____Roll No.: -_____Section: _____

Date:_____ **Sign of Teacher : _____**

Q.1.

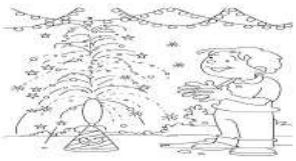

Fill in the blanks.

1. ……. is a festival of lights.

   (HOLI / DIWALI/POLA)

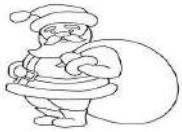

2. On ……. Santa brings gifts for children.

   (HOLI/ DIWALI/ CHRISTMAS)

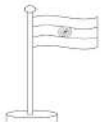

3. Independence Day is celebrated on ……. Every year.

   (26 January, 15 August, 26 August)

Q.2.Identify the following pictures of festivals and Tick (v) their name.

1. 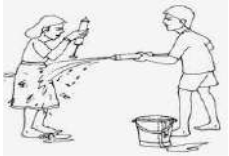 COLOURS (Dusshera/ Diwali/ Holi)

2. 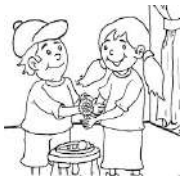 BROTHER-SISTER (Dusshera/ Raksha Bandhan / Holi)

Q.3. Fill in the blanks with the correct words.

1. National Festival is celebrated by …… (all , some people)

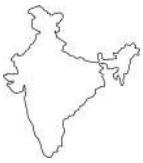

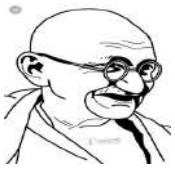

2. …….. is known as father of nation.

(Lal Bahadur Shastri /Mahatma Gandhi / Jawaharlal Nehru)

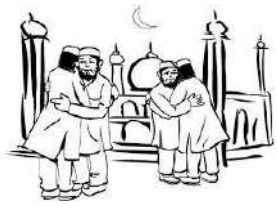

3. On …… special prayer is done in Mosque.
(Christmas / Diwali / Eid)

Q.4. Select the things which are related with festivals.

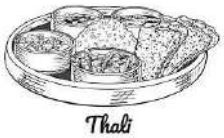

Special food

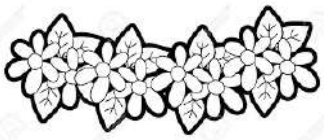

decoration

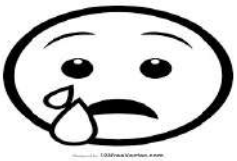

crying

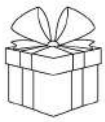

gifts

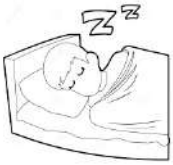

sleep

KENDRIYA VIDYALAYA SANGATHAN, MUMBAI REGION

GRADED WORKSHEET

CLASS: 2 **SUBJECT : EVS** **CHALLENGE -B**

Name of the KV :- _____**Lesson : FESTIVALS AND SKILLS**

Name of the Student: _____**Roll No.:** -_____**Section**: _____

Date:_____ **Sign of Teacher :** _____

Q1. Name the following

(a) We decorate it during Christmas. 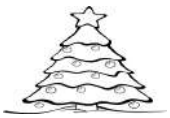

C			I					T			E

(b) We light this on Diwali night. 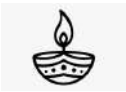

D			A

(c) People burst crackers during this festival. 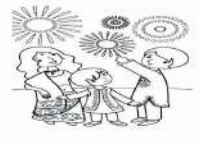

D					I

(d) People do special namaaz on this festival day. 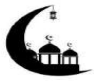 _____

E		D

(e) During Christmas time he comes with lots of gifts 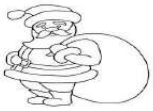

S				A				S

Q.2 Rani is confused with dates of some festivals, please help her to complete the information.

(2nd October, 5th September, 15th August, 14th November)

Festival	**Date**
a) Teacher's Day	…….
b) Children's Day	…….
c) Independence Day	……..
d) Gandhi Jayanti	……

Q.3 Write the month of your birthday and mention important festivals which fall in that month.

My birthday falls on ……. (month)

Main festivals ……

Q.4. Guess the correct festival.

1) Festival of light :- _____

2) Festival of colours :- _____

3) Festival of brother and sister :- _____

4) Festival of Santa Claus :-_____

KENDRIYA VIDYALAYA SANGATHAN, MUMBAI REGION

GRADED WORKSHEET

CLASS: 2 **SUBJECT : EVS** **CHALLENGE -C**

Name of the KV :- _____**Lesson : FESTIVALS AND SKILLS**

Name of the Student: _____**Roll No.:** -_____**Section**: _____

Date:_____ **Sign of Teacher :** _____

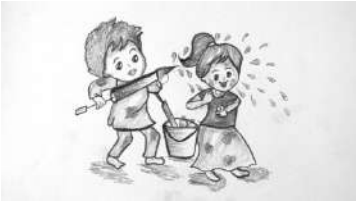

A. Choose the correct answers :-

1. Holi is known as:

(f) Vijayadashami b) Navratri c) Festival of colours

2. Laxmi Pujan is done on :

(a) Diwali b) Holi c) Dussehra

3.The Independence Day is a :

(a) Religious Festival b) National Festival c) Harvest Festival

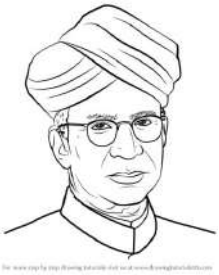

4. On 5 September, birthday of Dr. Radhakrishnan is observed as –

(a) Green day b) Teachers day c) Fun Day

B. Fill in the blanks using correct word given in the help box.

Help box : ***Ramlila*** ***Ramazan*** ***light*** ***Lord Buddha***

1.

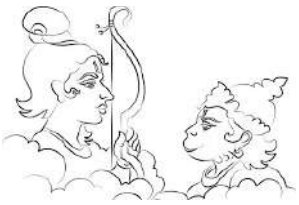

Diwali is also called the festivals of_____.

2.

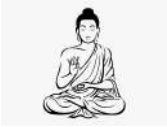

_____Is performed during Dussehra.

3.

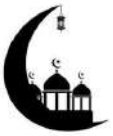

Buddha Purnima is the birth anniversary of_____.

4. The month of fasting for Muslims is called _____

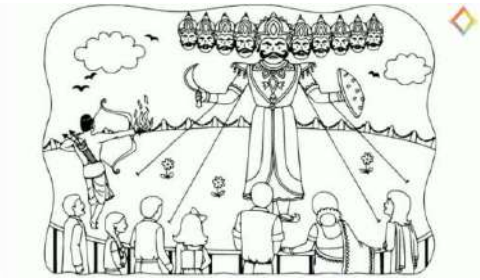

C. Write True or False:-

1. Effigy (putla) of Ravana is burnt on Vijayadashami. _____

2. People play with colours on Diwali. _____

3. Guru ka Langar is a feature of Gurudwaras. _____

4.

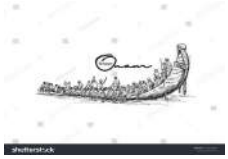

Which festival is famous for the snake boat race?

Ans) _____

D. Answer the following questions:

Q1.) Which national Festival was celebrated as 'Azadi Ka Amrit Mahotsav' recently?

Ans)_ _____

Q.2 You have to make preparations for your favourite festival.

Name your favourite festival- …….

Write the preparations you will make for the festival and draw a picture too.

……

……

Q.3 Write the month of your birthday and mention important festivals

which fall in that month.

My birthday falls on ……. (month)

Main festivals -……

KENDRIYA VIDYALAYA SANGATHAN, MUMBAI REGION
GRADED WORKSHEET

CLASS: 2 SUBJECT : EVS CHALLENGE – A

Name of the KV :- _____Lesson : OUR BODY
Name of the Student: _____Roll No.: -_____Section: _____

Date:_____ Sign of Teacher : _____

1.

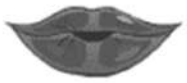

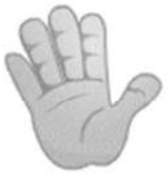

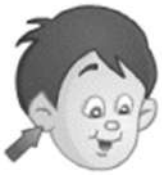

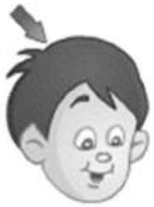

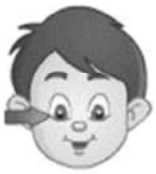

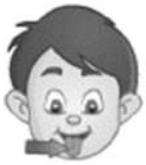

Match name of the body parts with the correct picture:

- Ear
- Tongue
- Lip
- Head
- Hand
- Eye

2.

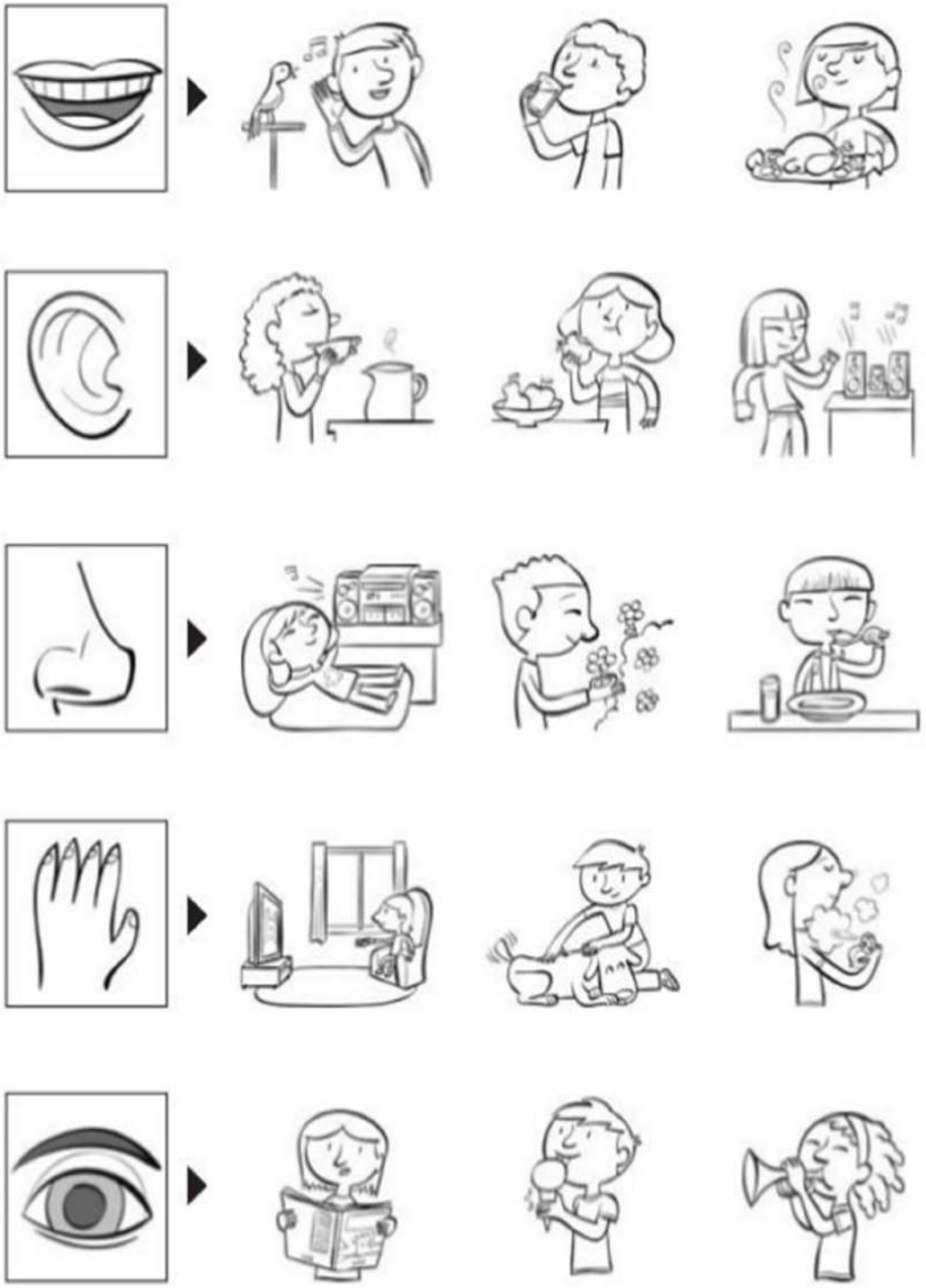

Circle the activity for which these sense organs will be used:

REFORÇ

KENDRIYA VIDYALAYA SANGATHAN, MUMBAI REGION
GRADED WORKSHEET
CLASS: 2 SUBJECT : EVS CHALLENGE – B

Name of the KV :- _____Lesson : OUR BODY

Name of the Student: _____Roll No.: -_____Section: _____

Date:_____ Sign of Teacher : _____

Q.1.Choose the correct answer and write in the blanks :

a) We have …… sense organs. (five / seven)

b) We can see with our ……. (eyes/ears)

c) We can ……. With our nose . (smell/hear)

d) We listen to music with our …….. (nose/ears)

e) We can ……. Ice cream with our tongue .(see / feel)

Q.2.

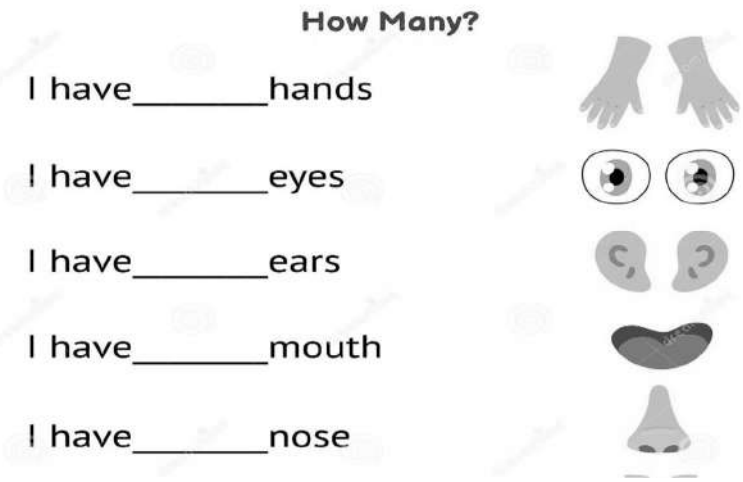

Write the correct numbers of body parts .

Q.3. Classify the following in internal and external body parts in the table :

EYES , NOSE , STOMACH , TONGUE , HEAD , FINGERS, LUNGS , TEETH , HAND ,LEGS

INTERNAL BODY PARTS	EXTERNAL BODY PARTS

Q.4.

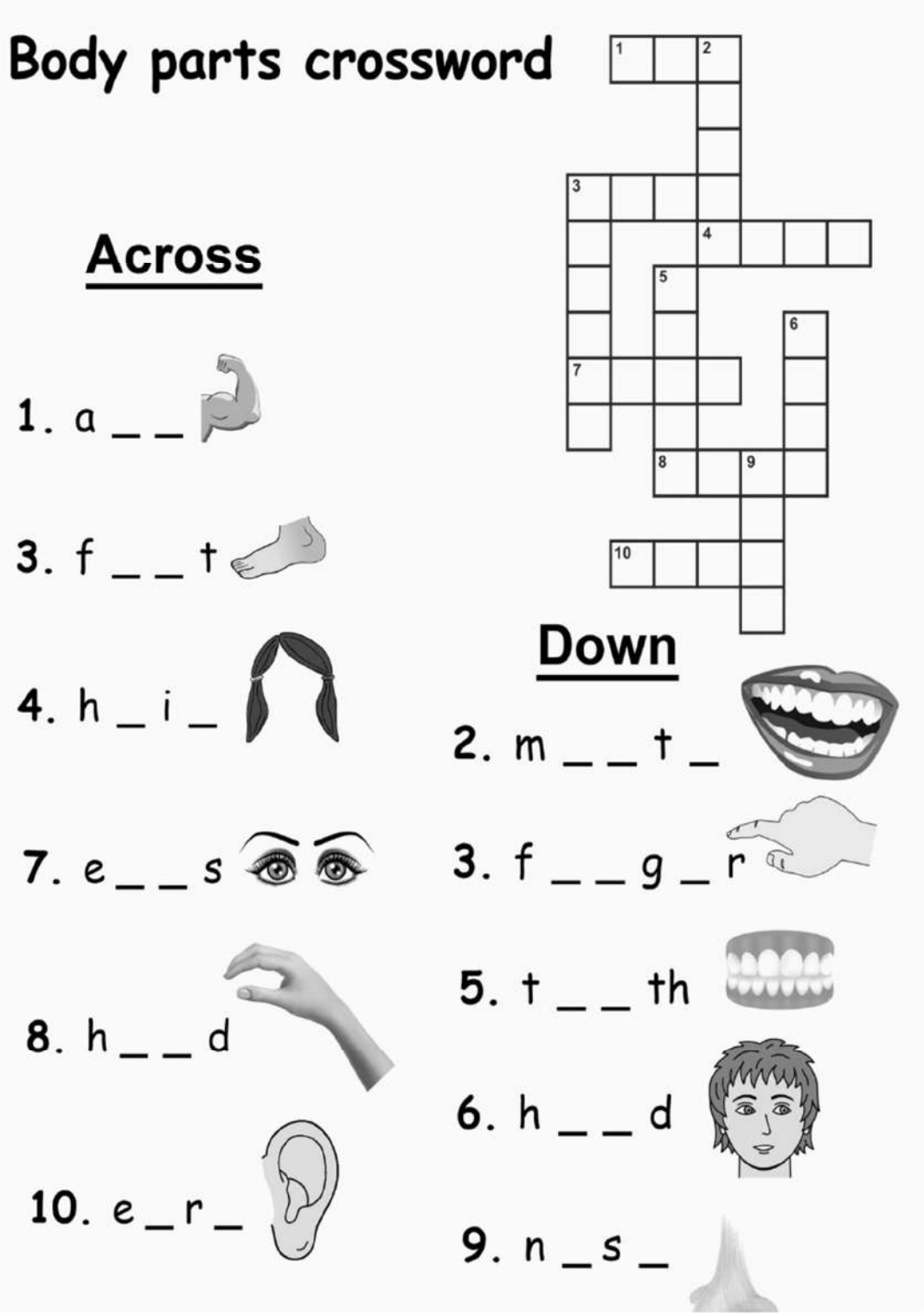

Solve the crossword puzzles of body parts :

KENDRIYA VIDYALAYA SANGATHAN, MUMBAI REGION
GRADED WORKSHEET
CLASS: 2 SUBJECT : EVS CHALLENGE – C

Name of the KV :- _____Lesson : OUR BODY

Name of the Student: _____Roll No.: -_____Section: _____

Date:_____ Sign of Teacher : _____

Q1) Choose the correct word.

(Posture, smart, exercise, yoga, outdoor game)

a) The correct way of sitting, walking and standing is termed as _____.

b) _____ help us to keep our body part strong and flexible.

c) Playing _____ is a form of exercise.

d) A correct posture make us look _____.

e) _____ is important to keep our body fit.

Q2**) Name five different functions you perform using your body parts.**

1) _____

2) _____

3) _____

4) _____

5) _____

Q3) Write T for true and F for false statement:

1) We all grow with time into adult. ( )
2) Sense organs help us to feel the world around us. ( )
3) Tongue help us to smell. ( )
4) Knee, ankle, heel and five toes are the part of face ( )
5) The Lungs help us to think. ( )

Q4) Name the organ:

a) It helps in digestion. _____
b) It helps in breathing. _____
c) It helps in thinking. _____
d) It helps in pumping blood. _____

Q5) Match the following:

1) The sound of heart	a) eyes
2) Internal organ	b) a lub and a dub
3) External organ	c) lungs

KENDRIYA VIDYALAYA SANGATHAN, MUMBAI REGION
GRADED WORKSHEET

CLASS: 2 **SUBJECT : EVS** **CHALLENGE – A**

Name of the KV :- _____ **Lesson : FOOD WE EAT**
Name of the Student: _____**Roll No.: -**_____**Section**: _____

Date:_____ **Sign of Teacher :** _____

1.

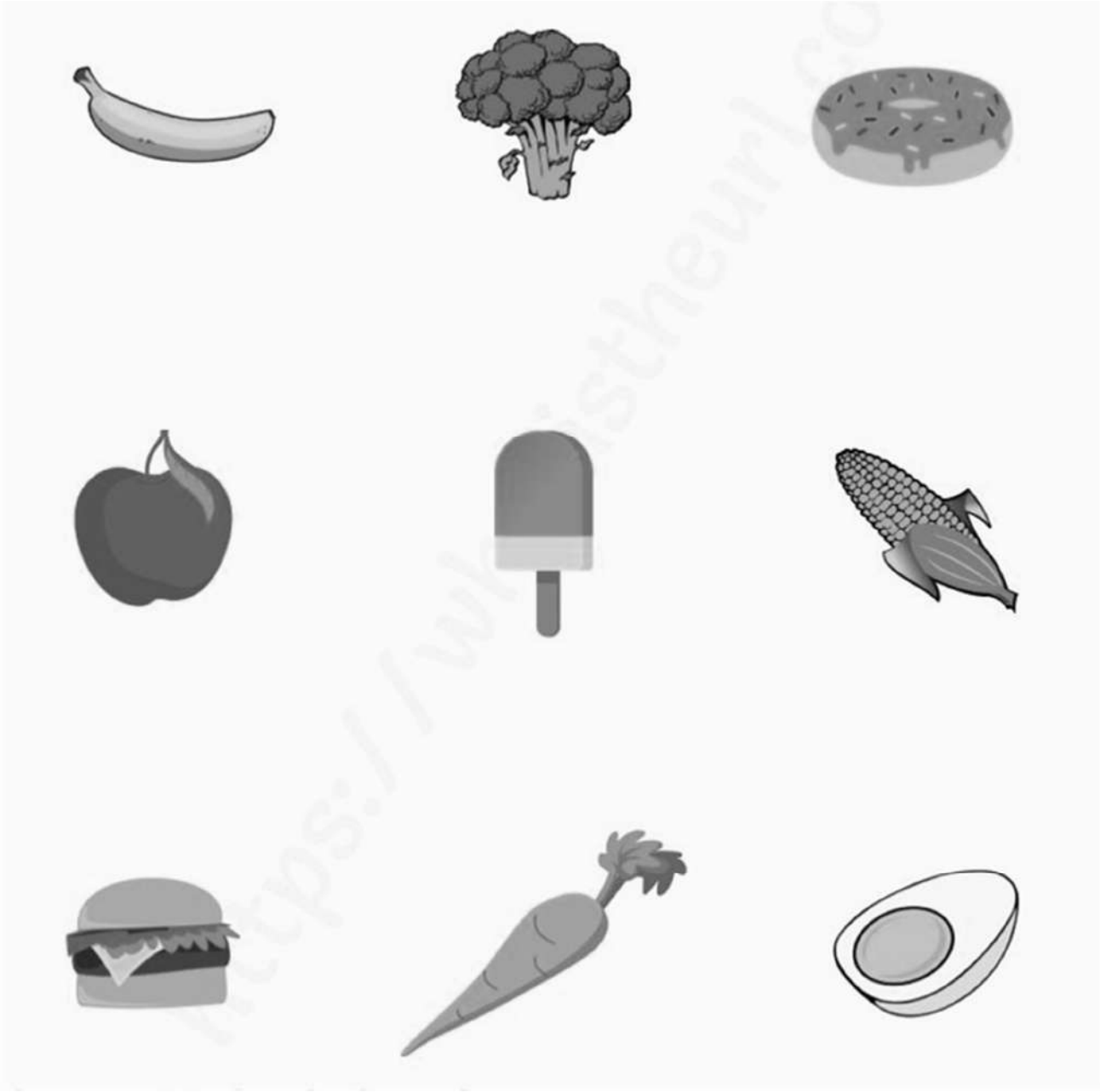

Circle healthy food items:

2.

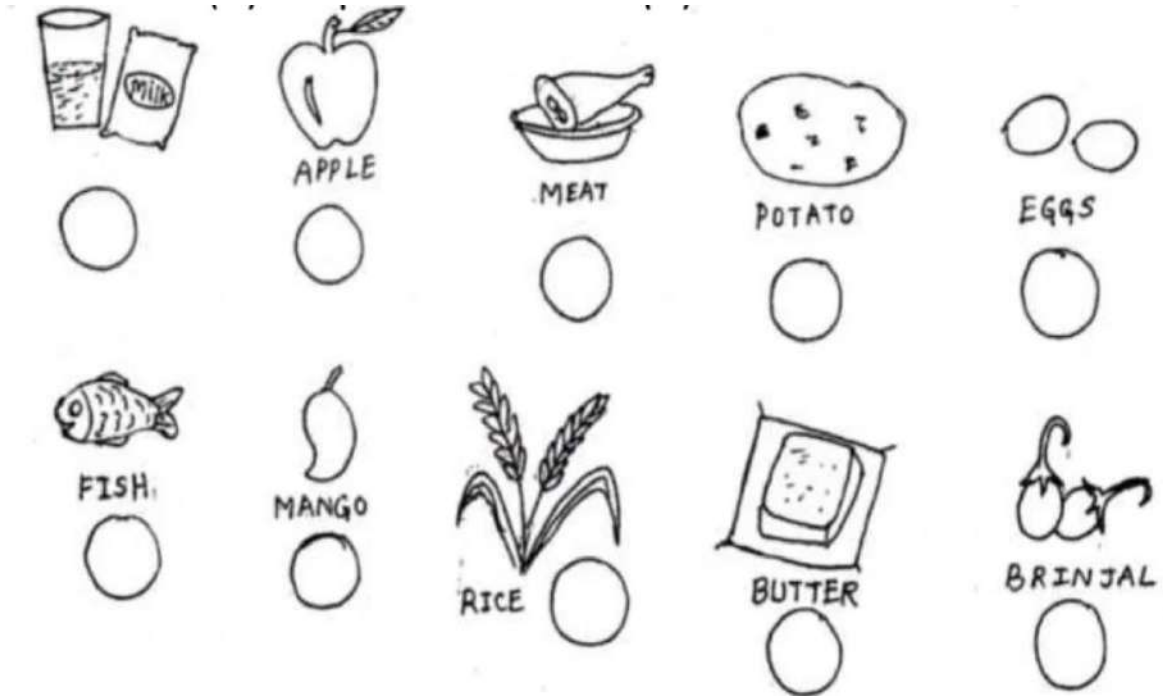

Write 'P' for plant food and 'A' for animal food:

3.

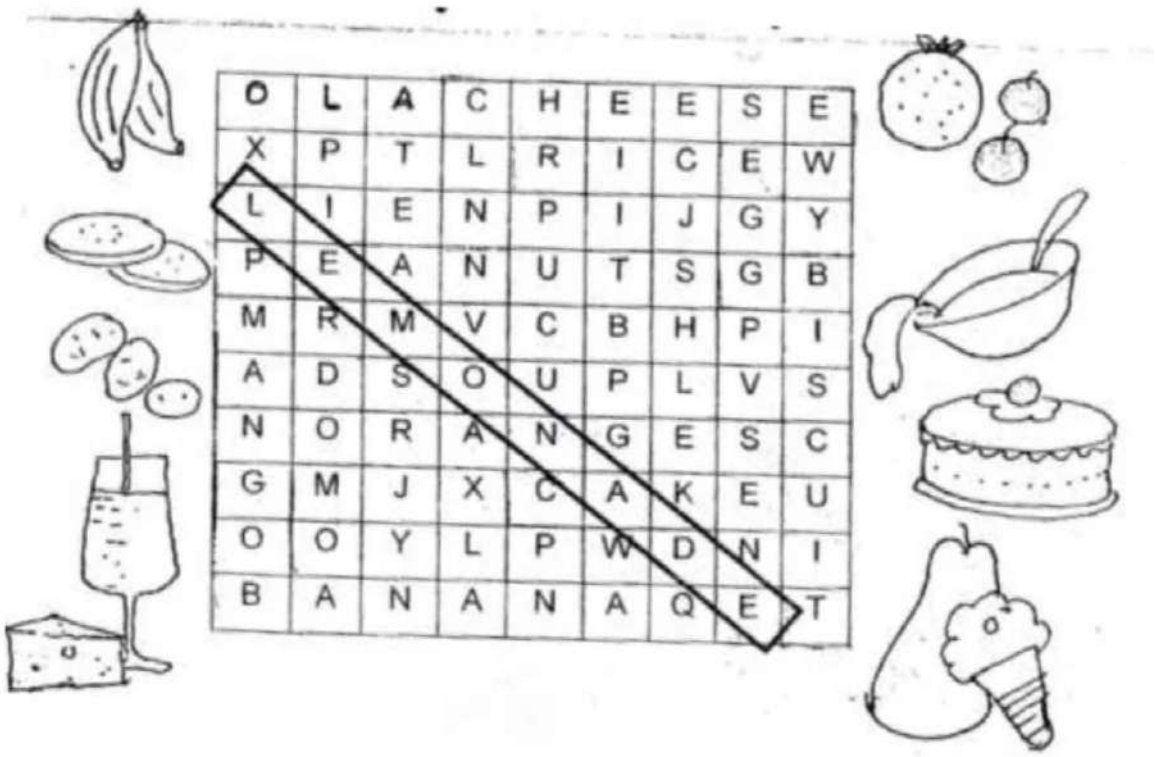

Find out name of food items in following criss - cross:

O	L	A	C	H	E	E	S	E
X	P	T	L	R	I	C	E	W
L	I	E	N	P	I	J	G	Y
P	E	A	N	U	T	S	G	B
M	R	M	V	C	B	H	P	I
A	D	S	O	U	P	L	V	S
N	O	R	A	N	G	E	S	C
G	M	J	X	C	A	K	E	U
O	O	Y	L	P	W	D	N	I
B	A	N	A	N	A	Q	E	T

KENDRIYA VIDYALAYA SANGATHAN, MUMBAI REGION
GRADED WORKSHEET

CLASS: 2 **SUBJECT : EVS** **CHALLENGE -B**

Name of the KV :- _____ **Lesson : FOOD WE EAT**
Name of the Student: _____**Roll No.: -**_____**Section**: _____

Date:_____ **Sign of Teacher :** _____

Q.1.

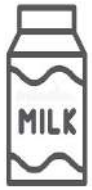

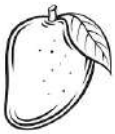

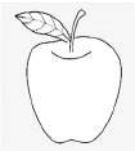

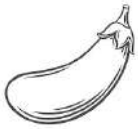

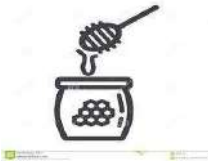

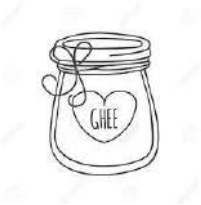

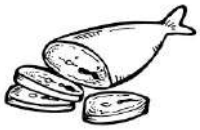

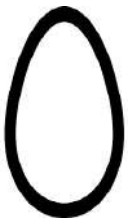

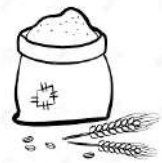

Write P for plant products and A for animal products :

Q.2 Write YES for correct or NO for wrong sentences.

1.We get energy from the food we eat . _____

2.Water help us to digest the food we eat . _____

3. Pizza and Burgers are junk food . _____

4. Wash your hands before and after eating ._____

5. Do not chew your food properly is good for health . _____

6.Drink at least 6 to 8 glasses of water daily ._____

7.We must not waste our food ._____

8.We must have take our meal at fixed time ._____

9. Eating uncovered food is keep us healthy . _____

10.After dinner we have to brush our teeth ._____

Q.3.

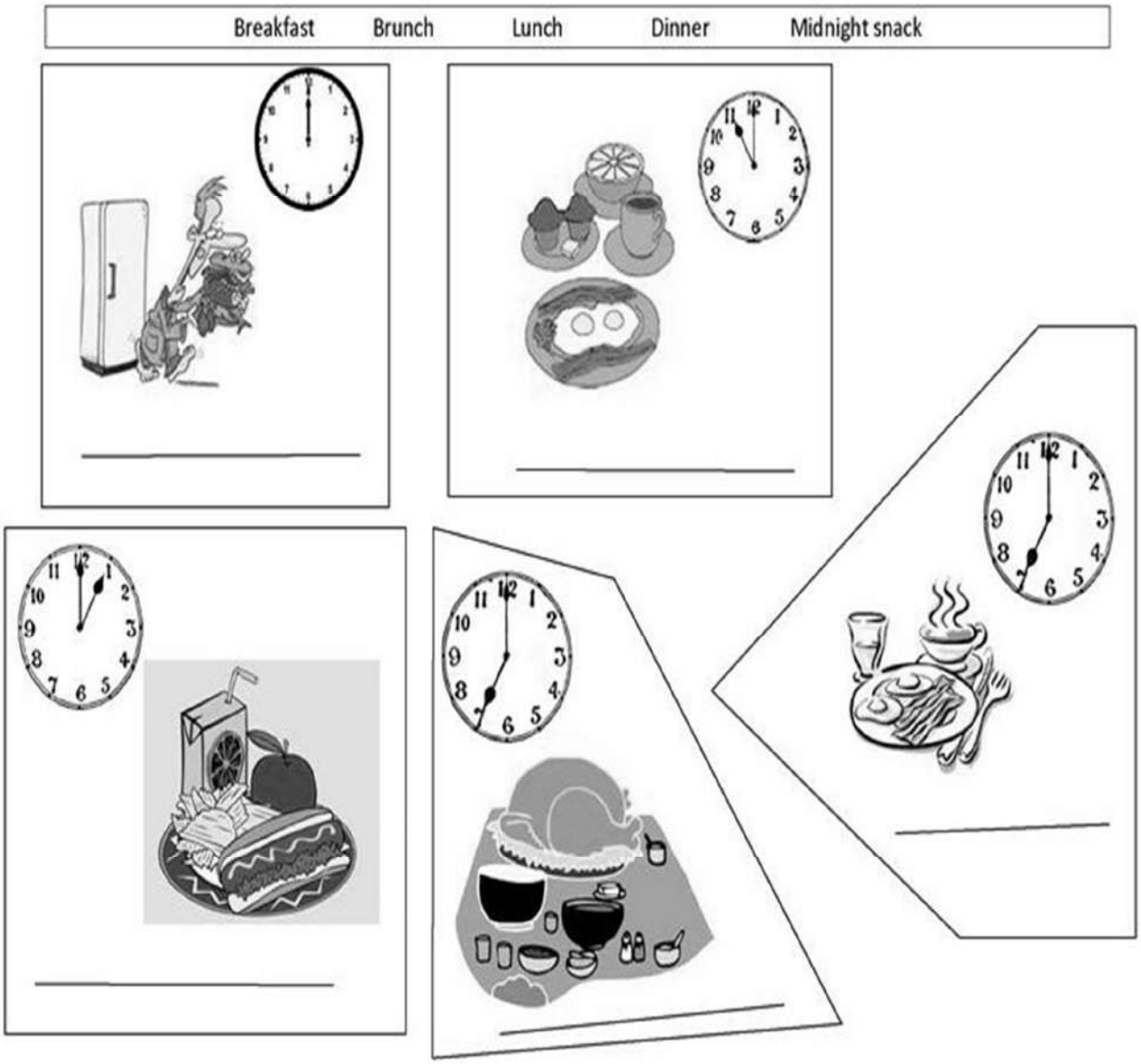

Choose the correct answer with the help of clues given in the box.

KENDRIYA VIDYALAYA SANGATHAN, MUMBAI REGION
GRADED WORKSHEET

CLASS: 2 **SUBJECT : EVS** **CHALLENGE -C**

Name of the KV :- _____ **Lesson : FOOD WE EAT**
Name of the Student: _____**Roll No.: -**_____**Section**: _____

Date:_____ **Sign of Teacher :** _____

Q1) Choose the correct option:

(1) Rice, Wheat and Jowar are the example of_____

(A) Grain (B) Pulses

(B) Nuts (D) All of these

(2) Steam is the_____ form of water.

(A) Solid (B) gaseous

(B) Liquid (D) None of these

(3) We eat _____ at night.

(A) Lunch (B) Dinner

(B) Breakfast (D) Snacks

Q2) Give three example of each.

A) Energy giving food
1) 2) 3)

B) Protective food

1) 2) 3)

C) Body building food

1) 2) 3)

Q. 3) Write name of four food items that we eat both raw and cooked.

1)_____ 2)_____

3)_____ 4)_____

Q4) Write three sentences about "BALANCED DIET"?

_____

_____

_____

_____

Q5) Write T for true and F for false statement.

1) People who eat meat, chicken, eggs and fish are called vegetarians. ( )

2) To stay healthy and strong, we should take a balanced diet. ( )

3) We get pulses from animal. ( )

4) We always eat cooked food. ( )

5) Food should not be kept covered. ( )

Q6) Match the following:

1) Spinach	a) seeds
2) Tomato	b) leaves
3) Corn	c) root
4) Carrot	d) fruit

KENDRIYA VIDYALAYA SANGATHAN, MUMBAI REGION

GRADED WORKSHEET

CLASS: 2 **SUBJECT : EVS** **CHALLENGE -A**

Name of the KV :- _____ **Lesson : WATER**

Name of the Student: _____**Roll No.:** -_____**Section**: _____

Date:_____ **Sign of Teacher :** _____

Q1. Choose the correct option.

a). What is the best time of day to water your lawn?

i) 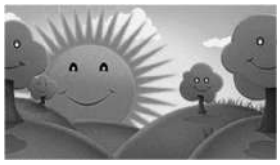 ii) 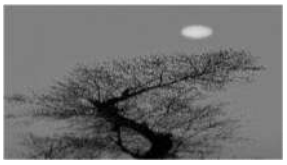 iii) 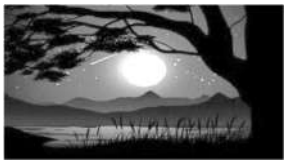

b) The natural source of pure water.

i) 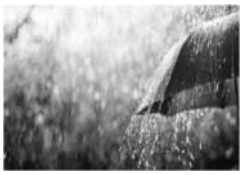 ii) 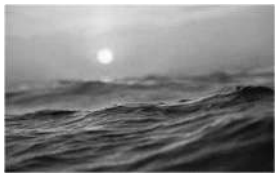 iii) 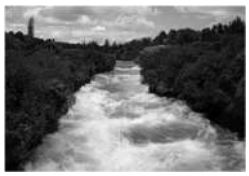

c) We use water to

i) Make soup

ii) To dance

iii) To fight

d) Which of the following animals live in water

i) Rabbit

ii) Hen

iii) Fish

e) Drinking dirty water can make us

i) tall

ii) ill

iii) healthy

Q2. True and False:-

a) We must not drink lots of water. _____

b) Always wash your hand with clean water before having food. _____

c) We can use water from ponds for cooking without boiling it. _____

d) Plants die when we do not water them for few days. _____

Q3. Circle the Sources of water given in the grid :-

R	I	V	E	R	Z
X	M	C	A	O	L
L	R	V	T	A	P
A	A	W	E	L	L
K	I	T	L	E	J
E	N	P	O	N	D

Q4. Fill in the blanks :-

a) Very little of the water on earth is _____ water. (fresh, salty)

b) Rivers and lakes are _____ fresh water. (solid, liquid)

c) _____ water is not used for drinking. (Hand-pump/sea)

Q5. Answer in one word:-

a) We drink water whenever we feel _____ .

b) The means of water transport is _____ .

Q6. Circle the odd one :

a) raincoat sweater umbrella gumboots

b) drinking wasting cooking cleaning

Q7. Unscramble the names of the sources of water-

AIRN - _____ IVERR- _____

EALK - _____ MADS - _____

KENDRIYA VIDYALAYA SANGATHAN, MUMBAI REGION

GRADED WORKSHEET

CLASS: 2 **SUBJECT : EVS** **CHALLENGE -B**

Name of the KV :- _____ **Lesson : WATER**

Name of the Student: _____**Roll No.:** -_____**Section**: _____

Date:_____ **Sign of Teacher :** _____

Q1. Choose the correct option:

a) What needs least water ?

i) 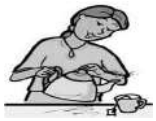 ii) 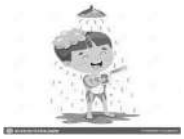 iii) 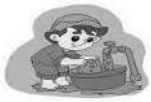

b) Which of the following is used to store river water?

i) 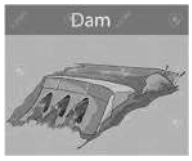

ii) 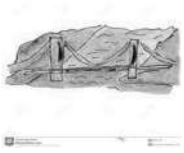 iii) none of the above

c) A fruit that contains a lot of water is

i) 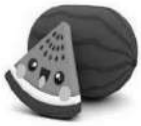 ii) 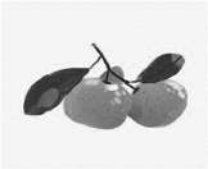 iii) 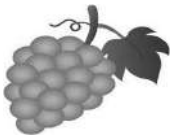

Q2. Answer in one word :-

a) What is the man- made source of water? _____

b) How can one kill the germs in drinking water ? _____

Q3. Circle the odd one :

a) Dustbin bucket tank well

b) River well rain store

Q4. True and false:-

a) Plants dry up if they are not watered for a few days. (_____)

b) Handpump is an underground source of water. (_____)

c) A wood floats in water. (_____)

d) We should drink 8-10 glasses of water every day. (_____)

Q5. Fill in the correct word:-

a) You _____ water if you heat it to 100*c. (cool/ boil)

b) If you put water in the freezer , it turns into _____. (ice/ gas)

c) Tap water is _____ to drink. (safe / unsafe)

d) Dirty water contains _____ (germs/medicines)

Q6. Write whether True or False:

a) Polluted water is good for health.(_____)

b) Underground water is found deep in the ground .( )

c) Water is not used in gardening .( )

Q7. Name four liquids that you drink other than water.

_____ _____ _____ _____

Q8 . Colour the things that pollute water :-

Oil	Plastic Bottle	Smoke
Plastic Bags	Fish	Petrol
Lake	Animals	Grass

KENDRIYA VIDYALAYA SANGATHAN, MUMBAI REGION

GRADED WORKSHEET

CLASS: 2 **SUBJECT : EVS** **CHALLENGE -C**

Name of the KV :- _____ **Lesson : WATER**

Name of the Student: _____**Roll No.:** -_____**Section**: _____

Date:_____ **Sign of Teacher :** _____

Q1. Choose and fill the correct option at the given space.

a) Which form of water can we feel, see and crush.

i)

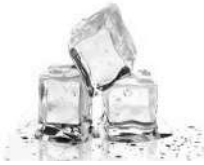

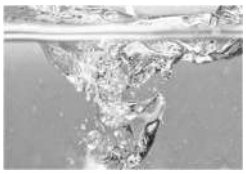

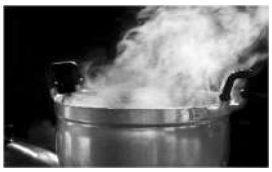

b) The best way to save water at home is –

i) Check your toilet leakage and fix them.

ii)Don't leave the tap running, while brushing your teeth.

iii) All of the above.

c) How does water get dirty?

i) When we throw garbage into rivers and lakes.

ii) When we wash clothes into the river.

iii) When we wash utensils in the river.

iv) All the above.

Q2. Unscramble the words and make a slogan in order to conserve water.

a) count / water/ drop / of / every

_____

b) conserve/ please / water

_____

Q3.What will you get if

a) Water is heated_____(ETSMA)

b) Water is cooled_____(ECI)

Q4.

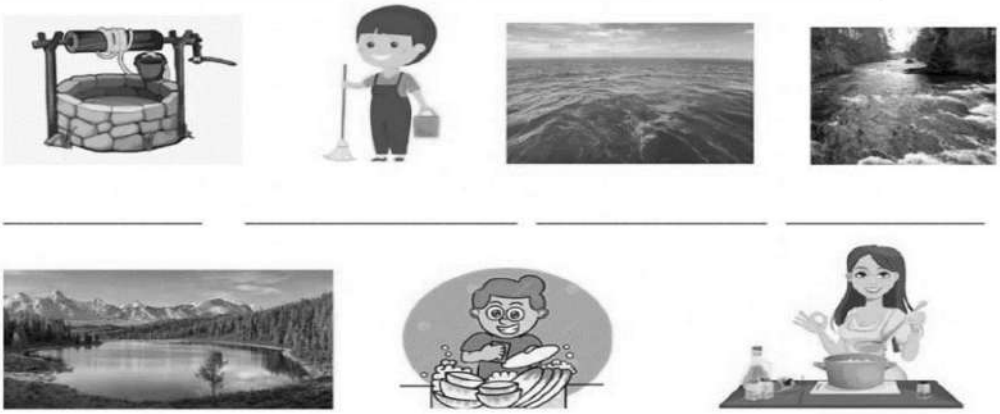

Identify the given pictures and write the correct option from the table below:

cooking	cleaning	sea	well	lake	river

Q5.

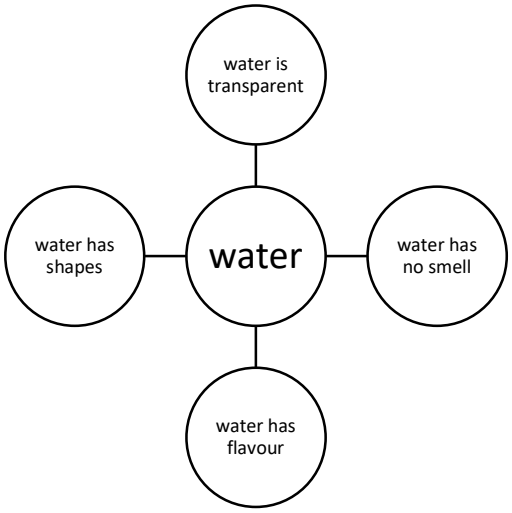

Colour the properties that do not match with water:-

Q6. Draw Picture of any two activities which you would like to do with water.

Q7. Draw any 2 utensils used at your home to store water.

Q8. Put the letters in the right order to complete the sentence.

a) All living things need _____ to live . (tawer)

b) you'll save water by taking a quick _____. (howser)

c) Ask your _____ to look for ways to save water. (mfaiyl)

d) We _____ water in the liquid form .(ikrdn)

Q9. Why can't we drink sea water?

Ans._____

_____

Q10. Where do we get water from? Name two natural sources and two man-made sources of water?

Ans._____

_____

_____

Q11. Fill in the blanks using given options :

Touch	home	natural	boil	fire

a) We should _____ water before drinking.

b) Water is a _____ for turtles, fishes and ducks.

c) Water is also used for putting out _____.

d) Water hasd no shape and colour but we can see and _____ it.

e) River , lake, pond are examples of _____ source of water.

Q12. Write true or false:

a) The tumbler (glass) used to drink water should be kept clean. (_____)

b) Water has it's own taste and colour.(_____)

c) Water can be made colourful by adding colours into it. (_____)

d) Polluted water causes pollution. (_____)

KENDRIYA VIDYALAYA SANGATHAN, MUMBAI REGION

GRADED WORKSHEET

CLASS: 2 **SUBJECT : EVS** **CHALLENGE-A**

Name of the KV :- _____**Lesson : OUR HOUSES**

Name of the Student: _____**Roll No.:** -_____**Section**: _____

Date:_____ **Sign of Teacher :** _____

Q1. Observe the given pictures and complete the sentences.

1)

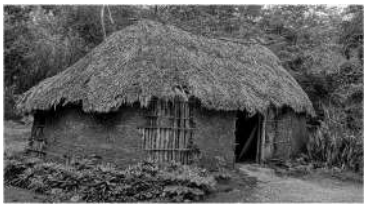

It is a _____. (igloo / hut)

It is made up of _____ (bricks/ straw)

2)

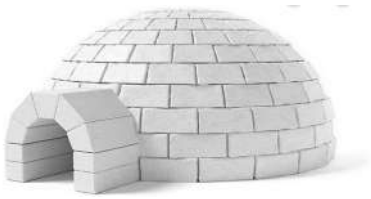

It is called _____. (igloo / toy house)

It is made up of _____. (sand / ice)

3)

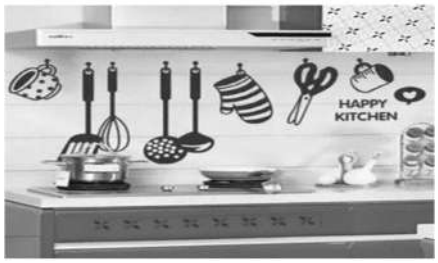

It is a _____.(kitchen / bathroom)

We _____our food here. (cook / burn)

4)

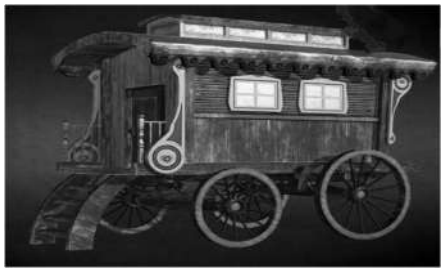

It is called _____. (tent / caravan)

It is a house on _____ (wheels / water)

5)

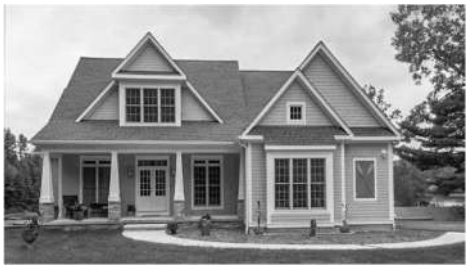

It is called _____. (flat / bungalow)

It is a _____ house. (kutcha / Pucca)

Q.2 Match the following:-

A	B
a) Caravan	can be folded
b) Bungalow	cook food
c) Tent	can move
d) Igloo.	many rooms
e) Kitchen.	eskimos

Q.3 Complete the essay using hints given.

My House

My house is a (beautiful/ugly) place.

It is a (kutcha/pucca) house.

It has (clean/dirty) rooms.

I live in my house with my (parents/friends).

There is a (garden/dumping ground) in front of my house.

I (love/hate) my house.

Q.4. Name the house that can move from one place to another ._____.

Q 5.

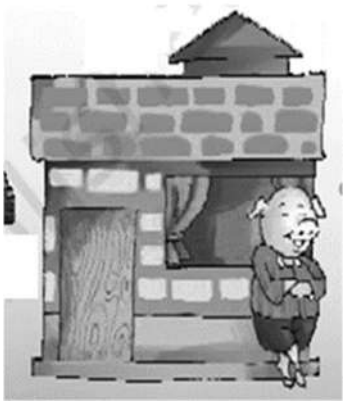

A pucca house is made of _____, _____ , _____

Q.6 . A kutcha house is made of _____.

a. straw
b. mud
c. sticks
d. All of the above

KENDRIYA VIDYALAYA SANGATHAN, MUMBAI REGION

GRADED WORKSHEET

CLASS: 2 **SUBJECT : EVS** **CHALLENGE – B**

Name of the KV :- _____Lesson : OUR HOUSES

Name of the Student: _____Roll No.: -_____Section: _____

Date:_____ Sign of Teacher : _____

Q 1) House made up of ice _____.

a) Houseboats
b) Huts
c) Tents
d) Igloo

Q2. Ritu visited her grandmother's village , who lives in a village. She saw mostly _____ types of houses there.

a) Pucca
b) Kutcha

Q 3. I am floating on the water. People live into me. Who am I ?

a) Hut
b) Houseboat
c) Tent

Q 4. Suresh wants to build a pucca house. Circle the people who will help in building it and write their names.

a) 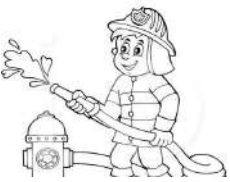 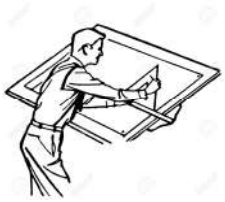 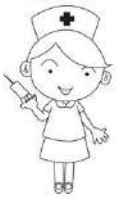

Ans : _____

b) 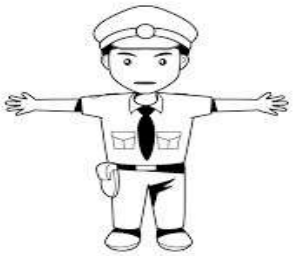 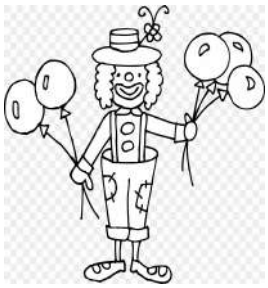 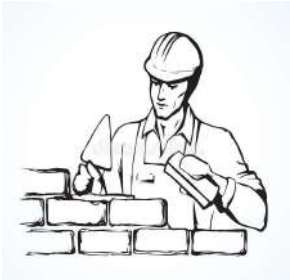

Ans : _____

Q 5. Help Priya to arrange the letters in proper order to form the names that we find in her house.

a) RODO _____

b) OFOR _____

c) ROLOF _____

d) DOWNIW _____

Q 6.

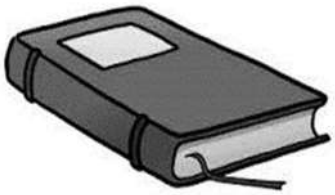

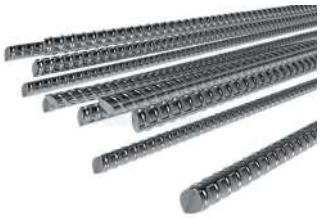

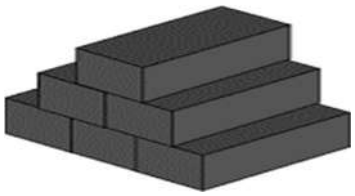

Which materials are used to build a house? Encircle it and write their names.

Ans : _____

Q 7. Soham's father returned from office. He is exhausted and wants to take rest. He will take rest in _____.

a) Bathroom
b) Bedroom
c) Kitchen

Q 8. Ram lives in a bungalow and Shyam lives in a hut. Whose house can be easily broken down by storms and floods?

Ans : _____.

Q 9 Write down two things you do to make a house comfortable and clean.

Ans : _____

Q 10. Rohit wants to build a house in a heavy rainfall area. Which house should he build?

Ans : _____

Q 11. Sanidhya's house has broken down. Which problems will she face?

Ans:_____

_____

Q 12. Draw a snow house and write two lines about it.

_____

_____

KENDRIYA VIDYALAYA SANGATHAN, MUMBAI REGION

GRADED WORKSHEET

CLASS: 2 **SUBJECT : EVS** **CHALLENGE – C**

Name of the KV :- _____**Lesson : OUR HOUSES**
Name of the Student: _____**Roll No.:** -_____**Section**: _____
Date:_____ **Sign of Teacher :** _____

Q [1] Astha went to Delhi and saw buildings everywhere. She remembered what EVS teacher taught her in 'Our houses' chapter, now help her to arrange the following in correct order?

A. Bungalow, apartment, flats. [ ]
B. Building, apartment, flats. [ ]
C. Apartment, gate, parking, lift/stairs, flats. [ ]
D. Building, flats, apartment, parking. [ ]

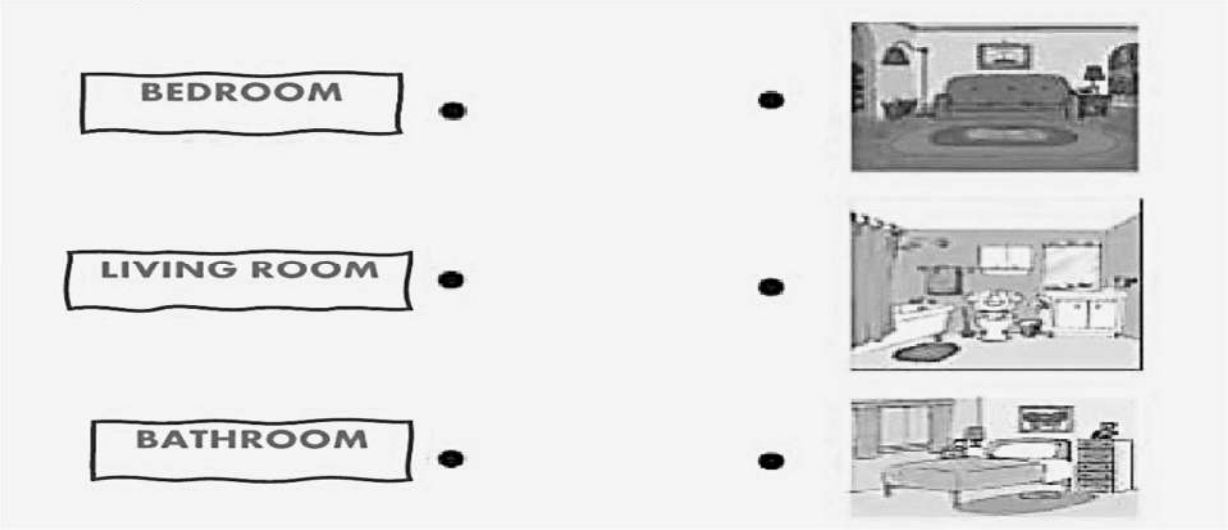

Q [2] Raj got confused when he went to his uncle's house who lives in the city. Raj saw their house which was divided in different rooms. Help Raj to match the following.

Q [3] Aradhya was returning from her grandparents, the train stopped at Delhi there she saw some people living under a flyover, there were clothes hung on a string, water tank, utensils, a lady making chapati on Chulha and a child writing in the book. Help Aradhya to write the parts of the house she saw under the flyover.

Clothes hung on a string -

_____

Water tank -

_____

Utensils -

_____

A child writing in the book -

_____

A lady making chapati -

_____

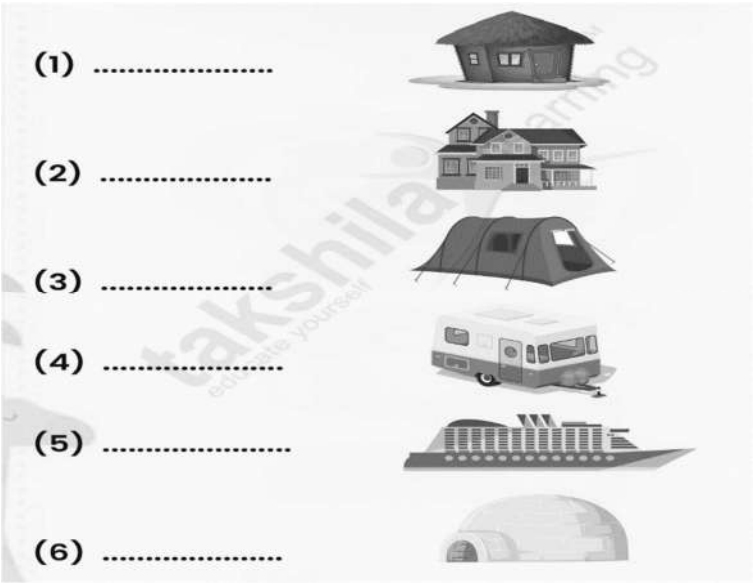

Q [4] Sanskriti got a worksheet from her teacher. She needs to write the correct answer. What will she fill in the blanks.

Q [5] Arya returns home after school and tells her father “We learned ‘Our Houses’ today”, her father asked her “Then tell me, What is a Boathouse?”. What answer will Arya write?

_____

_____

_____

Q 6) Why do people put wire mesh on their windows?

a. It stops the entry of mosquitoes and flies.

b. it keeps the house dark.

c. It allows sunlight and air to come in.

d. Both a and c.

Q 7) A house protects us from _____

a. Heat

b. Wind

c. Cold

d. Animals and thieves

e. All of the above

KENDRIYA VIDYALAYA SANGATHAN, MUMBAI REGION

GRADED WORKSHEET

CLASS: 2 **SUBJECT : EVS** **CHALLENGE – A**

Name of the KV :- _____Lesson :- OCCUPATIONS

Name of the Student: _____Roll No.: -_____Section: _____

Date:_____ Sign of Teacher : _____

Q 1) Help Rita to recognise the correct picture and circle the correct word.

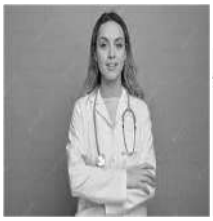
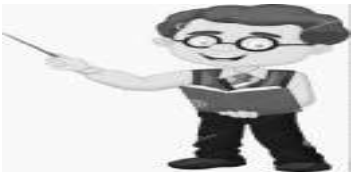
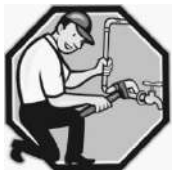

Doctor/teacher Teacher/Plumber Plumber/Nurse

Q. 2) Hey friends!!! It's a Riddle time.... Guess who I am ?

I do electrical work in your house. _____(mason/electrician)

I do wooden work and make doors and windows. _____(carpenter/mason)

Q 3)

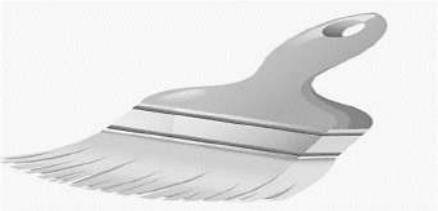

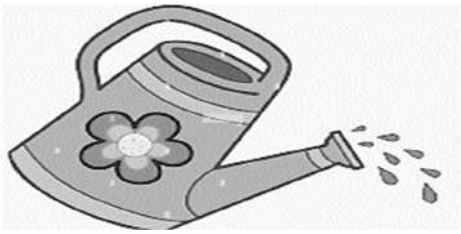

A teacher showed her students the following pictures and asked them to draw and colour it again.

Q 4) Soham is trying to match the following columns. Help him in doing correctly.

A	B
Mason.	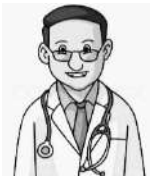
Painter	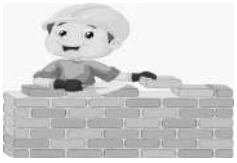
Police man	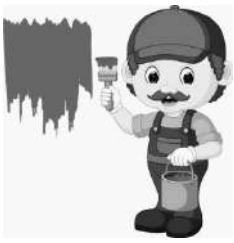
Doctor	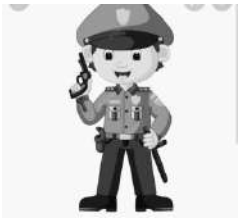

Q 5) Janavi ‘s’ teacher ask her who uses the given material. What answer she will write.

1. Chalk, Duster- _____
2. Broom, Dustbin - _____

Q6) One day Raman called Plumber at home, another day he went to tailor, guess and match the correct one.

a . Plumber - To Stitch the clothes

b . Tailor - To repair taps and pipes

Q7). Vicky's teacher told to draw ' smiley' for True and 'sad face' for False sentence.

1. Doctor treats patients. ( )
2. Cobbler brings milk for us. ( )
3. Policeman brings letter to us . ( )

Q8). Asmi is unscrambling the letters to get the correct name. Help her to write the correct word.

1. O CO K - _____
2. CODORT - _____
3. CBOBELR - _____
4. AMOSN - _____

KENDRIYA VIDYALAYA SANGATHAN, MUMBAI REGION

GRADED WORKSHEET

CLASS: 2 SUBJECT : EVS CHALLENGE – B

Name of the KV :- _____Lesson : OCCUPATIONS

Name of the Student: _____Roll No.: -_____Section: _____

Date:_____ Sign of Teacher : _____

AYUSH wants to read the given questions and wants to know correct answer. Tick the right one.

Q1). Who make children ideal citizens?

A) Teacher B) Doctor. C) Nurse

Q2). Who brings your letter and parcels?

A) Sweepers. B) Postman. C) Doctor

_____

Q 3) Jacob's father is a Doctor , Tell what is your father's occupation?

_____

Q 4) Which occupation you like to do?

_____

Q 5) List the name of different Occupation:

_____

_____

Q. 6 Anvi was admitted in the hospital , Doctor checked her and asked some one to help and look after the patient, guess who is that person called?

_____

Q. 7) Tick the occupations which require special training, skill

i) Doctor

ii) Farmer

iii) Lawyer

iv) Sweeper

v) Greengrocer

Q. 8)

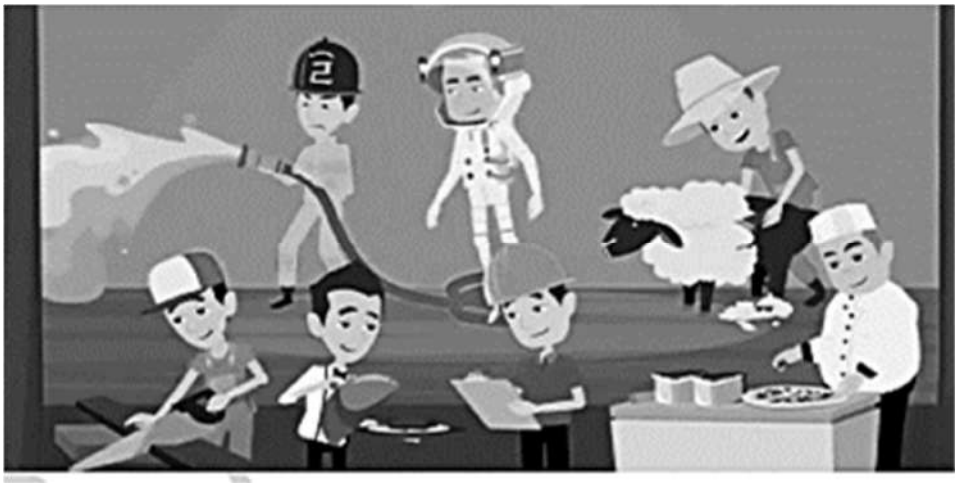

One day teacher told to enact the role of our helpers, First teacher showed the given picture and asked to write the correct name for given sentence : -

A) The person cooking food in the kitchen is called?

_____

B) Who is the person holding a water pipe?

_____

C) Who makes beautiful furniture and houses using wood?

_____

D) The person serving food to others is known as?

_____

Q.9 Identify who uses it?

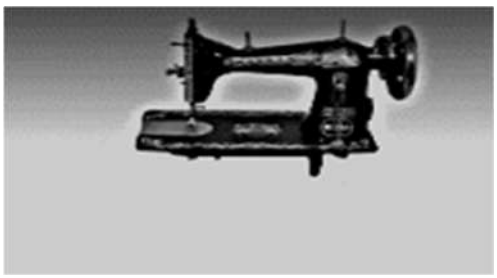

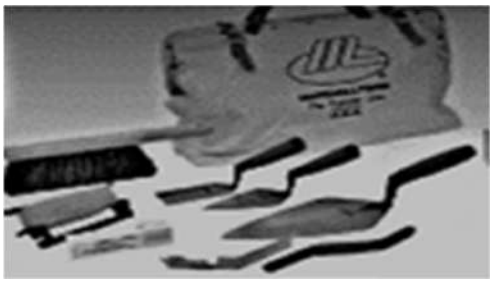

_____ _____

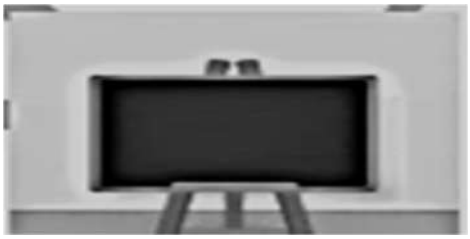

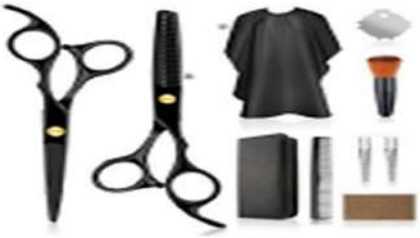

_____ _____

Q10) Search the names often occupations in the Word Grid given below:

B	L	A	C	K	S	M	I	T	H
P	C	F	O	J	X	A	I	T	F
O	V	Y	B	U	R	S	Z	E	A
T	H	Q	B	G	J	O	P	A	R
T	A	I	L	O	R	N	B	C	M
E	S	W	E	E	P	E	R	H	E
R	C	A	R	P	E	N	T	E	R
L	Q	K	D	O	C	T	O	R	S

_____

_____

Q11).Circle odd one out:

1.

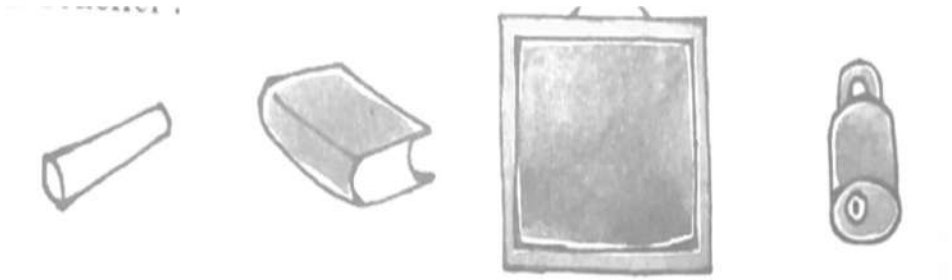

Teacher

Chalk Book Blackboard Lock

2.

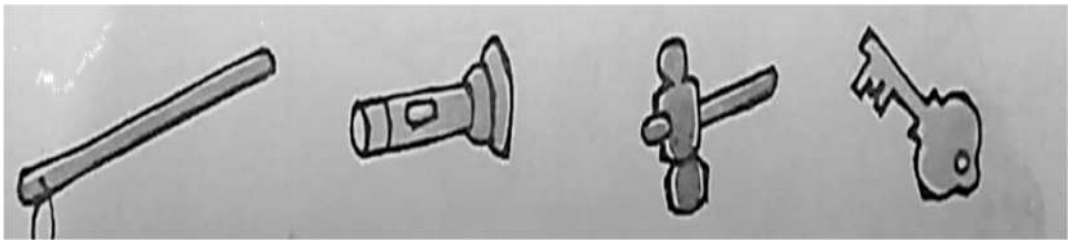

Watchman

Stick Torch Hammer Key

KENDRIYA VIDYALAYA SANGATHAN, MUMBAI REGION

GRADED WORKSHEET

CLASS: 2 **SUBJECT : EVS** **CHALLENGE – C**

Name of the KV :- _____Lesson :- OCCUPATIONS

Name of the Student: _____Roll No.: -_____Section: _____

Date:_____ **Sign of Teacher : _____**

Q.1

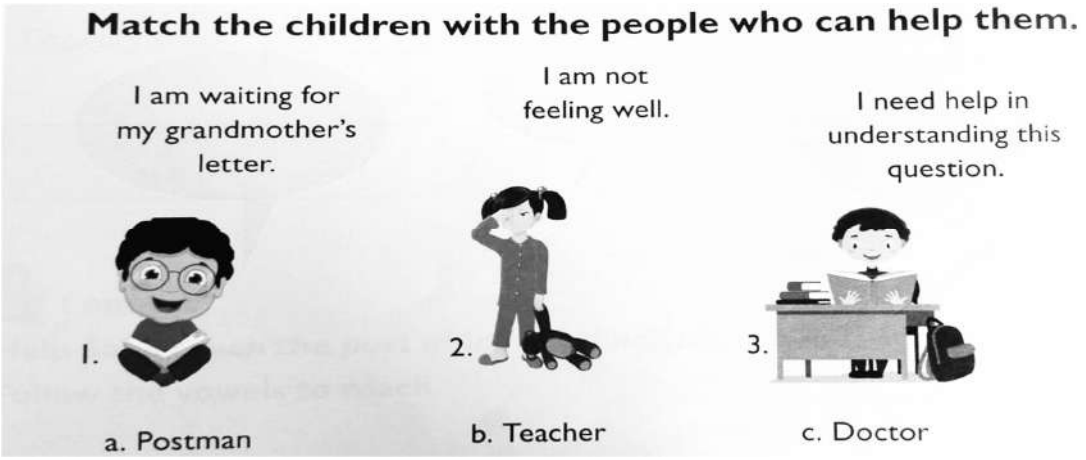

Q.2

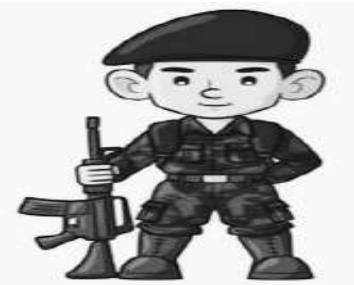

Akash's father is a captain . He wears a uniform. In the given picture, a boy is also wearing a uniform . Guess who is he ? Write 2 -3 lines about it.

_____

_____

_____

_____

Q. 3

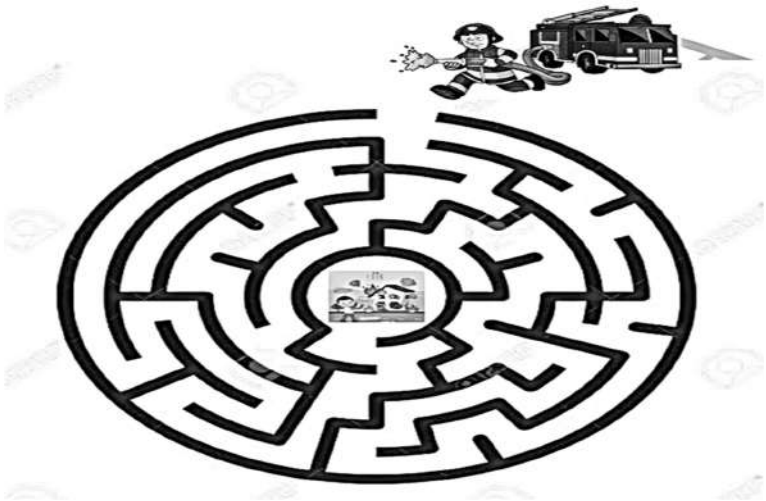

Help the Fireman to reach the house on fire and put off fire.

Q. 4 Write the name of the worker and place where they work :

	Worker	Place
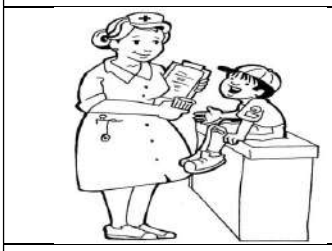		
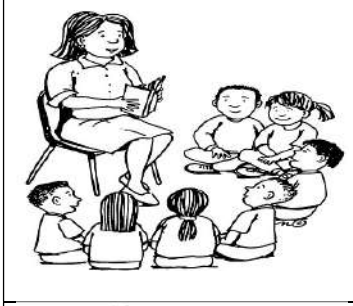		
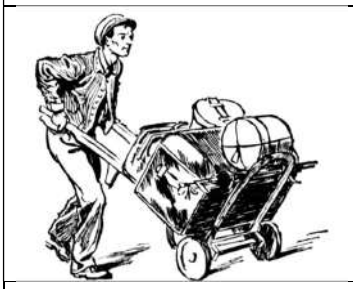		
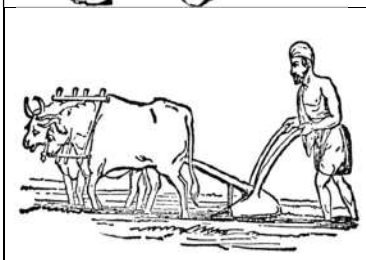		

Q 5. Read the passage and choose the correct one :

Mr. Thompson is 45 years old. He is a teacher. He is a good teacher.Mr. Thompson has a wife . Her name is Maya. She is a nurse. He has a daughter, her name is Estela, she is an engineer. He also has two sons Luis and Raul. Luis is a singer and Raul is a student they are good children. They are happy

1.How many children does Mr. Thompson have?

a. two b. three c. four

2.Mr. Thompson`s wife is a _____.

a. teacher b. engineer c. nurse

3.Estela _____ an engineer.

a. is b.am c. are

4. Luis is Thompson`s _____.

a. father b. son c. brother

5. Luis is Raul`s _____.

a. brother b. father c. son

KENDRIYA VIDYALAYA SANGATHAN, MUMBAI REGION

GRADED WORKSHEET

CLASS: 2 **SUBJECT : EVS** **CHALLENGE – A**

Name of the KV :- _____Lesson : PLACES OF WORSHIP

Name of the Student: _____Roll No.: -_____Section: _____

Date:_____ Sign of Teacher : _____

Q 1)

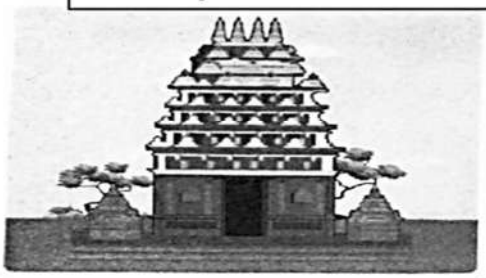

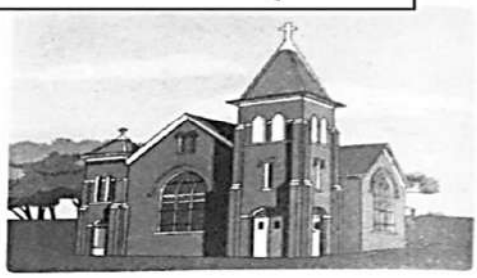

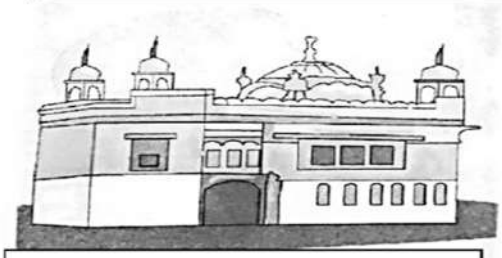

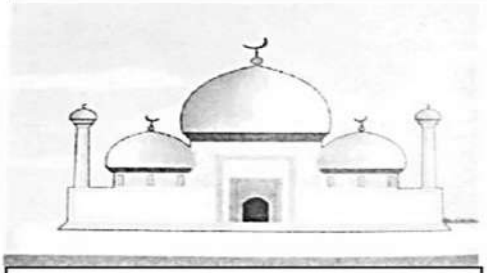

Fill in the boxes with the help of words from the given in the help box.

Church	Gurudwara
Temple	Mosque

Q 2) Match the following with picture :

1	Christian	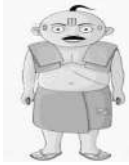
2	Hindu	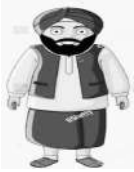
3	Sikh	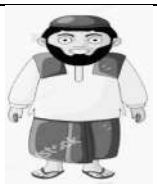
4	Muslim	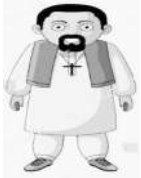

Q3) Observe the pictures and tick on the correct option:

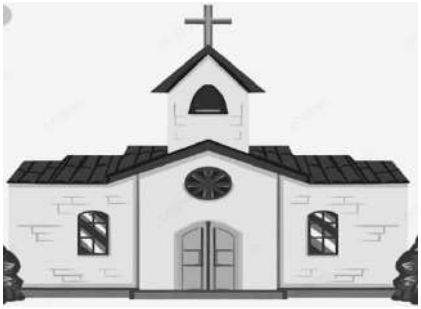

.

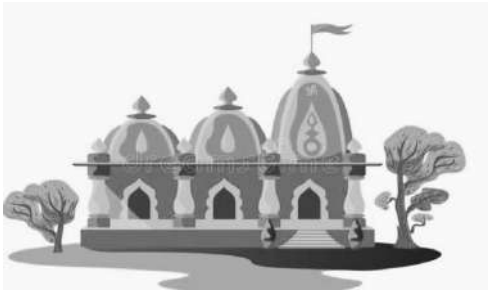

Temple / Church

Gurudwara / Temple

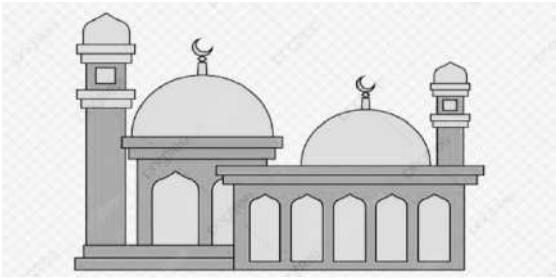

Mosque / Church

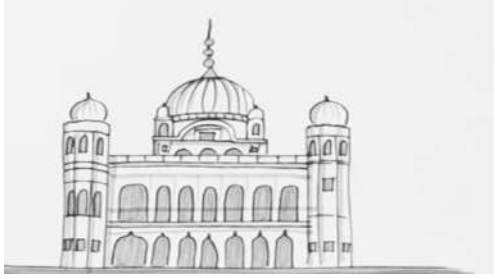

Church / Gurudwara

Q 4) Tick (✓)the correct one and write in given blank space:

1) Mr. Pandit goes to the _____ to pray.(Temple / Church)
2) Mr. Akbar goes to the_____ for Namaz. (Church / Mosque)
3) We must pray to God _____ . (everyday / on no day)
4) India is the land of many _____(Religions / country)

Q 5

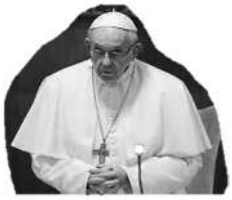

) Where do you see him?

(Mosque / Church)

Q 6

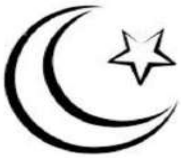

) The following symbol belongs to _____ religion.

a. Hindu b. Muslim c. Sikh

Q 7) Match:

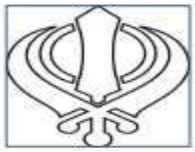

Hinduism

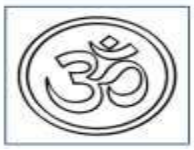

Christianity

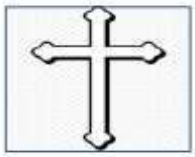

Sikhism

Q. 8) Pick the odd one out:

a. Hindu temple Bible

b. Christian Mosque Bible

c. Sikh Gurudwara Gita

Q 9

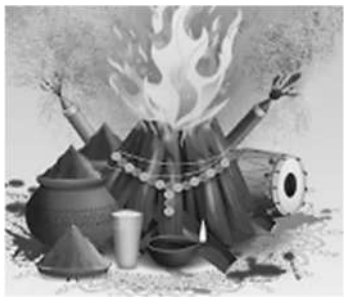

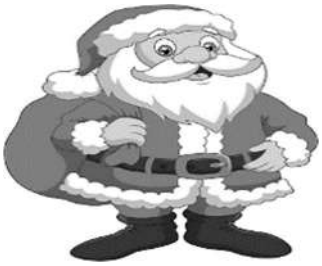

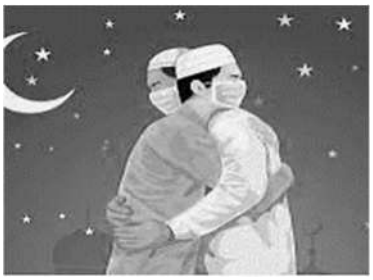

) Match with correct festival .

Christian Muslim Hindu

KENDRIYA VIDYALAYA SANGATHAN, MUMBAI REGION

GRADED WORKSHEET

CLASS: 2 **SUBJECT : EVS** **CHALLENGE – B**

Name of the KV :- _____Lesson : PLACES OF WORSHIP

Name of the Student: _____Roll No.: -_____Section: _____

Date:_____ Sign of Teacher : _____

Q 1)

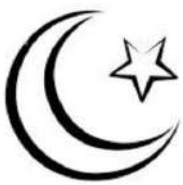

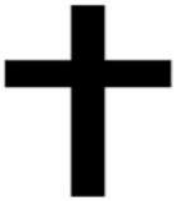

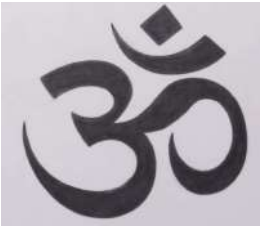

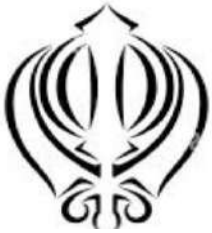

Name the spiritual symbols of religion: (Hinduism , Islam , Christianity , Sikhism)

_____ _____ _____ _____

Q 2) Match the pairs of Holy book of their religion

a. Bible. Hindu

b. Gita. Muslim

c. Guru Granth Sahib. Christian

d. Quran. Sikhs

Q 3) Tick the odd one out:

a. 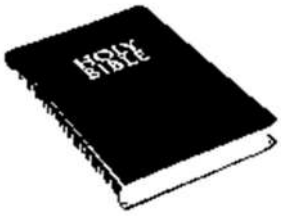

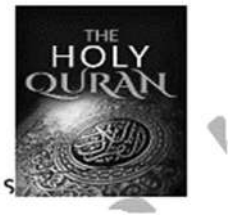

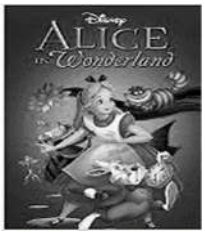

b. 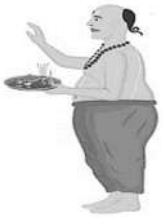
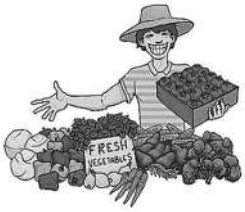

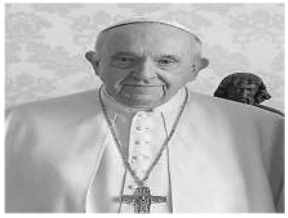

Q 4) Fill in the blanks:

1. We should _____ all religions. (insult /respect)

2. Muslims offers Namaz _____times in a day. (7/ 5)

3. Christians pray in church on _____.(Sunday/Tuesday)

4. _____is the founder of Sikh religion.
   (Guru Nanak Dev /Rabindra Nath Tagore)

Q 5) Name two religious books of Hindus.

Ans: _____ , _____

Q. 6

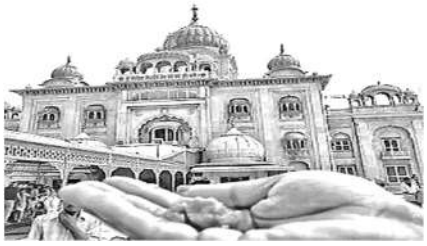

) Where do you get Kada Prasad.

Ans : _____

Q.7)

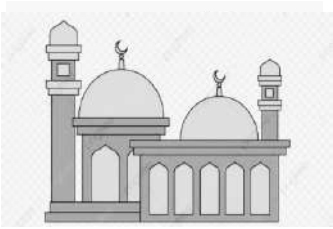

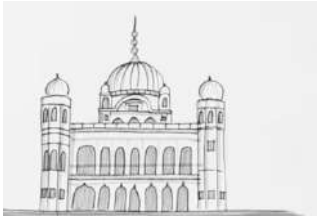

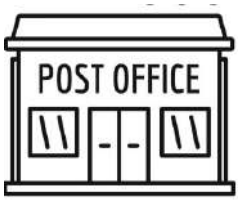

Which of the following is not a place of worship?

Temple Gurudwara Mosque Post – Office

Ans : _____

Q.8

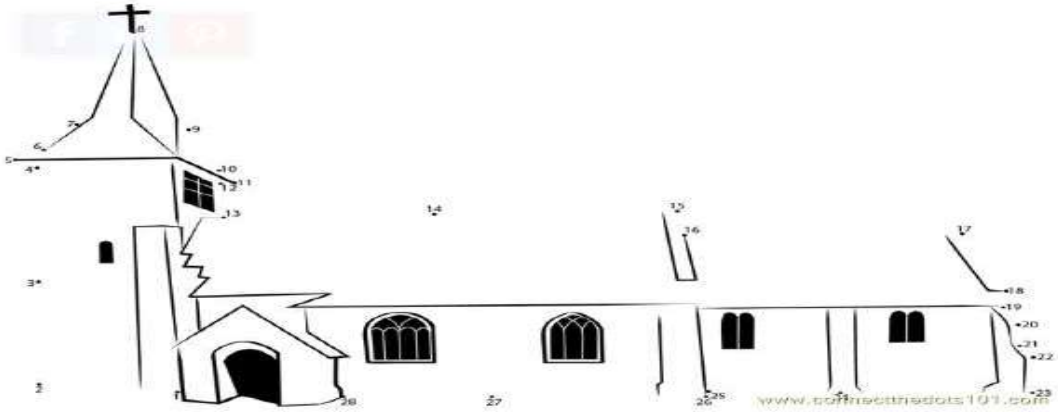

) Join the points and identify the place of worship . Colour it.

Ans : _____

Q.9

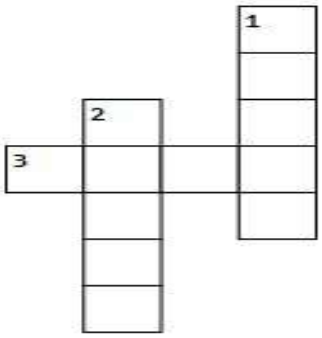

) Complete the following Puzzle : (Hint : Religious books)

Across:
3. Hindus

Down:
1. Muslims
2. Christians

KENDRIYA VIDYALAYA SANGATHAN, MUMBAI REGION
GRADED WORKSHEET

CLASS: 2 **SUBJECT : EVS** **CHALLENGE – C**

Name of the KV :- _____**Lesson : PLACES OF WORSHIP**

Name of the Student: A _____**Roll No.: -**_____**Section**: _____

Date: _____ **Sign of Teacher :** _____

---

1. Observe and match:

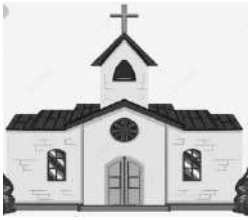

A

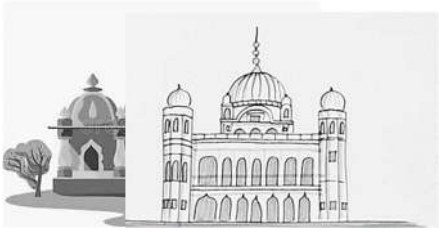

B

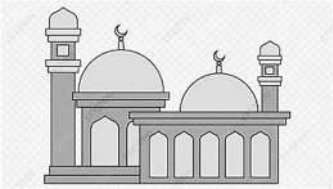

C D

A : Temple B : Church C : Mosque D : Gurudwara
A : Church B : Temple C : Gurudwara D : Mosque

Q. 2 Unjumble to form places of worship:

a. M E T E L P : _____

b. H C R U H C : _____

Q 3) While returning home from school, Rita heard bells ringing and the sounds of arti from nearby building. Which place could it be?

Ans : _____.

Q 4) Rahim celebrates Eid . He goes to mosque to pray. He is a _____.

Q 5) Which of the following are place of worship?

a. Temple b. Mosque c. Church d. All of the above

Q 6)

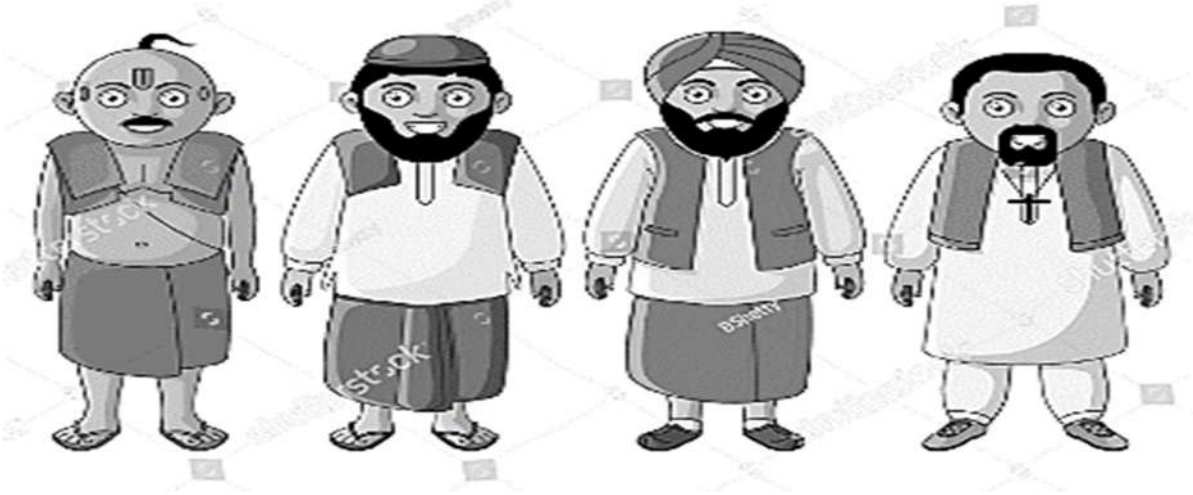

Identify the following people .

A B C D

A : _____ B : _____ C: _____ D : _____

Q 7) What do we learn when we eat community meal?

Ans : _____

Q 8) Name the holy books of :

a) Hindus : _____

b) Sikhs : _____

c) Muslims : _____

d) Christians: _____

Q 9) Community meal (Langar) is served at _____.

Q 10) Kada Prasad is made up of which ingredients ?

Ans _____.

Q 11) Match the greetings with the people:

a. Namaste	Muslim
b. Sat sri akal	Hindu
c. Aadab	Sikh

Q 12)

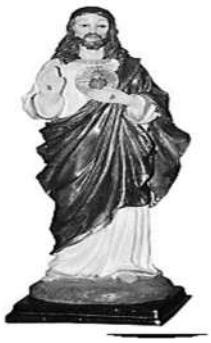

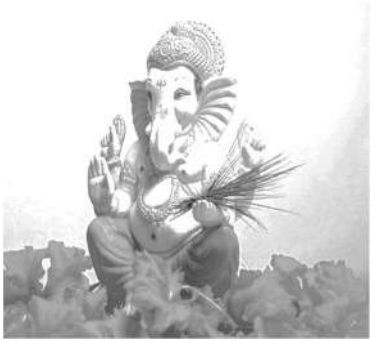

Where will you find the following?

Ans : _____ Ans : _____

Q 13) Which is the greatest religion?
Complete the following using vowels and colour it.

H_ M_ N_ T Y

KENDRIYA VIDYALAYA SANGATHAN, MUMBAI REGION

GRADED WORKSHEET

CLASS: 2 **SUBJECT : EVS** **CHALLENGE – A**

Name of the KV :- _____ **Lesson : TRANSPORT**

Name of the Student: _____**Roll No.:** -_____**Section**: _____

Date:_____ **Sign of Teacher :** _____

Q.1) Who Am I?

1) I move over tracks made of iron. ( )

A) Bus B) Train 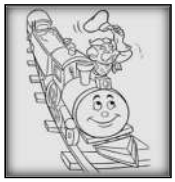 C) Ship D) Autorickshaw

2) I travel to reach the moon. ( )

A) Airplane B) Helicopter C) Spaceship 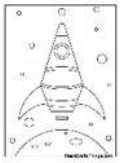 D) Parachute

3) I carry loads in hilly areas .( )

A) Dog B) Camel C) Elephant D) Horse 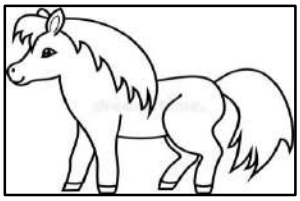

4) I am the means of water transport. ( )

A) Train B) Ship 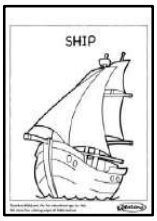

C) Bus D) Truck

5) I am the most useful vehicle for the people of village. ( )

A) Car B) Truck C) Bus 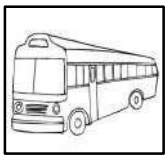 D) Train

Q.2) Circle the odd one out.

1) Bus Truck Motorcycle Boat.

2) Cycle Motorcycle Bus Scooter.

3) Train Boat Ship Steamer.

4) Bullock cart Jeep Tonga Camel cart.

5) Metro Train Bicycle Tram.

Q3. Write the number of Wheels for the given means of transport.

1) Motorcycle 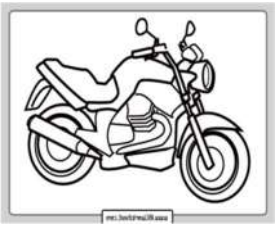 _____

2) Bus 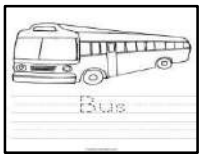 _____

3) Auto rickshaw 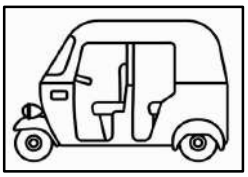 _____

4) Boat 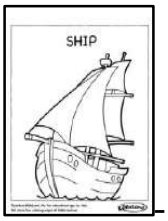

_____

5) Truck 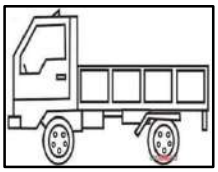 _____

Q.4) Observe the pictures of means of transport and Classify them into

Air, Land, Water Transport .

1. 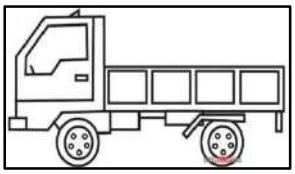

_____

2. 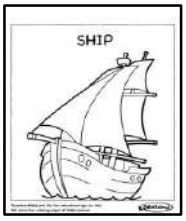

_____

3. 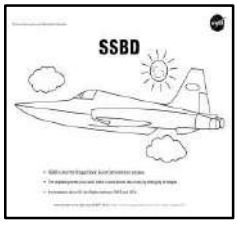

_____

4. 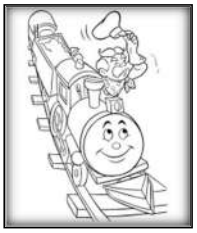

_____

5. 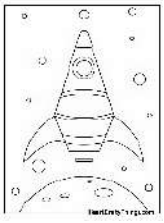

_____

KENDRIYA VIDYALAYA SANGATHAN, MUMBAI REGION

GRADED WORKSHEET

CLASS: 2 **SUBJECT : EVS** **CHALLENGE – B**

Name of the KV :- _____ **Lesson : TRANSPORT**

Name of the Student: _____**Roll No.: -**_____**Section**: _____

Date:_____ **Sign of Teacher :** _____

Q. 1 Observe the following pictures and write down type of transport.

1.

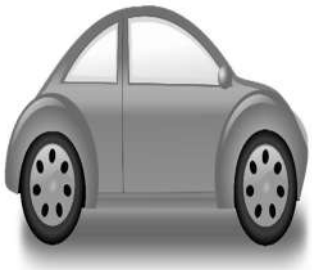

_____

2.

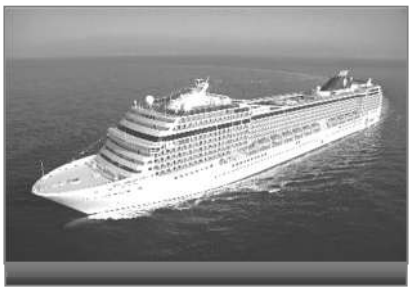

_____

3.

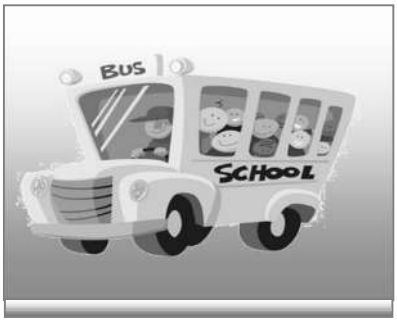

_____

4.

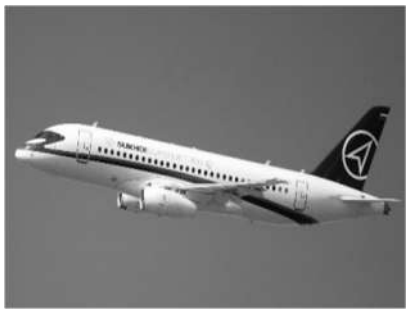

_____

Q.2. Choose the incorrect statement from the following.

i. Bus is water transport. ☐

ii. Ship cannot move on land ☐

Q.3. Which is land transport.

a) Cycle b) Boat c) Aero plane d) Ship

Q4. Which vehicle is used to carry sick people to the hospital in cases of emergency? ☐

a) Train b) Ambulance c) Bus d) Motor cycle

Q. 5. Which is the slowest mode of ☐ transportation?

a) Land transport b) Air transport c) Water transport

Q. 6. Classify the following vehicles into Land, Water, and Air transport.

Car, Ship, Boat, Aero plane, Bus, Bullock cart, Train, Helicopter, Rikshaw

Land transport	Water transport	Air transport

Q.7. Petrol and diesel are called - ☐

a) fuel b) fire c) gas d) all of these

Q.8.

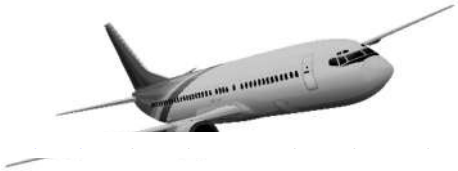

Identify the mode of transport.

a) Land b) Water c) Air

Q.9. Rita is going to London By _____ (Bus/ Train/ Aeroplane)

Q. 10. Ram has three vehicles. Cycle, Scooter and Bullock cart. Which vehicle he will use to carry loads?

Ans - _____

Q.11. Draw picture of 'Car' and Label the following parts

Door, Window, Side glasses , Headlights.

Q.12.Which of the following cannot be used by people to travel from one place to another place ?

a) Train b) Scooter c) Autorickshaw d) Rocket

KENDRIYA VIDYALAYA SANGATHAN, MUMBAI REGION

GRADED WORKSHEET

CLASS: 2 **SUBJECT : EVS** **CHALLENGE – C**

Name of the KV :- _____ **Lesson : TRANSPORT**

Name of the Student: _____**Roll No.:** -_____**Section**: _____

Date:_____ **Sign of Teacher :** _____

Q1) Identify vehicles given in the picture and write its name.

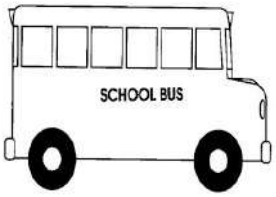

…… 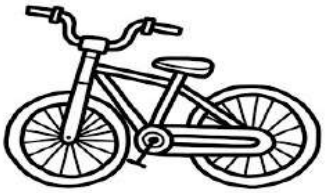 ……

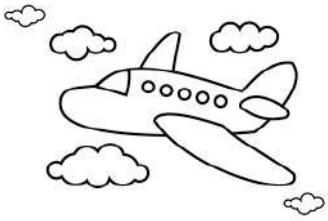

…… 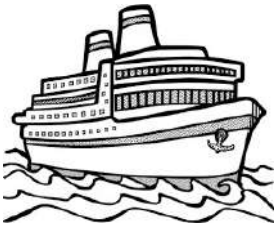 ……..

Q2) Choose correct way of transport for given vehicle
(Land /Air /Water)

a) Bicycle ……

b) Boat ……

c) Helicopter ……

d) Horse …….

e) Train …….

Q3) Write which fuel is used in the following vehicles.

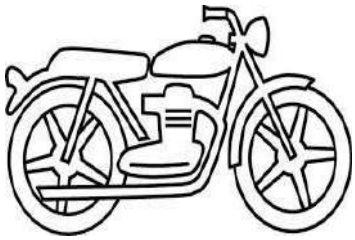

…… 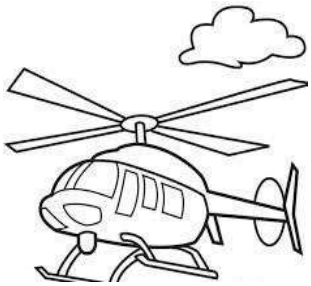 ……

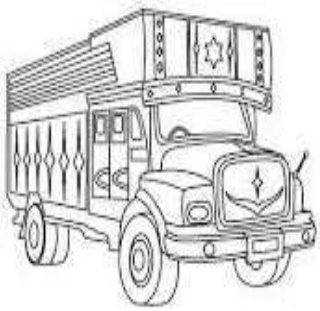

…… 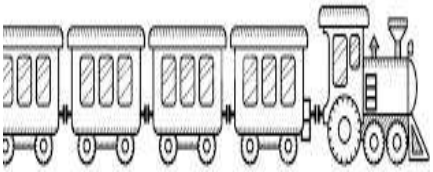 …….

Q.4) Read the paragraph given below and answer the questions.

Rahul and his 4 family members wants to go for trip to Aurangabad from Ahmednagar. Aurangabad is 135 KM away from Ahmednagar. There is no direct train from Ahmednagar to Aurangabad. Ticket cost for a person is RS. 150.

A) How many total members are going for trip ?

Ans : ……

B] Which means of transport they can choose Train ,Bus or Flight?

Ans :- ……..

C] What is cost of 2 person's ticket from Ahmednagar to Aurangabad?

Ans : - …….

Q5) Write a poem **or** few lines related with vehicles.

Ans…….……

……

……

……

……

…….....

KENDRIYA VIDYALAYA SANGATHAN, MUMBAI REGION

GRADED WORKSHEET

CLASS: 2 **SUBJECT : EVS** **CHALLENGE – A**

Name of the KV :- _____ **Lesson : CLOTHES**

Name of the Student: _____**Roll No.:** -_____**Section**: _____

Date:_____ **Sign of Teacher :** _____

Q1. Fill in the blanks by choosing correct option from the bracket.

1. We wear ---------- to cover our body. (Clothes/ cotton)

2. Clothes ----------our body from the heat and cold. (Protect/water)

3. Clothes make us --------- smart.(Look/ play)

4. Early man wore leaves, barks of trees, ---------- of animals as clothes.(Skin, blood)

5. Cotton clothes keep us cool in ----------(Summer/rainy/winter)

Q2. Match The Following:

a) Cotton Clothes	1. Man-made fibre
b) Gum Boots	2. Cotton plant
c) Nylon	3. Summer Season
d) Cotton	4. Uniform
e) Policeman	5. Rainy Season

Q3

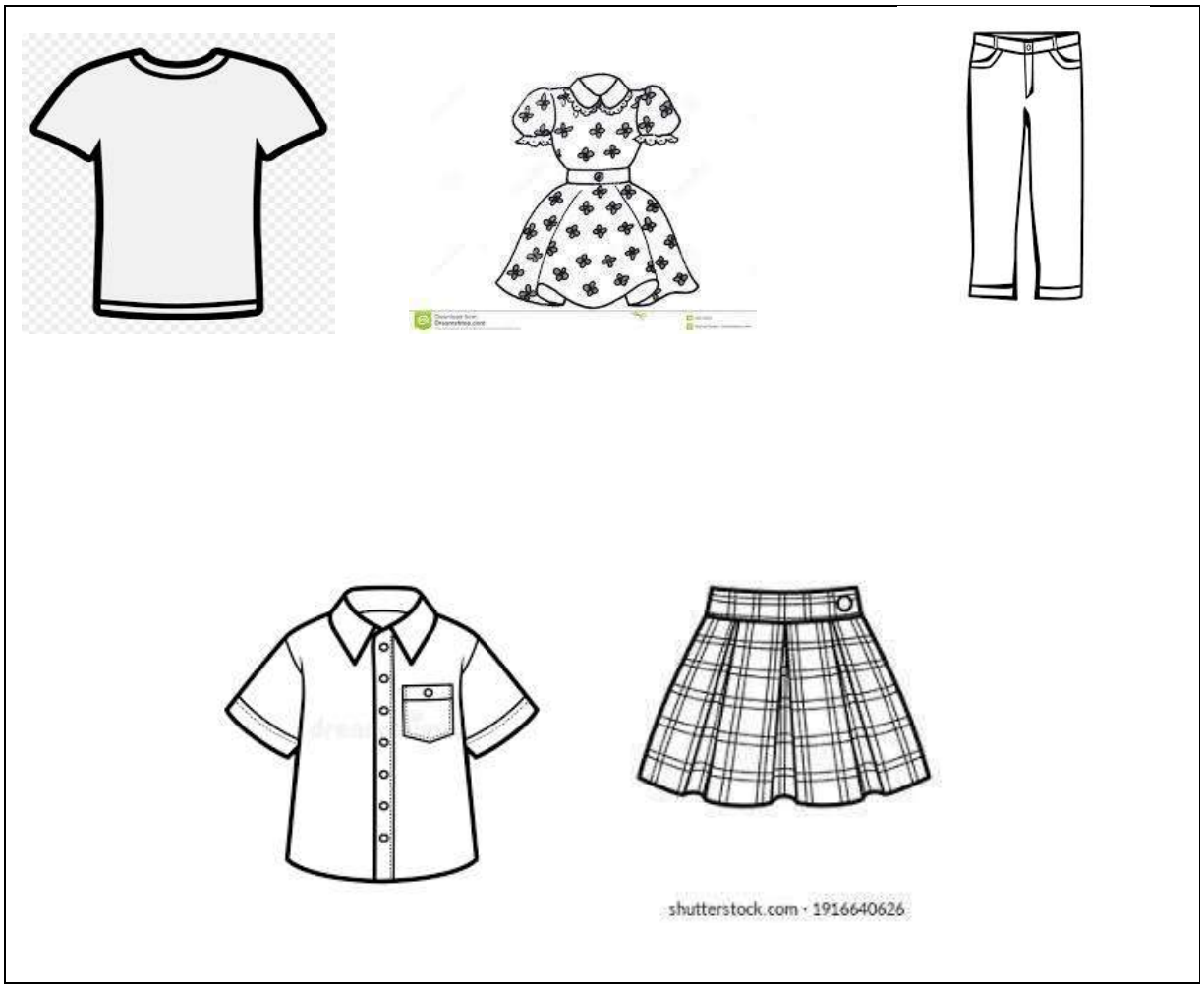

. Circle any two items of clothing that are your favourites.

Q 4

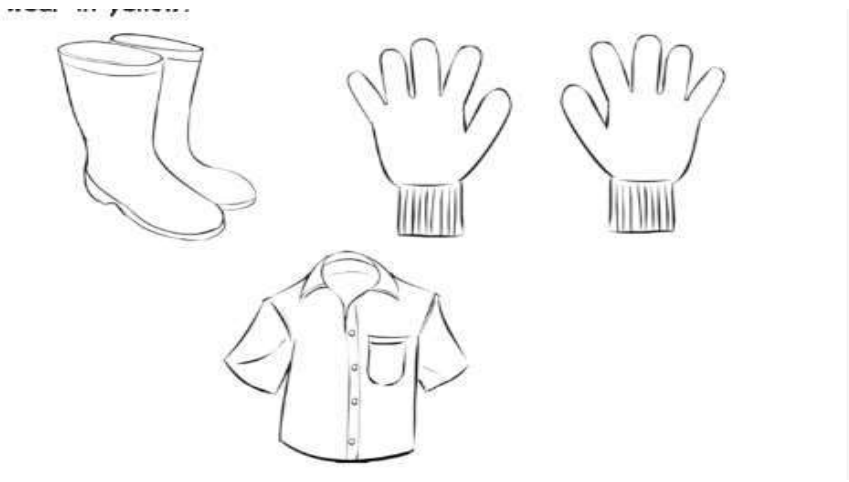

Colour summer wear in blue, winter wear in red and rain wear in yellow.

Q 5. Put a smiley face in front of a correct sentence and a sad face in front of an incorrect sentence.

a. I wear gumboots in the rainy season. -------

b. I wear cool cotton clothes in Summer.---------

c. I wear a raincoat in winter. ---------

d. I wear special clothes during festivals. ----------

e. I wear school uniform in birthday party. ---------

KENDRIYA VIDYALAYA SANGATHAN, MUMBAI REGION

GRADED WORKSHEET

CLASS: 2 **SUBJECT : EVS** **CHALLENGE – B**

Name of the KV :- _____ **Lesson : CLOTHES**

Name of the Student: _____**Roll No.:** -_____**Section**: _____

Date:_____ **Sign of Teacher :** _____

Q1. Choose the incorrect statement from the following [ ]

A) We wear cotton clothes in summer.

B) We wear woollen clothes in summer.

Q2. How do you feel when you wear sweater on a cold day. [ ]

A) Warm
B) Cold

Q3) We should wear ---------- clothes. [ ]

A) Clean
B) Dirty

Q4) Odd one out [ ]

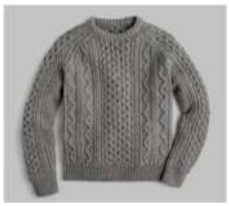

(A)

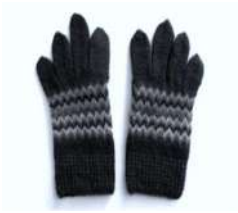

(B)

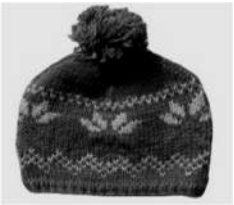

(C)

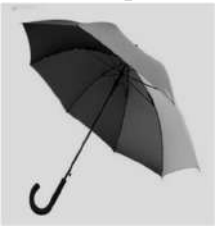

(D)

Q5) Why do we wear rain coat on a rainy day? [ ]

A) To keep us wet.
B) To keep our body dry.

Q6) Which of the following material is wrongly grouped in the chart below?

From plants	From animals
Silk	Wool
Cotton	Leather

[ ]

A) Wool
B) Silk
C) Cotton
D) Leather

Q7) Sarika uses a certain coat in very cold weather, the coat she chooses should be made of [ ]

A) Cotton
B) Wool
C) Silk

Q8) Soham is feeling very hot on summer day. He is sweating too much due to the burning sun. What clothes will make him feel comfortable? [ ]

A) Cotton clothes
B) Nylon clothes
C) Woollen clothes
D) Silk clothes

Q9) Woollen clothes are mostly used in [ ]

A) Summer
B) Rainy days
C) Winter
D) Both A and B

Q10) The people who weave clothes are called [ ]

A) Weavers

B) Salesmen

C) Tailor

D) Worker

Q11) Which of the following is most suitable for making umbrellas? [ ]

A) Cotton

B) Woollen

C) Water proof materials

Q12) Men in olden days used to wear [ ]

A) Leaves of trees

B) Skin of animals

C) Both A and B

Q13) Name two people who wear uniforms at work.

Q14) What do clothes protect us from?

KENDRIYA VIDYALAYA SANGATHAN, MUMBAI REGION

GRADED WORKSHEET

CLASS: 2 **SUBJECT : EVS** **CHALLENGE – C**

Name of the KV :- _____ **Lesson : CLOTHES**

Name of the Student: _____**Roll No.:** -_____**Section**: _____

Date:_____ **Sign of Teacher :** _____

Choose the correct option.

Q.1) Raju is feeling very hot on a summer day . He is sweating too much due to the blazing sun. What clothes will make him feel comfortable? ( )

a) Woolen clothes b) Cotton clothes

c) Nylon clothes d) Silk clothes

Q2) Silk is obtained from the cocoons of ( )

a) Earthworm
b) houseflies

c)sheep

d) silkworms

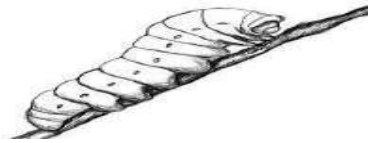

Q3) Silk and woolen clothes are often damaged by _____ ( )

a) fungus b) insects

c) bacteria d) animals

Q4) To protect silk and woolen clothes, we should use ( )

a) medicines b) salt solution

c) benzene d) naphthalene balks

Q5) Which of the following is a hand woven fabric ? ( )

a)polyester b) nylon

c) khadi d) beryline

Q6)

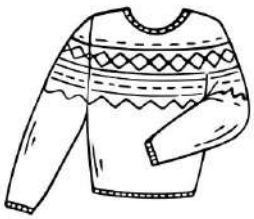

Which of the following clothes absorb sweat?

a) polyester b) woolen

c) cotton d) terylene

Q7)

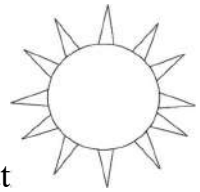

On a hot day,it is more suitable to wear white clothes rather than dark colored clothes because white clothes. ( )

a) Protect us from cold b) reflect the heat

C) Are good absorbers of heat d) none of above

Q8) Mohit wears a rain coat to go out in rain. Which of these properties of the rain coat is needed here? ( )

a) Light c) hard

b) Water proof d) porous

Q9) Which of the following is not a synthetic fiber? ( )

a) Linen c) polyester

b) Terylene d) Textron

Q10) Jute fiber is obtained from the _____of jute plant. ( )

a) Leaves c) seed

b) Root d) stems

Q11)

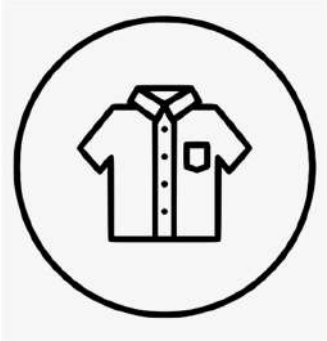

Clothes wear by a soldier, factory worker and students are called…… ( )

a) Fancy clothes b) Uniforms

c) Traditional clothes d) casual clothes

Q12) Which of the following object are made from nylon? ( )

a) Umbrella c) raincoat
b) Rope d) all of these

Q13) Naphthalene balls are kept between layers of clothes to ….( )

a) Make cloths brighter c) protect clothes from insects

b) Make clothes smell better d) none of these

Q14) Which of the following clothes absorb sweat? ( )

a) Woolen c) polyester
b) Cotton d) rayon

Q15) Which of the following is false. ( )

a) Plant-silk c) animal-wool
b) Plant-cotton d) animals-leather

KENDRIYA VIDYALAYA SANGATHAN, MUMBAI REGION

GRADED WORKSHEET

CLASS: 2 **SUBJECT : EVS** **CHALLENGE – A**

Name of the KV :- _____ **Lesson :- PLANTS**

Name of the Student: _____**Roll No.:** -_____**Section**: _____

Date:_____ **Sign of Teacher :** _____

Q 1) Fill in the blanks with correct option:

a) Some plants are short but strong. They are _____ (Tree / shrub)

b) _____ plant have strong stem. (Herb / Tree)

c) _____plant is a creeper. (Pumpkin / pea)

d) Plants give us _____. (Food / water)

e) _____ plants have weak stem. (Herb / Tree)

Q 2) Match the following types of plants with correct pictures:

S.NO.		
1	Herb	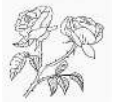
2	Shrub	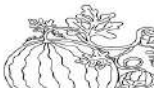
3	Climber	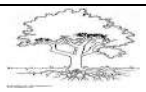
4	Creeper	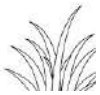
5	Tree	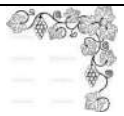

Q3) Observe the pictures and complete the words

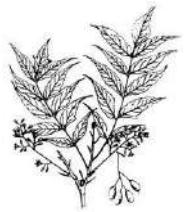

N__ __ m

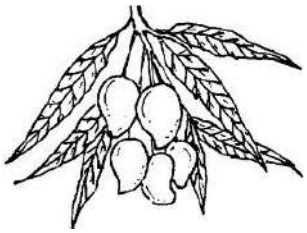

Ma__ g ___

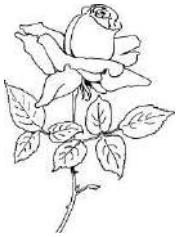

R__s__

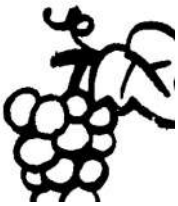

G__a p__s

Q4) Circle the correct name of following medicinal plant:

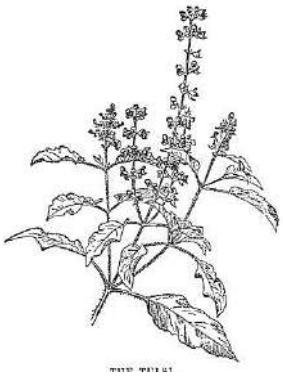

Neem / Tulsi

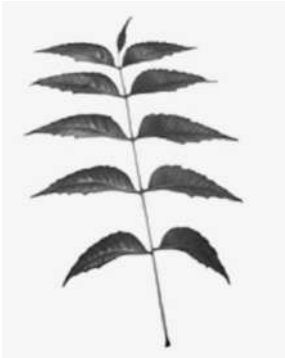

Neem / Mint

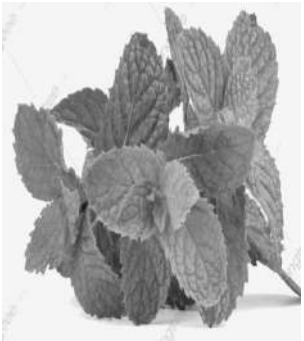

Eucalyptus / Mint

Q 5)

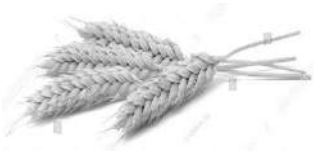

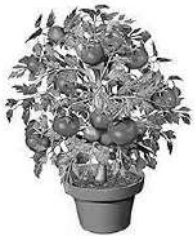

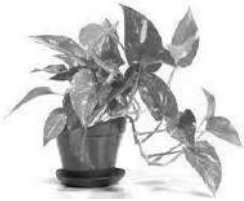

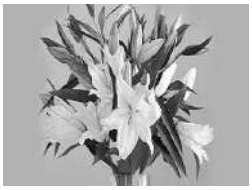

Encircle the plants that give us food :

Q 6

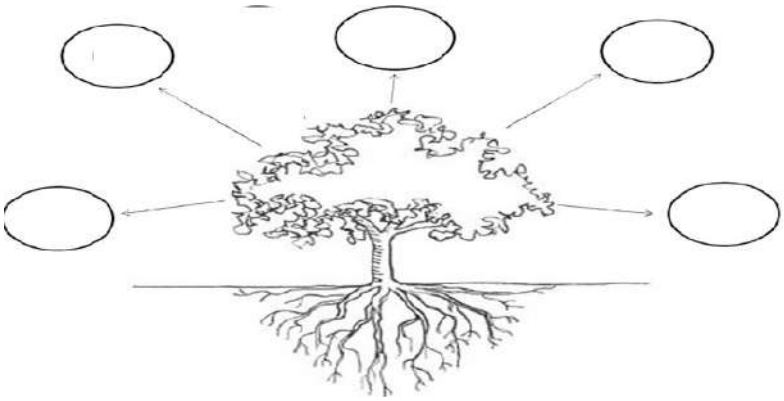

)Write/ Draw any five things which we get from plants.

Q.7

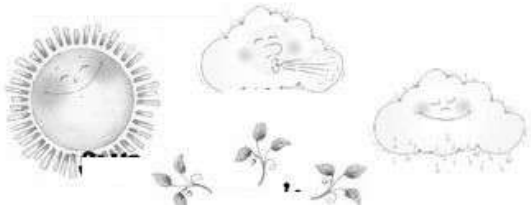

) Look at the picture and write the things needed for plant to grow .

A plant needs _____ , _____ and _____ to grow.

Q 8)

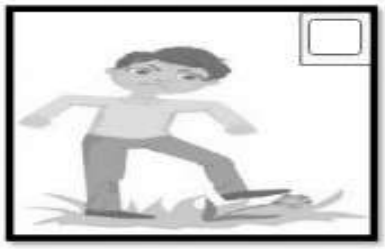

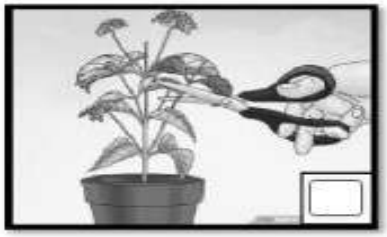

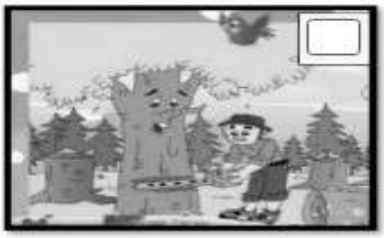

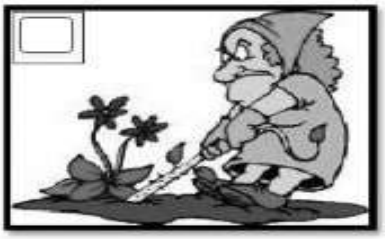

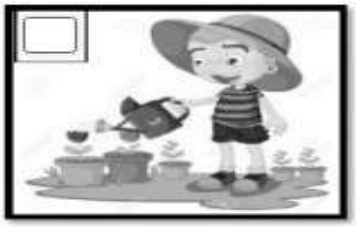

Tick (√) on the pictures that show taking care of plants.

Q.9) Circle the odd one out:

a) Apple Potato Flower Car

b) Paper Gum Fresh air Stone

KENDRIYA VIDYALAYA SANGATHAN, MUMBAI REGION

GRADED WORKSHEET

CLASS: 2 **SUBJECT : EVS** **CHALLENGE – B**

Name of the KV :- _____ **Lesson :- PLANTS**

Name of the Student: _____**Roll No.: -**_____**Section**: _____

Date:_____ **Sign of Teacher :** _____

Q.1

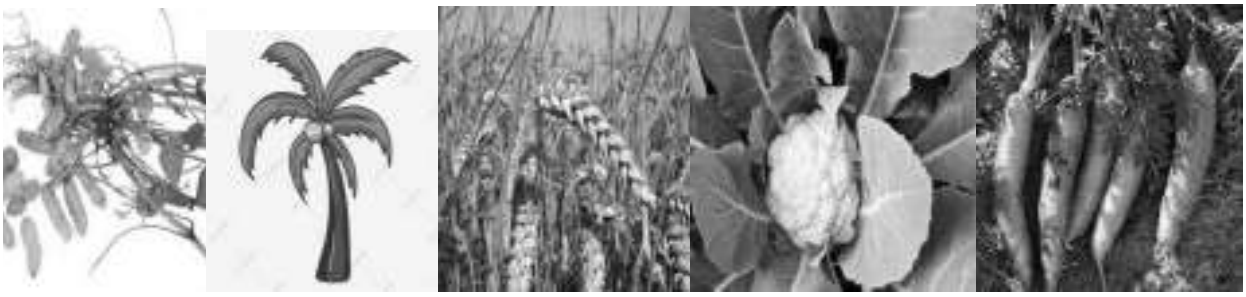

Observe the following pictures and write their name.

Q-2. Give two examples of each kind of plant:

1. Shrubs : _____ , _____
2. Herbs : _____ , _____
3. Climbers : _____ , _____
4. Creepers : _____ , _____
5. Eatable roots:_____ , _____

Q.3 Fill in the blanks with words given below:

Wheat **Stem** **Wood** **Flavour** **Creepers** **Rice**

1. Watermelon and Pumpkin are examples of _____.

2. Ginger and turmeric are used to add_____ to our food.

3._____ and _____are examples of grains and cereals.

4. Furniture is made from the_____ of plants.

5. The_____ of a tree is called trunk.

Q. 4) Match the group:

1. Small plants with soft stem	A banyan Tree
2. Small plants with hard stem	A trees
3. Plants need support	Herbs
4. Very big plants is called	Shrubs
5. A tree lives hundred years	Climber

Q 5) Tick(√) the correct option.

1.Carrot is a root/ stem.

2.Rose plant is a herb /shrub.

3.Tea and coffee are spices / beverages.

4. Pumpkin is a Climber / Creeper.

5.Plants are living/ non-living things.

Q 6) Write a slogan on Save trees.

Q 7) What does a plant need to grow?

Ans: _____

Q. 8) Name two medicinal plants.

Ans: _____, _____

Q 9) How will you take care of plant that you planted at your home?

Ans : _____

Q.10) What will happen if you will not water a plant for two days?

Ans_____

Q 11) I am used for storage of food grains. Guess who am I ?

Ans : _____

Q.12 Tick(√) the correct option.

A] Who takes care of plants in garden, society and in school?

a) Barber b) Tailor c) Gardener d) Teacher

B] Which of the following things a plant needed to grow?

a) air b) water c) sunlight d) All of the above

C] Grandmother gives me _____ when I suffer from toothache.

a) Tulsi b) Turmeric c) Neem d) Clove

D] Which of the following is not a medicinal plant?

a) Mint b) Turmeric c) Chilli d) Neem

KENDRIYA VIDYALAYA SANGATHAN, MUMBAI REGION

GRADED WORKSHEET

CLASS: 2 **SUBJECT : EVS** **CHALLENGE – C**

Name of the KV :- _____ **Lesson :- PLANTS**

Name of the Student: _____**Roll No.:** -_____**Section**: _____

Date:_____ **Sign of Teacher :** _____

Q 1)

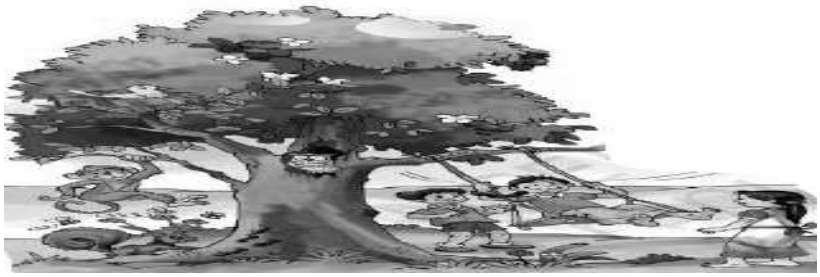

Observe the following picture and write in three lines how plant is useful for all of us?

Ans:

_____

_____

_____

Q 2)

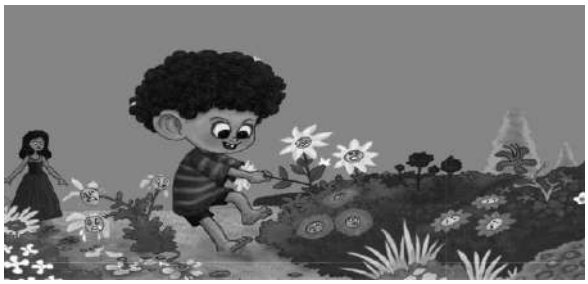

If all flowers of a plant are plucked, what will happen? Tick(√) the correct option.

a) Fruits will not be formed.
b) The plant cannot produce seed.
c) Both a and b
d) None of the above.

Q.3) Observe the following picture and write the type of plants you see.

Ans : 1 _____ (_____) 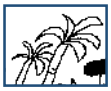

2. _____ (_____) 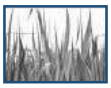

3. _____ (_____ plant) 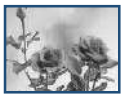

Q.4)

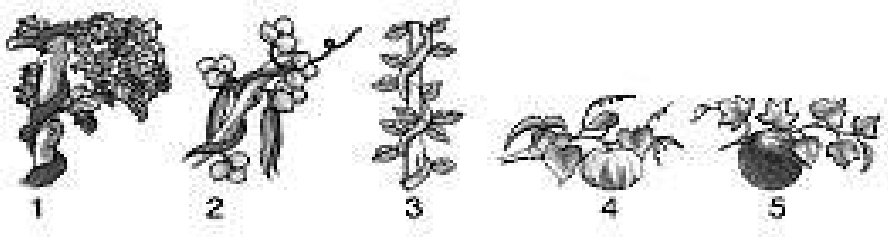

Which of the following are creepers? Tick(√) the correct option.

a. 1, 2, 3
b. 4, 5
c. 1, 4, 5
d. 1,2,3,4,5

Q.5) Identify the plants name shown below and how are they different from one another?

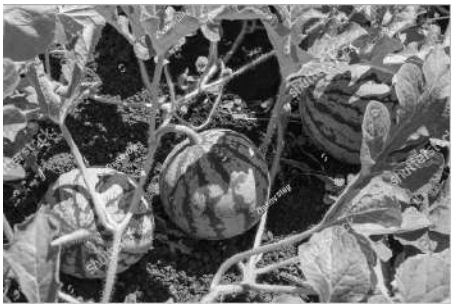

PICTURE A

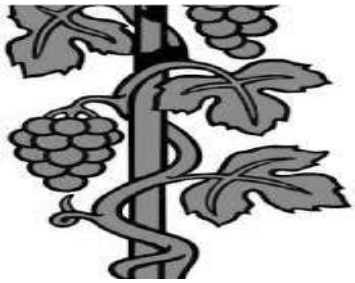

PICTURE B

Ans : _____ Ans : _____

PICTURE A	PICTURE B

Q .6)

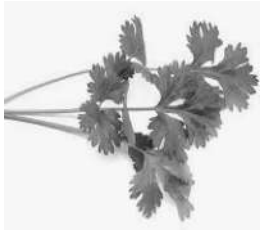

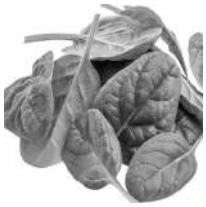

What are the similarities between the plants having the leaves as shown below:

a. These plants are very small plants.
b. They have soft stems.
c. They are called herbs.
d. All of the above

Q.7) Radha went to the garden and observed many plants. She is now asking a riddle to her brother. Tick(√) the correct option.

a. I am a flower.
b. I give perfume.
c. I am a shrub.
d. I have thorns.

i) Lotus ii) sunflower c) Rose d) Mint

Q.8) Rani suddenly got a toothache at night. As no doctor is available, which of the following will her mother give her to reduce the toothache.

a) Chilli b) Salt c) Sugar d) Clove

KENDRIYA VIDYALAYA SANGATHAN, MUMBAI REGION

GRADED WORKSHEET

CLASS: 2 **SUBJECT : EVS** **CHALLENGE – A**

Name of the KV :- _____ **Lesson :- ANIMALS**

Name of the Student: _____**Roll No.:** -_____**Section**: _____

Date:_____ **Sign of Teacher :** _____

1.

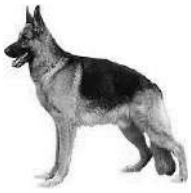

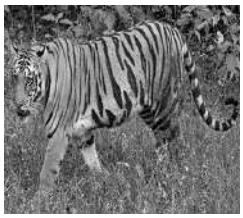

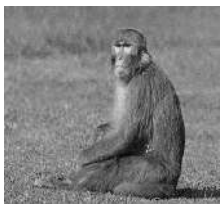

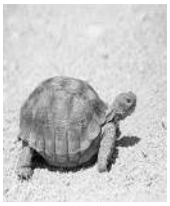

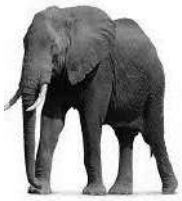

Observe the picture and choose the correct name:

Dog/cat lion/tiger monkey/rabbit Tortoise /snake elephant /giraffe

2.Choose the correct word and fill in the blanks:

1. Fishes live in ____. (kennels / water)
2. ____ live in stables. (Cows / Horses)
3. ____ lives in web. (Honey-bee / Spider)
4. Birds live in a ____. (nest / coop)
5. ____ lives in a hive. (Bees / Snake)

3. Encircle the correct answer

i- Young one of sheep **Lamb/ Cub**

ii- National animal of our country **Zebra /Tiger**

iii- Beautiful insect is **Butterfly / Cockroach.**

iv- Insect give us honey **Honey bee / housefly**

v- Animal lives both on land and in water. **Frog / Fish**

4.Divya and Aahana are discussing about animals. Help them to find one word for:

A. Animal that gives us eggs . _____

B. Animal use for carrying load. _____

C. Insect give us honey_____

5.Choose the correct sound of the animal.

a) A cow _____.

Moos barks hiss

b) A dog _____.

Moos barks hiss

6.

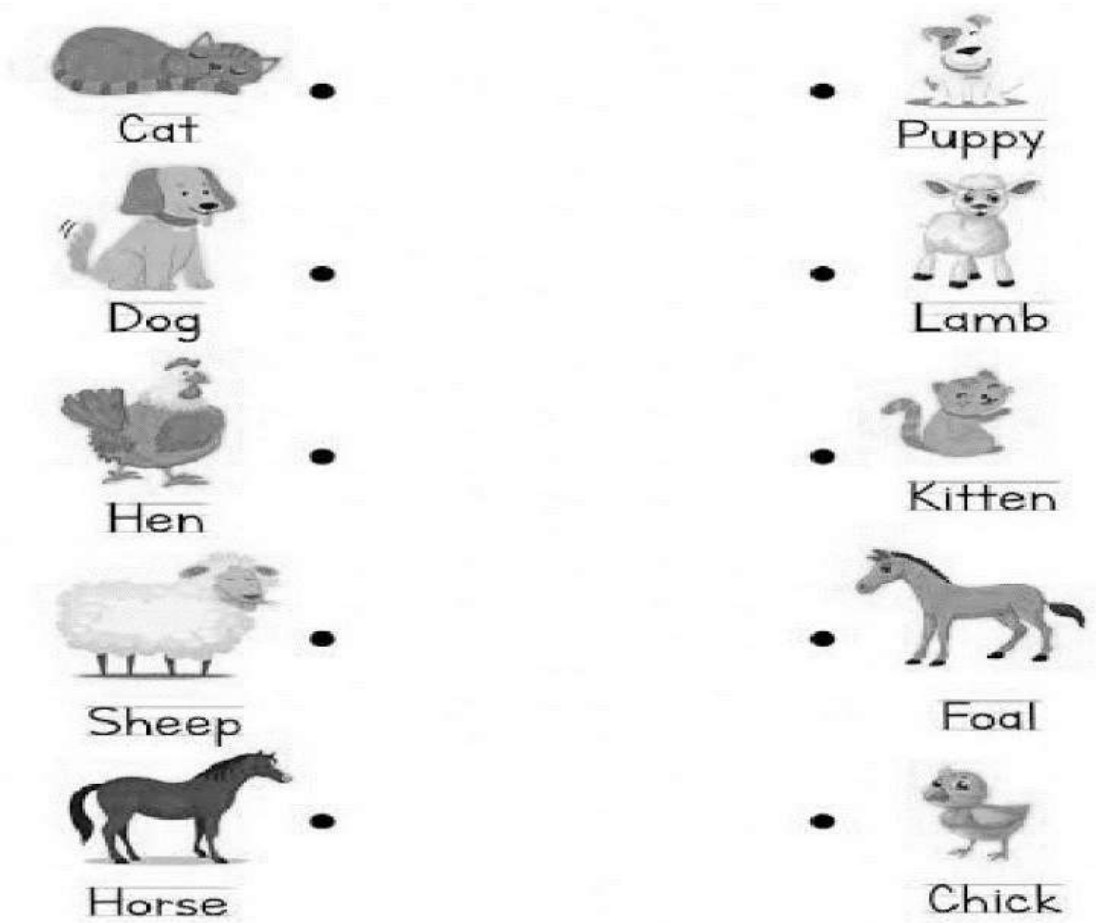

Match the animals and their young ones:

KENDRIYA VIDYALAYA SANGATHAN, MUMBAI REGION

GRADED WORKSHEET

CLASS: 2 **SUBJECT : EVS** **CHALLENGE – B**

Name of the KV :- _____ **Lesson :- ANIMALS**

Name of the Student: _____**Roll No.:** -_____**Section**: _____

Date:_____ **Sign of Teacher :** _____

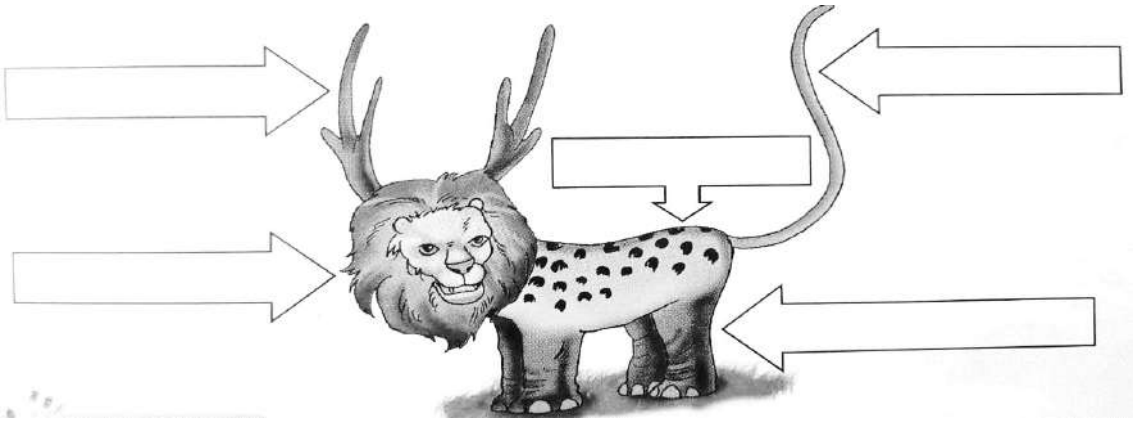

Q.1) Look at the picture and name the parts of animal:

Q.2) Classify land and water animals

Dog, cow, octopus, fish

Land animals	Water animals

Q.3) What animal am I?

A) I eat grass and I provide milk to human beings. I have 4 legs.

A .Dog b. Cow c. Monkey d .Cat

B) I am a soft and furry pet. I have sharp teeth and claws. I like to eat mice.

a. Ox b. Bear c. Cat d. Elephant

C) I can smell things and have 4 legs. I can wag my tail and like to play.

A .Tiger b. Goat c. Elephant d. Dog

D) I can smell things and have 4 legs. I can wag my tail and like to play.

a. Tiger b. Goat c. Elephant d. Dog

E) I am very big and heavy. I have 4 legs and 2 big ears. My long nose is known as a trunk.

a. Zebra b. Tiger c. Elephant d. Monkey

Q.4) Complete the given table:

Animals	We get
cow	
sheep	
honey bee	
hen	

Q.5)

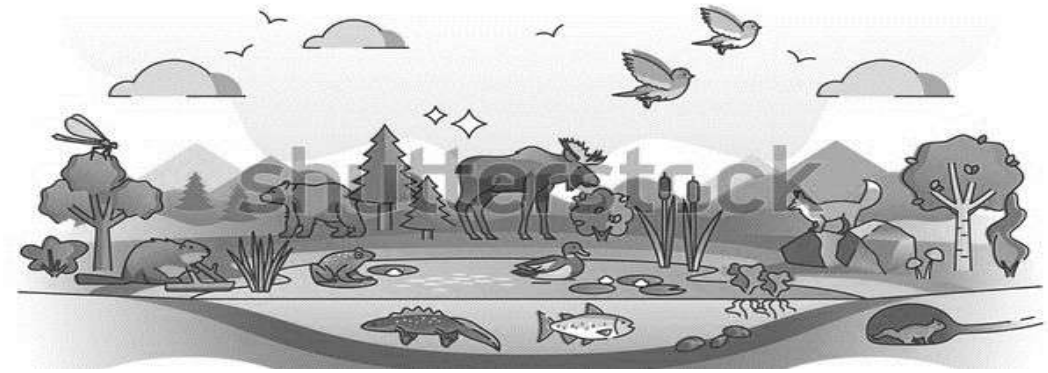

Look at picture and find out water animals and land animals:

Water animals: _ _____

Land animals; _____

Q.6) Fill in the blanks:

plant eating animal, Insects, flesh eating animal, Grow

A. Cow is a _____.

B. Lizard eats _____.

C. All animals need food to _____ .

D. Some animals eat flesh of other animals are called _____

Q.7) Name any two wild animals and domestic animals.

_____

_____

KENDRIYA VIDYALAYA SANGATHAN, MUMBAI REGION

GRADED WORKSHEET

CLASS: 2 **SUBJECT : EVS** **CHALLENGE – C**

Name of the KV :- _____ **Lesson :- ANIMALS**

Name of the Student: _____**Roll No.:** -_____**Section**: _____

Date:_____ **Sign of Teacher :** _____

Q1) Which of the following animals live on land?

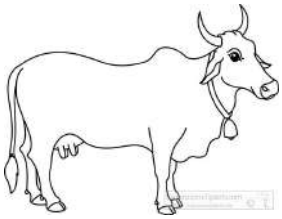

A

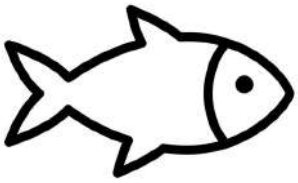

B

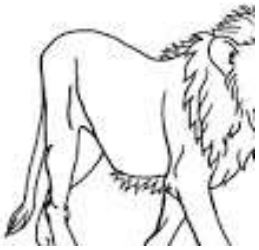

C

i) Only A

ii) Only B

iii) A and B

iv) A and C

Q 2) Which of the following animals live in forest?

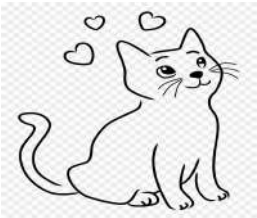

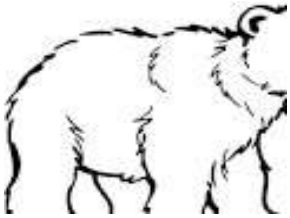

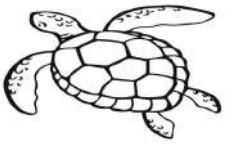

a) a cat

b) a bear

c) a turtle

d) None of the above

Q 3) Which of the following animal is called the Ship of the Desert?

a) Rhinoceros b) Camel c) Sheep d) All of the above

Q 4)

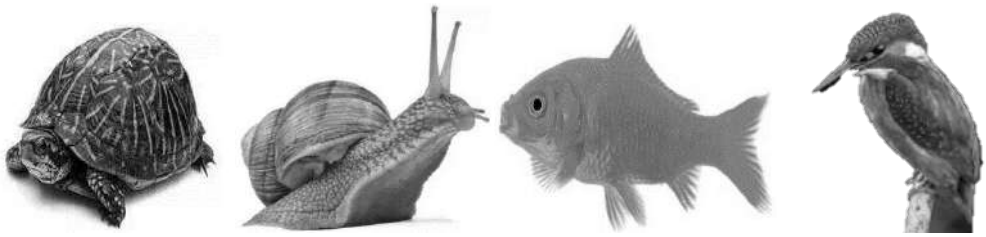

Which of the following animals cannot live without water?

Tortoise Snail Fish Bird

a) Tortoise
b) Snail
c) Fish
d) Bird

Q 5)

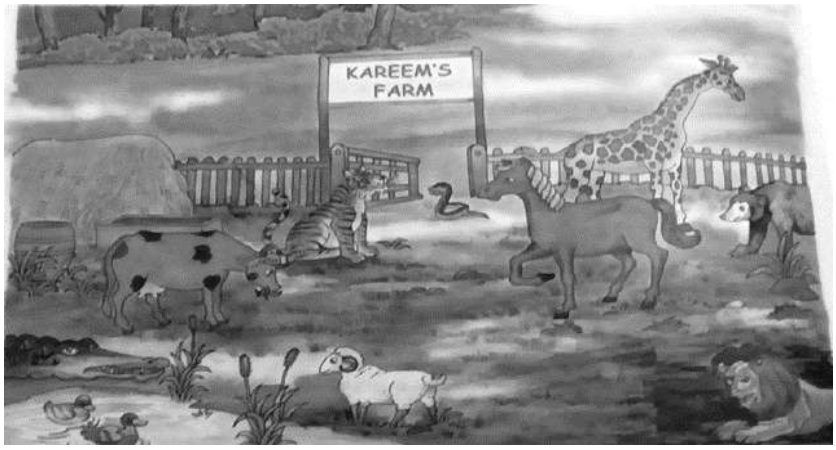

Some wild animals from the forest have come into Kareem's farm. He wants to send them back to the forest. Help Kareem identify the animals.

a) Cow, Horse, Duck, Sheep, Hen, Snake
b) Lion, Bear, Tiger, Snake, Crocodile, Giraffe
c) Lion, Bear, Sheep, Duck, Crocodile, Giraffe
d) None of the above

Q 6) The spellings of the names of four domestic animals have been jumbled up. Unjumble and write the correct names.

a) Y K D E N O : _____ b) A O T G : _____

c) W O C: _____ d) N E X O: _____

Q 7) Find the pair of animal and their young one, which does not match:

S.NO.	ANIMAL	YOUNG ONE	Tick on correct option. (√)
1	Sheep	Lamb	
2	Dog	Puppy	
3	Hen	Calf	
4	Cat	Kitten	

Q 8)

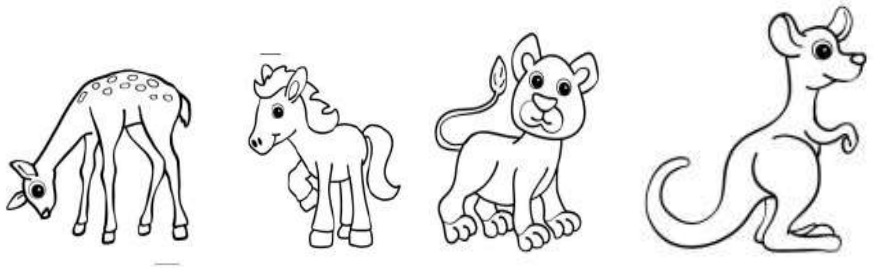

Following are the pictures of Young Ones of animals. Choose the correct option:

A	B	C	D
i) A – Fawn	B – Foal	C – Cub	D – Joey
ii) A – Joey	B – Cub	C- Foal	D – Fawn
iii) A – Foal	B - Fawn	C – Joey	D – Cub
iv) A – Pup	B – kitten	C- Duckling	D - Calf

KENDRIYA VIDYALAYA SANGATHAN, MUMBAI REGION

GRADED WORKSHEET

CLASS: 2 **SUBJECT : EVS** **CHALLENGE – A**

Name of the KV :- _____ **Lesson :- AIR**

Name of the Student: _____**Roll No.: -**_____**Section**: _____

Date:_____ **Sign of Teacher :** _____

Q1. Fill in the blanks.

a) Air is a _____ resource. (man made/Natural)

b) _____ is all around us. (Air/ Water)

c) All living things need air to _____. (live/ eat)

d) We can not _____ air. (touch/ Feel)

Q2. Answer the following.

a) What is air made of?

_____

_____

_____

b) What are the types of air?

_____

_____

_____

c) Write 3 uses of air.

_____

_____

_____

Q3. Match it.

A	B
Wind	Gentle moving air
Space	Moving air
Breeze	Strong wind along with rain
Storm	Empty area

Q4. Choose the correct answer.

A] Which of the following can not be seen?

a. Water
b. Air
c. Land
d. All

B] Which of the following present all around us?

a. Water

b. Air

c. Animals

d. Plants

C] Plants keep air _____ & clean.

a. Fresh

b. Hot

c. cool

d. All

Q5.

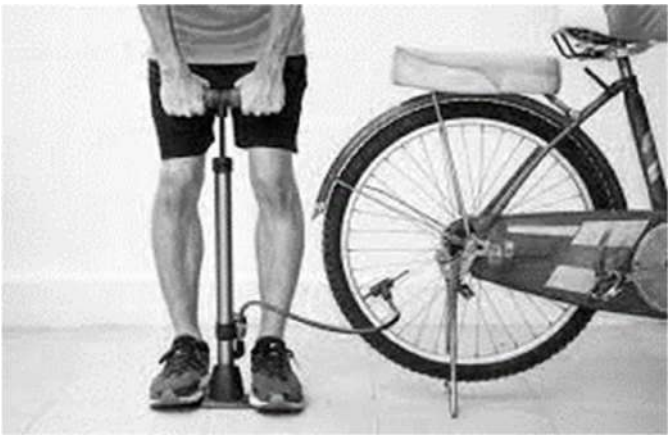

Observe the picture and write the answers.

The man fills _____ in the cycle tyres.

Q6.

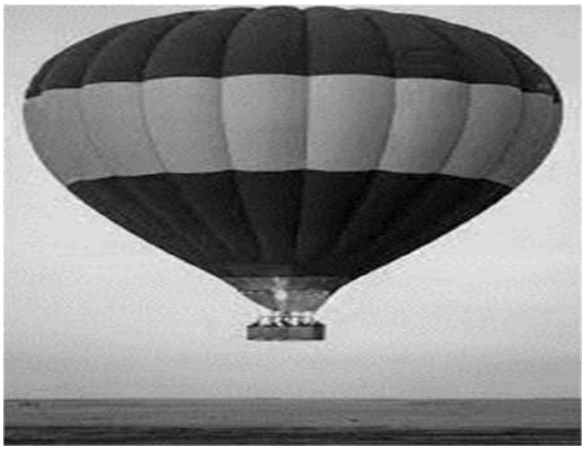

What is this in picture?_____

KENDRIYA VIDYALAYA SANGATHAN, MUMBAI REGION

GRADED WORKSHEET

CLASS: 2 **SUBJECT : EVS** **CHALLENGE – B**

Name of the KV :- _____ **Lesson :- AIR**

Name of the Student: _____**Roll No.: -**_____**Section**: _____

Date:_____ **Sign of Teacher :** _____

Q1. Fill in the blanks.

a. We need _____ to live. (Air/ Pencil)
b. We can _____ air. (touch/feel)
c. _____ air makes us sick. (clean air/ Dirty air)

Q2. Which of the following needs air?

a. Human being
b. Plants
c. Animals
d. All

Q3. Plants keep air fresh & _____.

a. Dirty
b. Clean
c. Hot
d. Cold

Q4. Food, Water and _____ are our basic needs.

a. Plants
b. Animals
c. Air
d. Toys

Q5. Air has _____.

a. Weight

b. Smell

c. Light

d. All

Q6. Answer the following questions.

a. What will happen if we breathe in dirty air?

_____
_____
_____

b. Why we should not light crackers?

_____
_____
_____

c. How does air get dirty?

_____
_____
_____

d. What should we do to keep the air clean?

_____
_____
_____

e. What is a wind?

_____
_____
_____

f. What is a storm?

_____
_____
_____

Q.7. Write 2 uses of air.

_____
_____
_____

Q.8. What is air made of?

_____
_____
_____

Q.9. What are the types of air?

_____
_____
_____

KENDRIYA VIDYALAYA SANGATHAN, MUMBAI REGION

GRADED WORKSHEET

CLASS: 2 **SUBJECT : EVS** **CHALLENGE – C**

Name of the KV :- _____ **Lesson :- AIR**

Name of the Student: _____**Roll No.: -**_____**Section**: _____

Date:_____ **Sign of Teacher :** _____

Q 1)

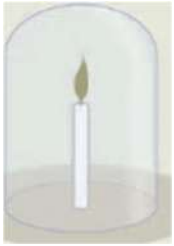

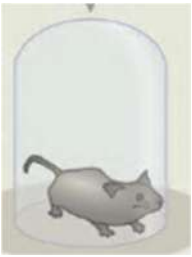

A burning candle and a rat is kept in a closed jar. What will happen? Explain the reason.

Ans :

_____

_____

_____

Q 2)

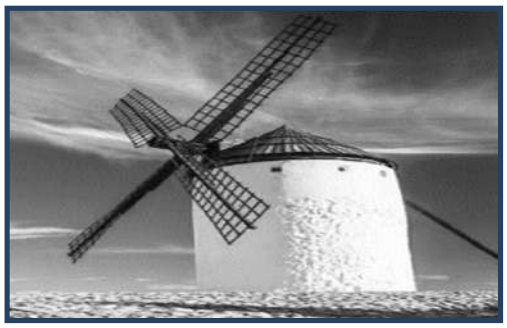

Wind – mills are used to

a) Grind flour.

b) Draw water from tube wells.

c) Generate electricity.

d) All of the above

e) None of the above

Q 3) Which of the following needs air to move?

a) Sail boat b) Flying a kite c) Moving a table d) Draw with a pencil

i) a and b

ii) b and c

iii) c and d

iv) All of the above

Q 4)

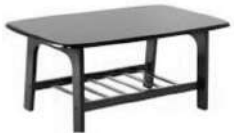

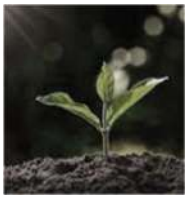

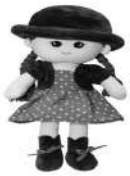

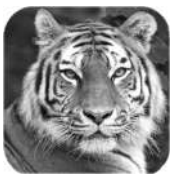

All living things need air to live. Which of the following need air to live?

a) Only plant

b) Only tiger

c) Doll and table

d) Plant and tiger

Q 5)

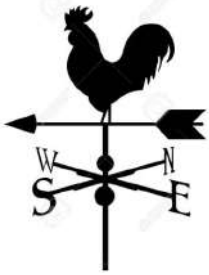

Identify the picture. What is it used for? What do N, S, E, W stand for?

Ans : _____

_____

_____

_____

_____

Q 6)

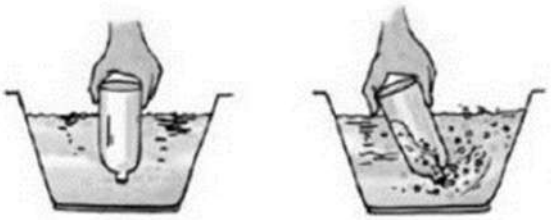

MAGIC TIME: Why does water not enter the upside down bottle in Picture A?

What happens in picture B? Explain.

A B

Ans : _____

_____

Q7)

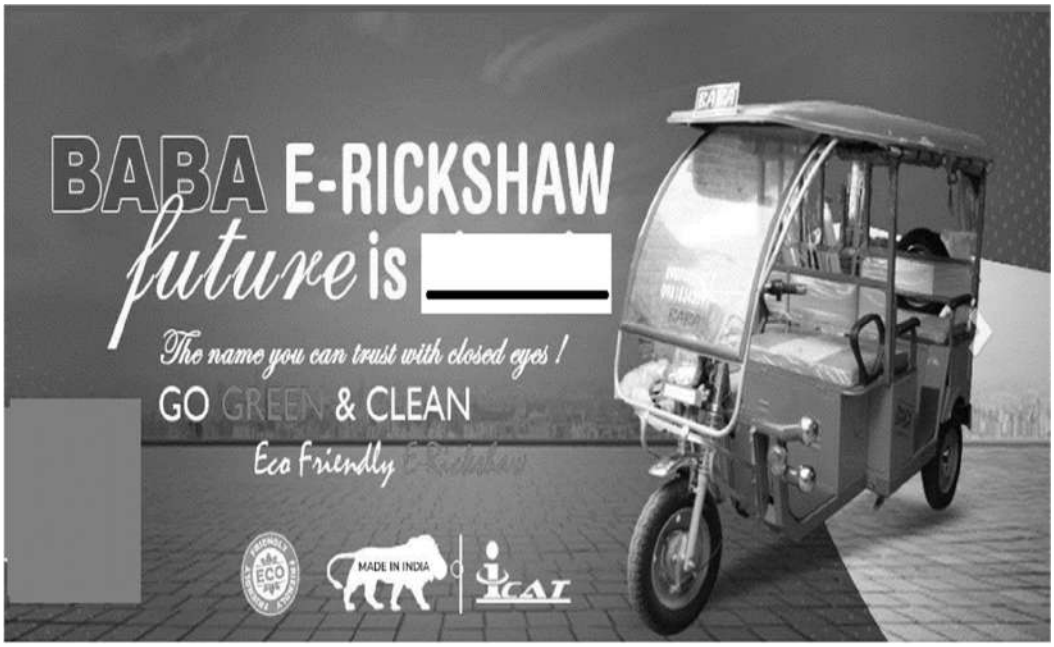

Ravi saw this advertisement in a newspaper. What does 'E 'stand for?

a) Energy b) electronic c) electric d) efficient

Q 8) What steps will you take to keep air clean in your house? Give at least two examples.

Ans : _____

_____

_____

Q 9) Which of the following are natural source of making air dirty?

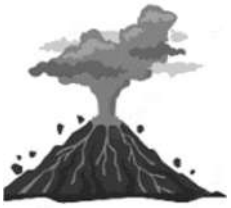

Volcano

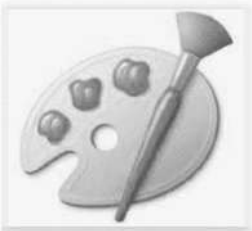

Paint

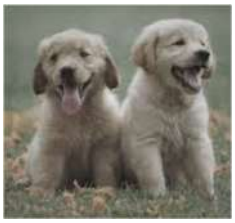

Animals

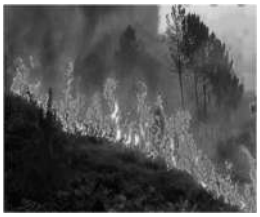

Forest fire

a. Paint

b. Animals

c. Volcano

d. Volcano and forest

KENDRIYA VIDYALAYA SANGATHAN, MUMBAI REGION

CLASS: 2 **SUBJECT : EVS** **CHALLENGE- A**

Name of the KV :- _____Lesson :- LIVING & NON LIVING THINGS

Name of the Student: _____Roll No.: -_____Section: _____

Date:_____ **Sign of Teacher : _____**

1. Draw arrows from animals to their homes to help them reach their home.

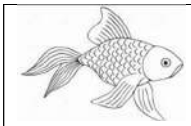	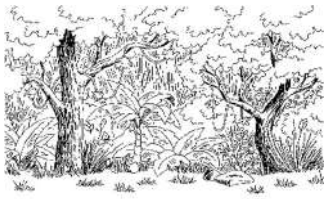
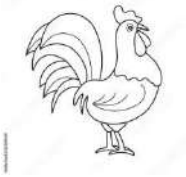	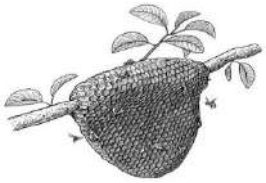
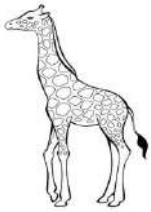	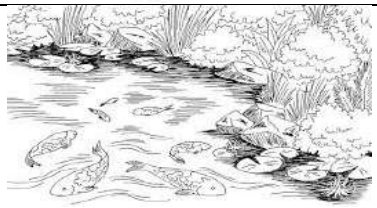
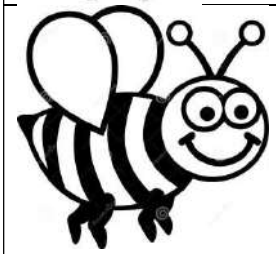	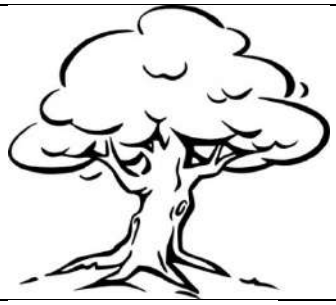
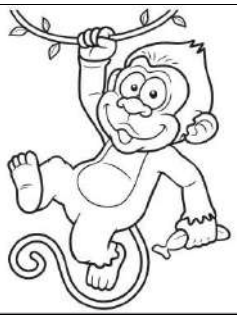	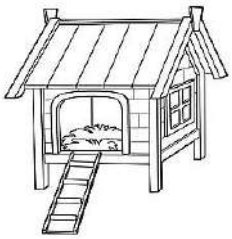

2. State True or False:

1) Cow is domestic animal. _____

2) Lion is a wild animal. _____

3) Rat eats only plants. _____

4) Horse lives in den. _____

5) Hen gives us eggs. _____

3. Answer following questions:

a) Classify as herbivores , carnivores and Omnivores

Herbivores (Plant eating animals)		Carnivores (Flesh eating animals)
	Lion	
	Cow	
	Dog	
	Goat	
	Tiger	
	Cat	
	Elephant	
	Giraffe	
	Horse	
	Deer	
	Zebra	
	Monkey	

Omnivores

4.

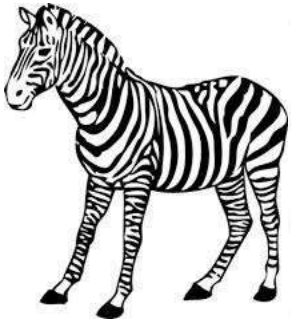

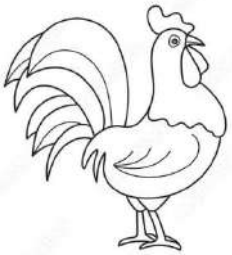

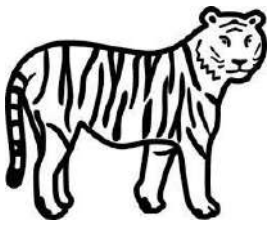

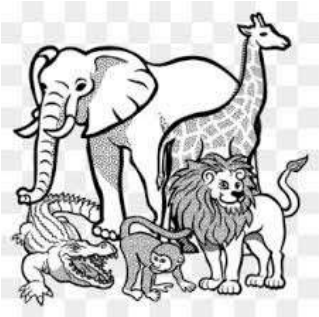

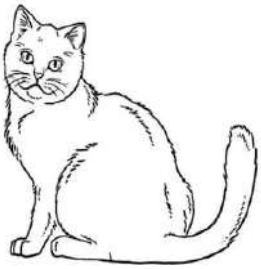

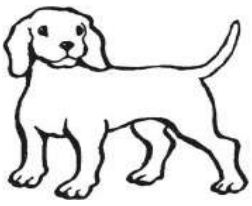

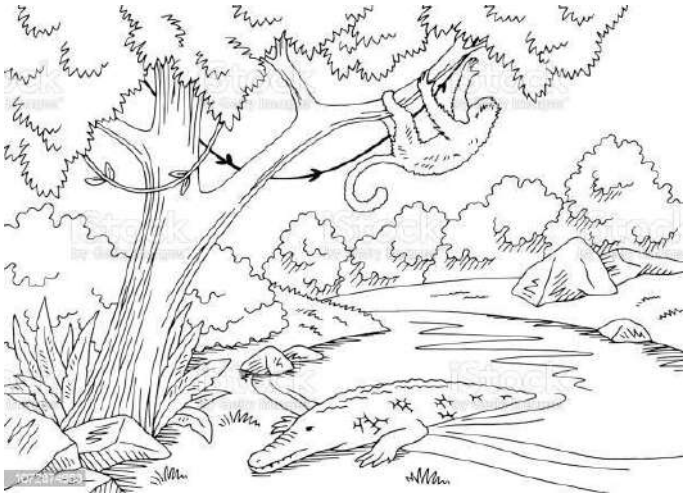

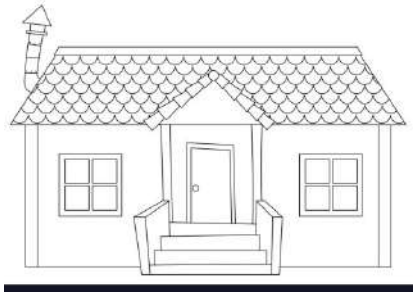

Take the wild animals to Jungle and Pet animals to the house and write their names in the table given below

Wild Animals	Pet Animals

KENDRIYA VIDYALAYA SANGATHAN, MUMBAI REGION

GRADED WORKSHEET

CLASS: 2 **SUBJECT : EVS** **CHALLENGE- B**

Name of the KV :- _____**Lesson :- LIVING & NON LIVING THINGS**

Name of the Student: _____**Roll No.: -**_____**Section**: _____

Date:_____ **Sign of Teacher :** _____

Q.1 Unscramble the words with the help of pictures to find the homes of the animals.

1.

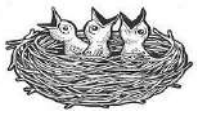

A bird lives in it ----------ETNS

2.

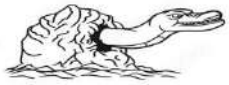

A snake lives in it ---------- OELH

3.

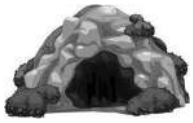

A lion lives in it----------END

4.

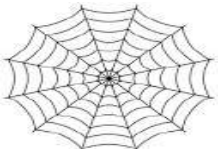

A spider lives in it----------BEW

5.

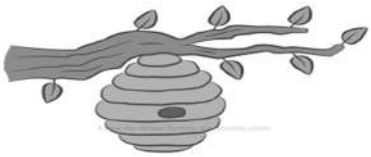

Bee lives in ----------IVEH.

Q.2 Complete the sentences with the help of words given below.

Hen , kind ,dog , sheep, pen

1. A _____ guards our homes.
2. We get eggs from the _____
3. We get wool from the_____
4. We should be _____ to animals.
5. A _____ is a non-living thing.

Q.3.Fill the table with YES or NO.

	DOES IT BREATHE?	DOES IT MOVE ON ITS OWN?.	DOES IT EAT ?
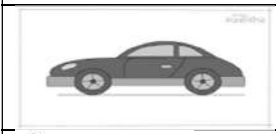			
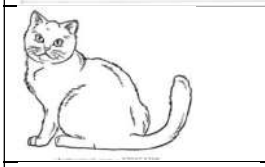			
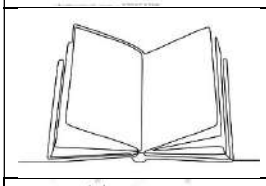			
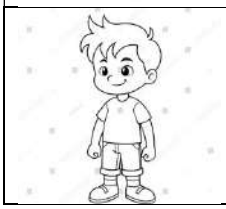			

Q.4.

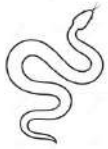

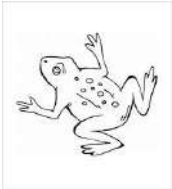

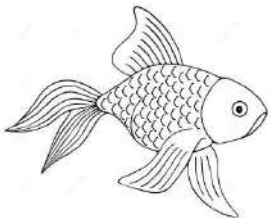

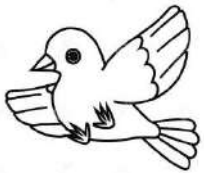

Match the movements of the following animals.

Fly

Swim

Hop

Crawl

KENDRIYA VIDYALAYA SANGATHAN, MUMBAI REGION

GRADED WORKSHEET

CLASS: 2 **SUBJECT : EVS** **CHALLENGE - C**

Name of the KV :- _____**Lesson :- LIVING & NON LIVING THINGS**

Name of the Student: _____**Roll No.: -**_____**Section**: _____

Date:_____ **Sign of Teacher :** _____

Q.1.Write L for the features of living things. Write NL for features of non-living things.

1.A snake crawling on the ground.

2. A teacher teaching in the class

3.A kite flying high in the sky.

4. A moving fan

Q.2.Riddle Time. Read the clues and guess the name of the living or non living things.

1.Humans love me as pet. I am well known for sniffing capability. Who am I?

ANS-……

2. I am made of seven colours. I am found in the sky. Generally after a shower of a rain .What am I ?

ANS-…….

3. I live in a water .My fins and tail help me move. Who am I ?

ANS-…….

4. I can not move on my own .But I can grow very tall. Who am I ?

ANS-……

Q.3. Match the following .

1.Table	Sense organ
2.Tongue	Gills
3. Fish	Lungs
4.Humans	Human made thing

Q.4. The following non living things are made with the help of living things. Name these living things.

1.WOOL-……

2.JAM-……

3.COTTON SHIRT-…….

4.PENCIL-…….

Q5.

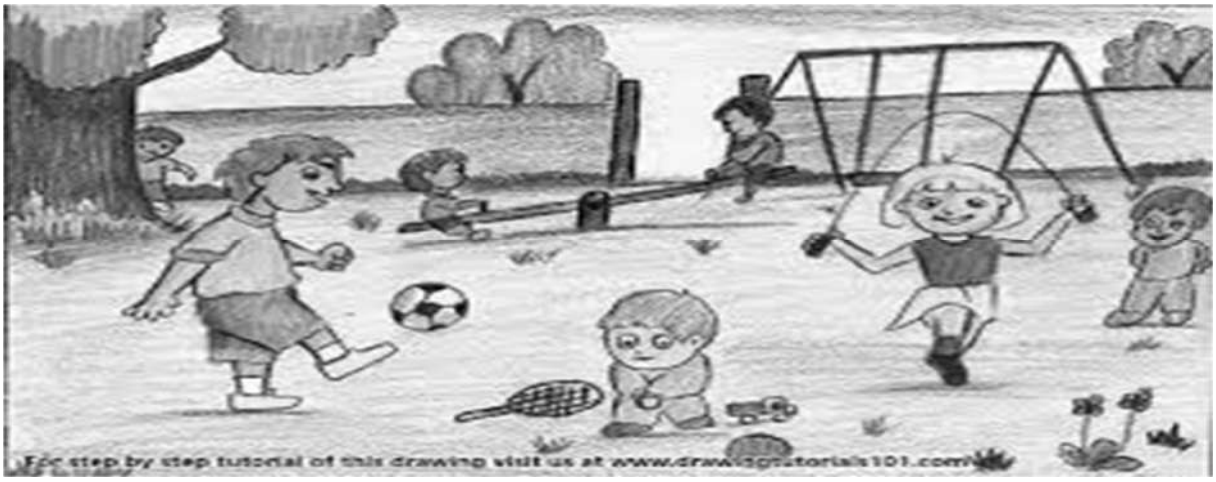

Observe the picture carefully and write the names of living and non living things you can see in the picture.

LIVING THINGS	NON-LIVING THINGS
1.	1
2.	2.
3.	3.
4.	4.
5.	5.

KENDRIYA VIDYALAYA SANGATHAN, MUMBAI REGION

GRADED WORKSHEET

CLASS: 2 **SUBJECT : EVS** **CHALLENGE A**

Name of the KV :- _____**Lesson :- OUR COUNTRY INDIA**

Name of the Student: _____**Roll No.: -**_____**Section**: _____

Date:_____ **Sign of Teacher :** _____

Q 1 Match column A , column B

National Symbols [A]	Names [B]
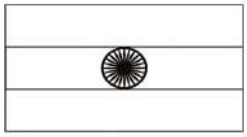	National flower
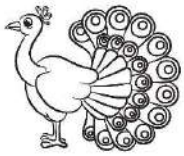	National animal
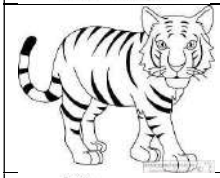	National emblem
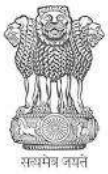	National Fruit
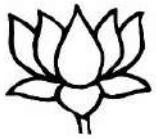	National Flag
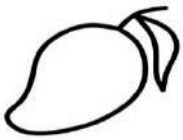	National bird

Q.2 Tick [ ] the correct option :

The National SONG of India is

a) Jana Gana Mana b) Vande Mataram c) Sare Jahan Se Accha Hindustan

Q.3 State true or False .

We sing Jana Gana Mana as our National Anthem. ☐

Q 4 Fill in the blanks with correct option.

a. The name of my country is _____ . (India/ Maharashtra)

b. We celebrate Independence day on _____ .

(15th August/ 26 th Janunary)

c. _____ (Delhi / Mumbai) is the capital of India.

d. Pandit Jawahar Lal Nehru is the first _____ (prime minister/ president) of India.

e. _____ (Rupee /Dinar) is the currency of India

Q 5

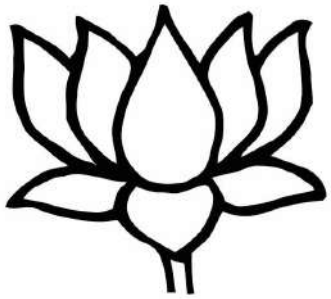

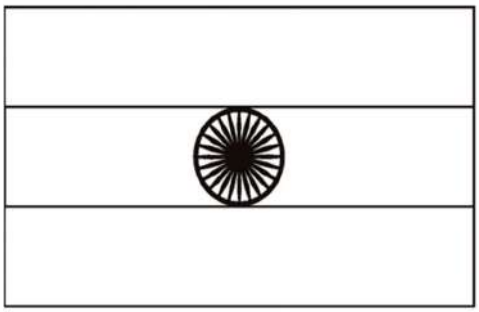

Colour the following pictures.

KENDRIYA VIDYALAYA SANGATHAN, MUMBAI REGION

GRADED WORKSHEET

CLASS: 2 **SUBJECT : EVS** **CHALLENGE B**

Name of the KV :- _____Lesson :- OUR COUNTRY INDIA

Name of the Student: _____Roll No.: -_____Section: _____

Date:_____ **Sign of Teacher : _____**

Q 1 Answer the following questions.

i) What is the capital of India?

Ans: _____

ii) Taj Mahal is located at which city of India?

Ans: _____

iii) Which city is known as the ''Çity of temples''?

Ans: _____

iv) How many Union territories are there in India?

Ans: _____

v) Which festival is celebrated in Punjab?

Ans: _____

Q 2 Fill in the blanks with correct option.

a. The name of my country is _____ . (India/ Maharashtra)

b. We celebrate Independence day on _____ .

(15th August/ 26 th January)

c. _____ (Delhi / Mumbai) is the capital of India.

d. Pandit Jawahar Lal Nehru is the first _____ (prime minister/ president) of India.

e. _____ (Rasgulla/ Idli sambar) is the famous food of Kolkata.

Q.3

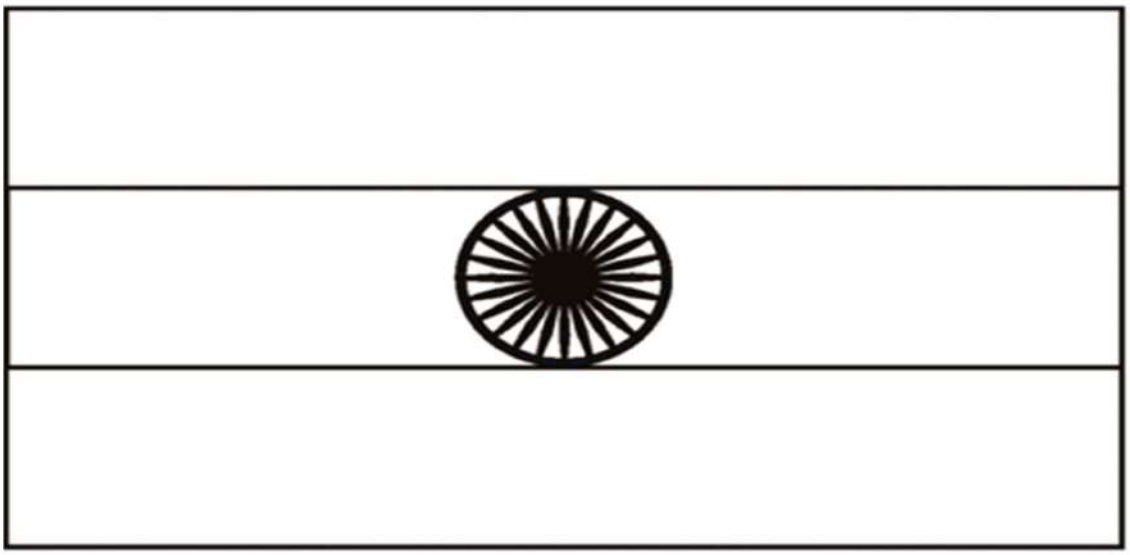

Colour the National flag of India .

India

KENDRIYA VIDYALAYA SANGATHAN, MUMBAI REGION

GRADED WORKSHEET

CLASS: 2 **SUBJECT : EVS** **CHALLENGE – C**

Name of the KV :- _____Lesson :- OUR COUNTRY INDIA

Name of the Student: _____Roll No.: -_____Section: _____

Date:_____ **Sign of Teacher : _____**

Q 1

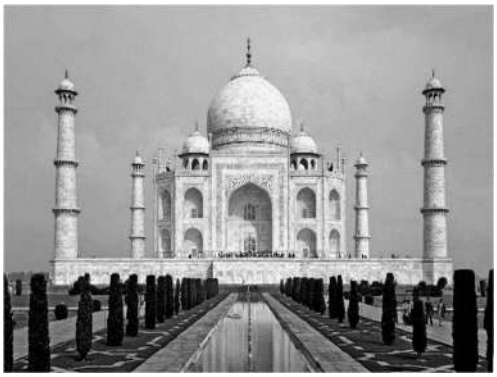

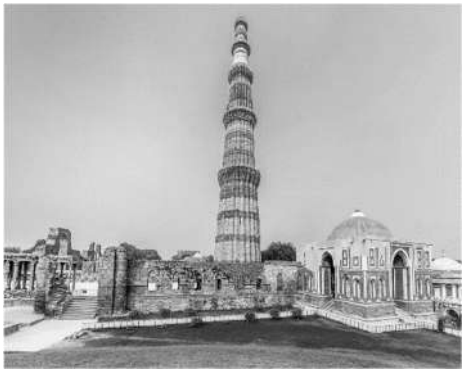

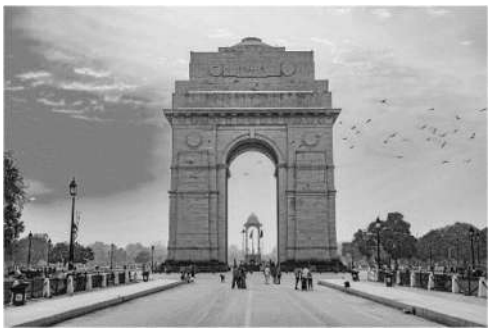

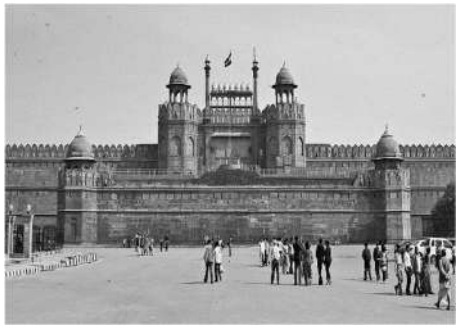

Identify the monuments and write their names in the given box.

Q . 2. Rabindranath Tagore composed our national anthem 'Jana Gana Mana'. In which language did he compose

a) Urdu
b) Marathi
c) Gujarati
d) Bengali

Q . 3. From which state do you belong? Write the name of the state, its capital city, regional language and food.

Ans.

_____

_____

_____

Q. 4. I was a freedom fighter. I was born on 2nd October. you call me 'Father of the nation'.

Guess who am I ? Write my full name.

Ans. _____

Q .5. Riya is very happy because they are going to celebrate a national festival in her school which falls on 15th August. But she cannot remember name of the festival. Help her to remember the name of national festival which falls on 15th August every year.

Ans . _____

Q no 6. Fill in the blanks with proper word given in the help box.

Help box

Diwali	Taj mahal	Rupee	Delhi	28	3 sides	Hindi

India is my country. Its capital city is _____. It has _____ states and official language is _____. The currency of India is _____. One of the main festival celebrated India is _____ . India is surrounded by water from _____. The famous monument in India is _____.

Q. 7. Answer the following

a) Number of spokes in Ashoka chakra - _____

b) Continent in which India lies -_____.

c) National flower-_____

d) National song - _____

Q.8.

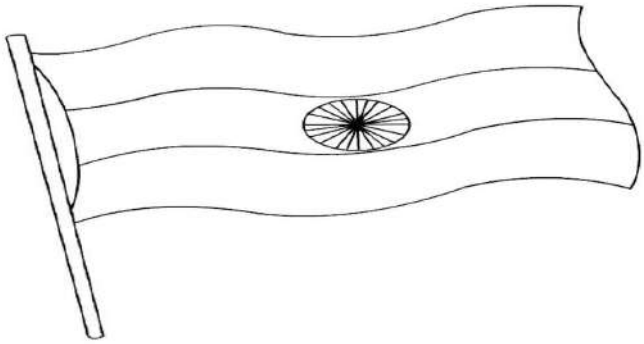

Colour the national flag and write 3 Sentences on it.

Ans.

_____

_____

_____

_____

Q . 9. Which sport is national game of India?

a). Cricket

b). Basket ball

c). Hockey

d). Kabaddi

Q.10 . Which leader is popularly known as 'Chacha' and his birth day is celebrated as 'Children day'.

a) Mahatma Gandhi.

b) Subash Chandra Bose.

c) Jawaharlal Nehru.

d) Dr. B R Ambedkar.

KENDRIYA VIDYALAYA SANGATHAN, MUMBAI REGION

GRADED WORKSHEET

CLASS: 2 SUBJECT : EVS CHALLENGE -A

Name of the KV :- _____ Lesson :- OUR PLANET EARTH

Name of the Student: _____Roll No.: -_____Section: _____

Date:_____ Sign of Teacher : _____

Q1. Choose the correct option.

1)

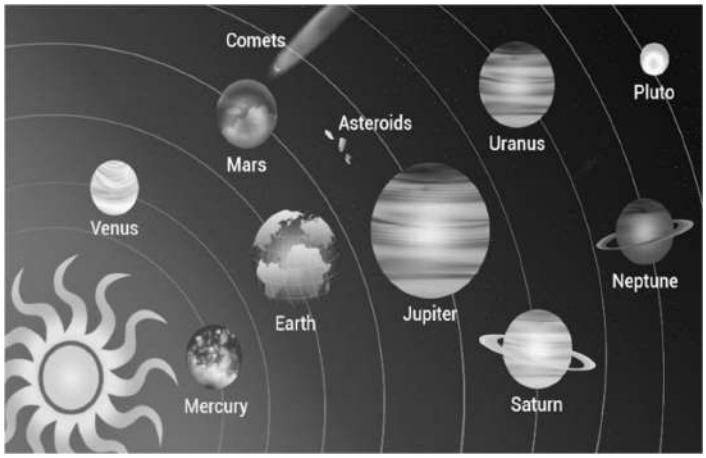

How many planets are there in our solar system?

a) Nine b) seven c) eight d) ten

2)

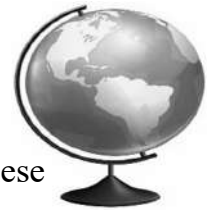

The model of the earth is called a_____

a) Globe b) map c) miniature d) none of these

Q.2. Hey friends!!! Its Riddles time……..Guess who am I?

a) I am blue and green and a little brown. I am a small planet with life all around. _____

Q3. Encircle the odd one out:

a) Jupiter Saturn venus plain

b) Lake river valley pond

Q4. Radha is trying to match the following columns. Help her in doing so correctly.

A	B
High hillls are called	Plain
Water surrounded by land	Mountains
Land covered with sand	Desert
Flat lands	Lake

Q5. Let's find out different planets of our solar system. Complete the following using correct letters—

a) M___R C U ___ Y

b) J U___I T___R

c) S A___U___N

d) E___ R ___ H

Q6.

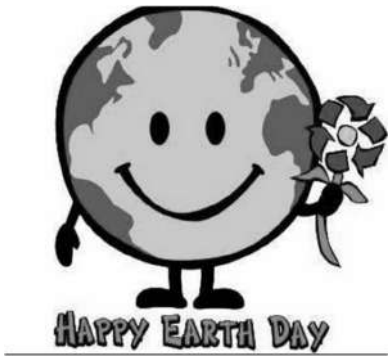

Which day is celebrated as the Earth Day ?

A) 22 September b) 23 March c) 22 April d) 15 April

KENDRIYA VIDYALAYA SANGATHAN, MUMBAI REGION

GRADED WORKSHEET

CLASS: 2 SUBJECT : EVS CHALLENGE – B

Name of the KV :- _____Lesson :- OUR PLANET EARTH

Name of the Student: _____Roll No.: -_____Section: _____

Date:_____ Sign of Teacher : _____

Q1. Tick the correct option-

1)

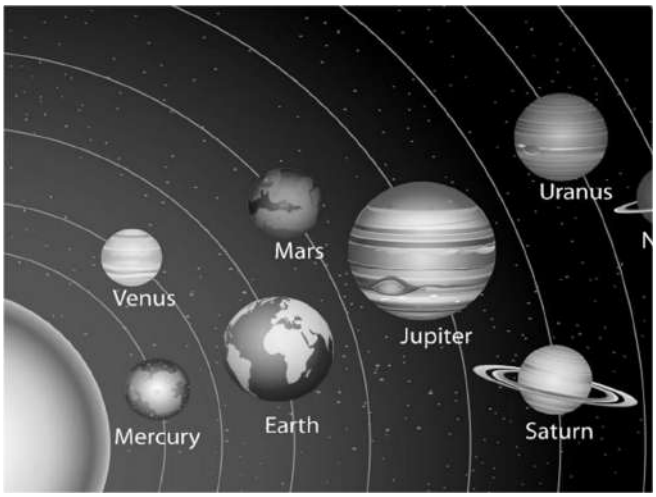

Which is the correct position of the earth?

a) First b) second c) third d) fourth

Q2. Which is the hottest planet in our solar system? _____

a) Venus b) Saturn c) Jupiter d) Neptune

Q3. Unscramble the words-

a) The earth is of this shape_____(UDORN)

b) This covers about three fourth's surface of earth_____(ARTEW)

Q4. Write one word for the following-

a) A large area of dry land covered with sand_____

b) Flat lands are called_____

c) The low lands between the hills or mountains_____

Q5. Look at the pictures and write their names.

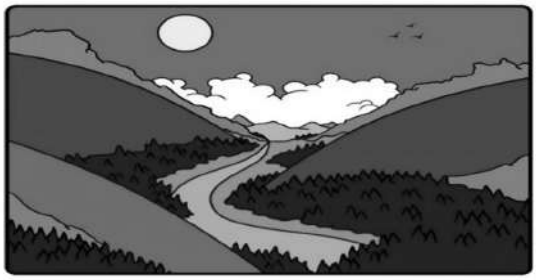

_____

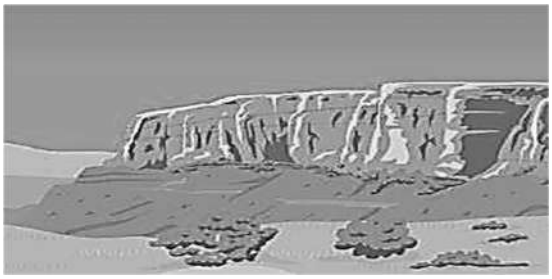

_____

Q6. Put an oval around the names of five landforms.

M	O	U	N	T	A	I	N	S	X
A	B	X	Z	V	A	L	L	E	Y
D	R	S	A	M	K	B	C	V	P
X	B	H	I	L	L	S	Q	N	L
Z	O	N	T	P	R	D	H	T	A
P	L	A	T	E	A	U	J	L	I
A	V	K	W	X	F	I	Q	S	N

Q7. Tick the correct option.

a) Earth is round/flat in shape.

b) A plain/desert is a very dry and sandy area.

c) Air/land surrounds the earth.

d) Water in lakes/oceans is salty.

Q8. Write a slogan on 'SAVE EARTH'.

Q.9 . The movement of the Earth on its axis is called_____

Q 10. What should you do to save our Earth?

_____

Q 11. How man has caused damage to the earth?

_____

KENDRIYA VIDYALAYA SANGATHAN, MUMBAI REGION

GRADED WORKSHEET

CLASS: 2 SUBJECT : EVS CHALLENGE – C

Name of the KV :- _____Lesson :- OUR PLANET EARTH

Name of the Student: _____Roll No.: -_____Section: _____

Date:_____ Sign of Teacher : _____

---

1) What is the model of earth is known as?

Ans: _____

2) What is the shape of earth look alike?

Ans: _____

3) Which is the largest ocean on the earth?

Ans: _____

4) What is the percentage of water on our earth?

Ans: _____

5) Which is the highest mountain?

Ans: _____

6) Write name of sources of water found on earth?

Ans: _____

7) What is a hill?

Ans:_____

8) Name two platforms where we grow crops?

Ans:_____

9) Why is life possible on the earth?

Ans:_____

10)

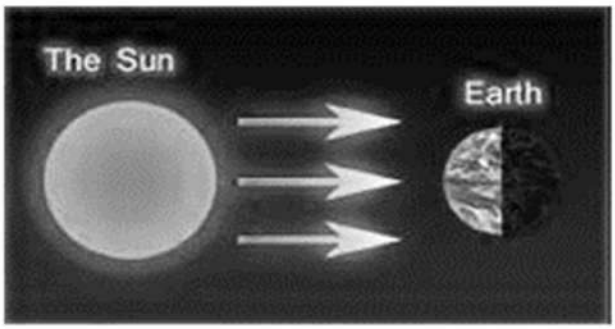

Which side of the earth will have morning and which side will have night?

Ans:_____

11) Name all the continents.

Ans:_____

12) Name the largest country in the world?

Ans:_____

13) Underline the odd one out. Give reasons.

Mercury, Venus, Moon, Earth

Ans:_____

14) Read the passage and answer the following questions

Rajni : Three fourth part of the earth is covered with water. Due to this the Earth appears blue in colour . So, it is also called the blue planet.

Ajay : You know , Water is found in various water bodies such as rivers , lakes, ponds, streams , seas, and oceans. Rain is the main source of water. Rain water gets collected in rivers, lakes and oceans and also deep into the ground.

Rajni : Our natural environment is made up of land , air and water. Our environment must be clean and pure. Some people make the rivers and land dirty by throwing wastes like plastics etc. It is harmful for life on the earth . We should plant more and more trees to make our earth a beautiful place to live in.

1. What part of our planet is covered with water?
   a) Half b) Quarter c) Three-fourths d) whole earth
2. The main source of water is
   a) Rivers b) Rain c) Tap water d) Well
3. According to Ajay what are the different sources of water on the earth?

   _____

   _____
4. The rain water gets collected in
   a) _____
   b) _____
   c) _____
5. The main concern of Rajni is
   a) Rain water goes deep in earth
   b) People make rivers and land dirty
   c) People cut tree.
6. How can we make our earth a beautiful place to live in?

   _____

   _____

KENDRIYA VIDYALAYA SANGATHAN, MUMBAI REGION

GRADED WORKSHEET

CLASS: 2 **SUBJECT : EVS** **CHALLENGE - A**

Name of the KV :- _____Lesson :- RE-CREATION

Name of the Student: _____Roll No.: -_____Section: _____

Date:_____ Sign of Teacher : _____

Q.1

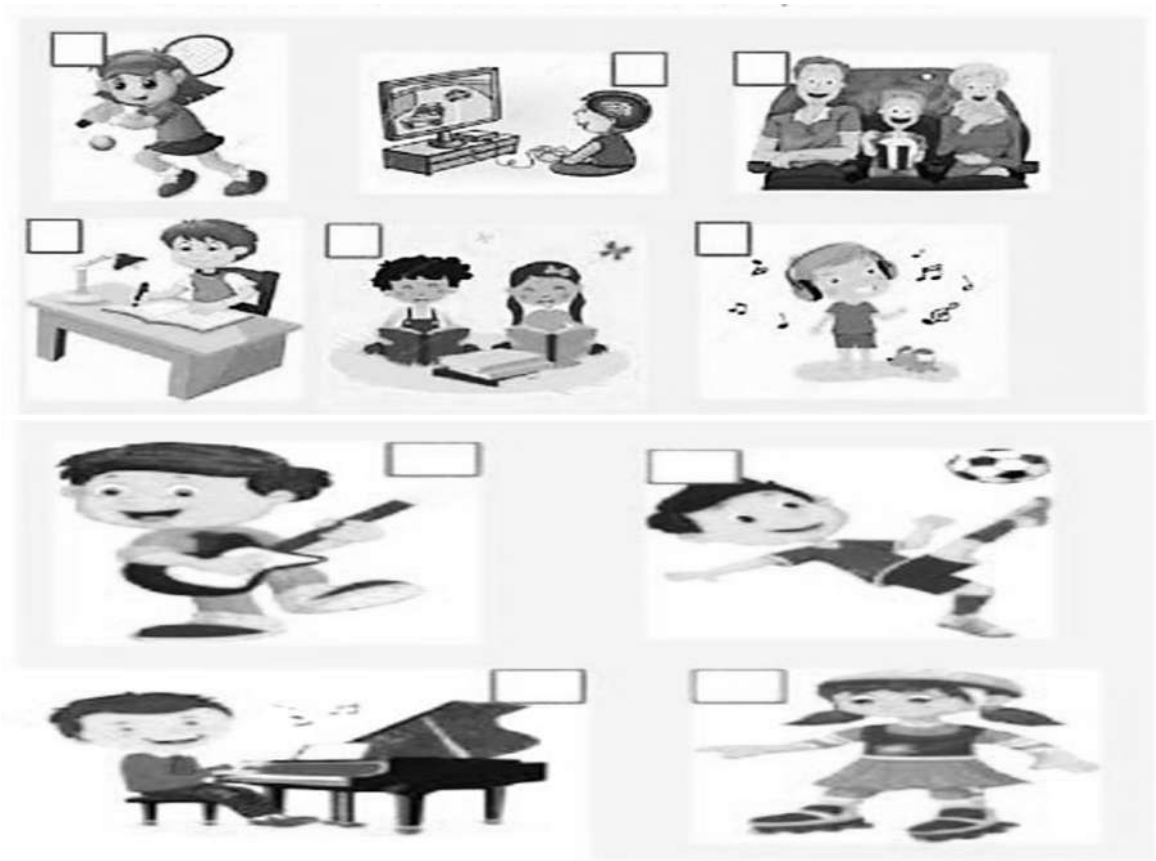

Cross (×) outdoor activities given in following pictures.

Q.2. Write true or False.

a) Recreation makes us feel tired. _____

b) Playing different games keeps us healthy. _____

c) All work and no play makes us dull. _____

Q 3. Choose correct option .

a.

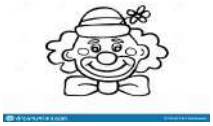

…….Helps our mind to relax. (games / work)

b.

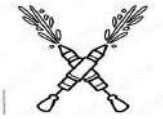

_____ makes us laugh in circus. (Clown / set)

c. Holi is the festival of _____ (Food/ Colour)

d.

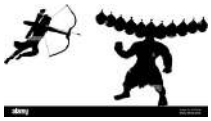

Dussehra is celebrated to mark _____ _____ (Victory of Lord Ram / harvest festival)

Q.4

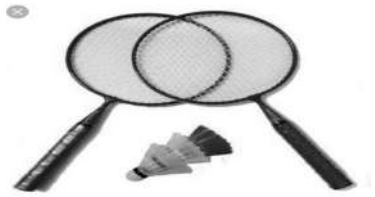

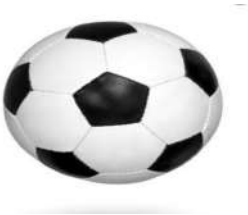

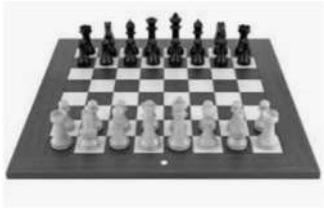

Observe the following pictures and write correct answers.

Anandi want to play these games which games these are..

(chess, hockey, badminton, football, ludo)

1_____ 2. _____ 3. _____

Q.5.

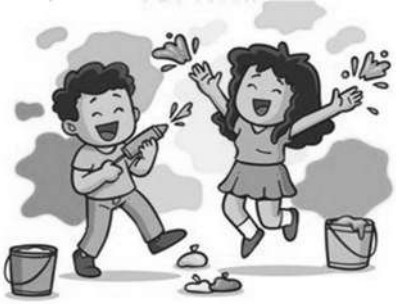

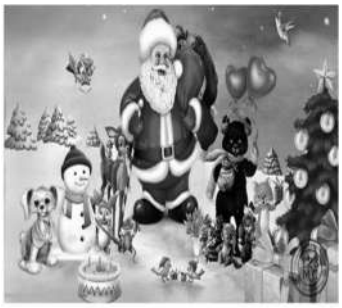

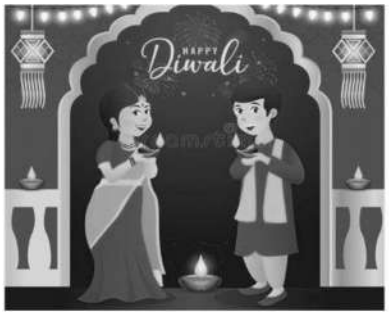

Identify the names of following festivals.

(Christmas, Diwali, Holi, Onam)

1._____ **2.** _____ **3.** _____

KENDRIYA VIDYALAYA SANGATHAN, MUMBAI REGION

GRADED WORKSHEET

CLASS: 2 **SUBJECT : EVS** **CHALLENGE - B**

Name of the KV :- _____Lesson :- RE-CREATION

Name of the Student: _____Roll No.: -_____Section: _____

Date:_____ Sign of Teacher : _____

Q1. Write what you like and what you don't like doing

a) I like _____ c) I don't like _____

b) I am fond of _____ d) I really like _____

Q 2 . List four festivals that you celebrate with your family :

_____ _____

_____ _____

Q 3.

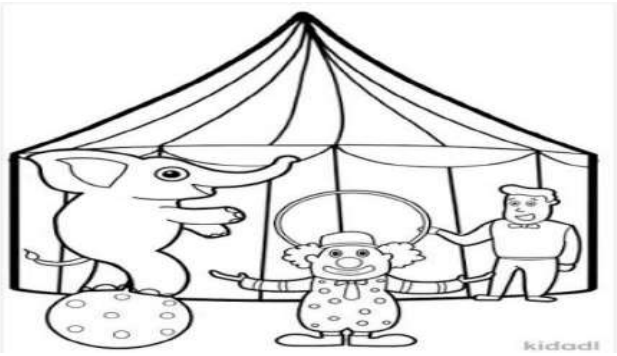

Name the given place of recreation and colour it

_____

Q4. Name two games that you like the most :

_____ _____

Q.5 Match the following :

1. EID	a) The festival of colours
2. DIWALI	b) The birth of Sikh Guru
3. NAVRATRI	c) Festival of lights
4. GURUPARVA	d) Celebrated by Muslims
5. HOLI	e) Celebrated for nine days

Q.6 Rani knows that the three National festivals of India , Independence day, Gandhi Jayanti, Republic Day. Help her to know correct dates.

a) _____ is celebrated on 26th January.

b) _____ is celebrated on 15th August.

c) _____ is celebrated on 2nd October.

Q 8.

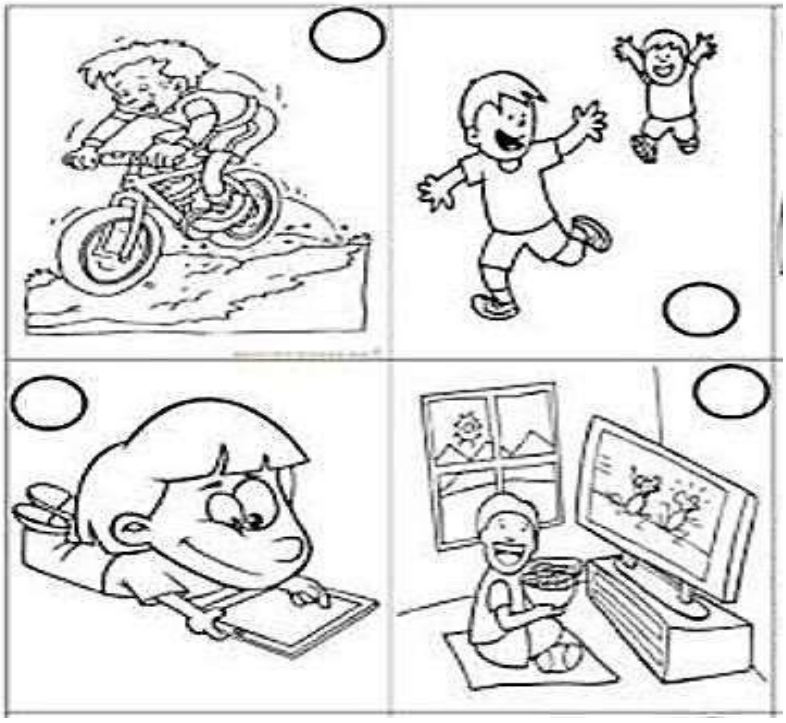

Write the numbers in the pictures according to given instructions :

1. Running
2. Watching a TV
3. Playing with a tablet
4. Riding a bicycle

Q.9 Match the harvest festivals with the states .

FESTIVAL	**STATES**
Bihu	Punjab
Lohri	Kerala
Onam	Tamil Nadu
Pongal	Assam

KENDRIYA VIDYALAYA SANGATHAN, MUMBAI REGION

GRADED WORKSHEET

CLASS: 2 **SUBJECT : EVS** **CHALLENGE - C**

Name of the KV :- _____Lesson :- RE-CREATION

Name of the Student: _____Roll No.: -_____Section: _____

Date:_____ Sign of Teacher : _____

Q.1 Write the answers of following questions.

a)

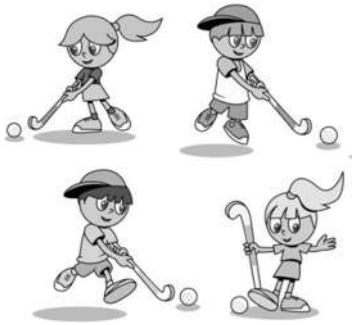

Name the National game of our Country. How many players are there in a hockey team?

_____

b) Team spirit in games. Name any four games which we play as a team.

_____

_____

_____

_____

Q.2

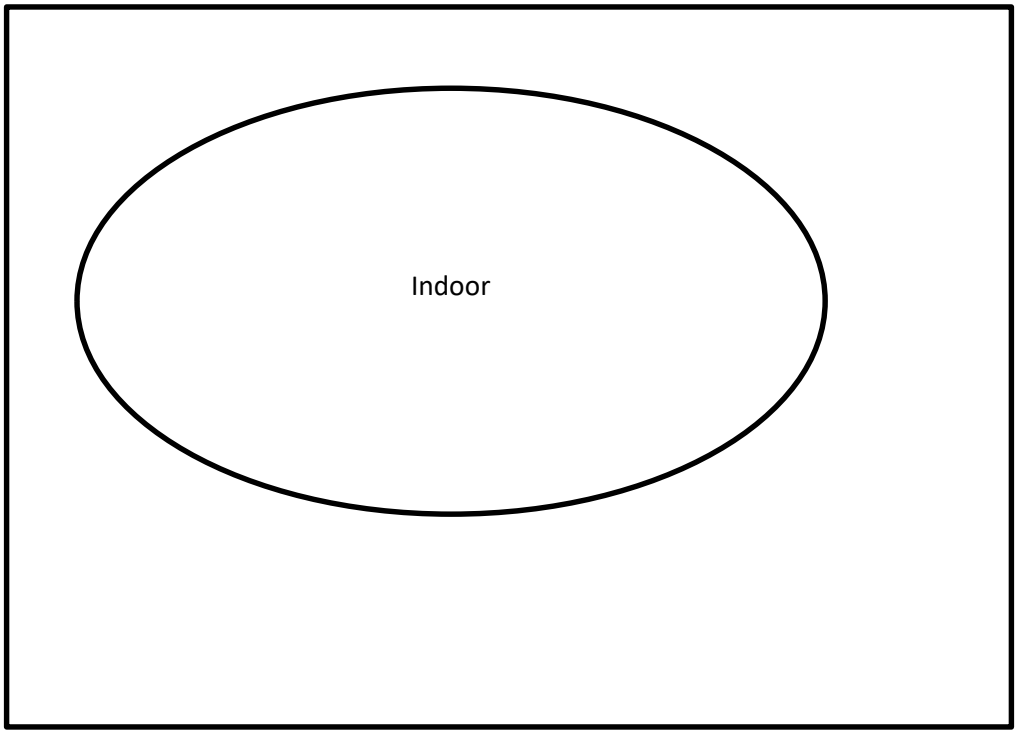

Help Anand to find out which of the following games are indoor and which ones are outdoor.

Foot ball Carrom Ludo Kho Kho Birthday Party

Racing Swimming Cricket POLO Kabaddi

Outdoor

Q.3

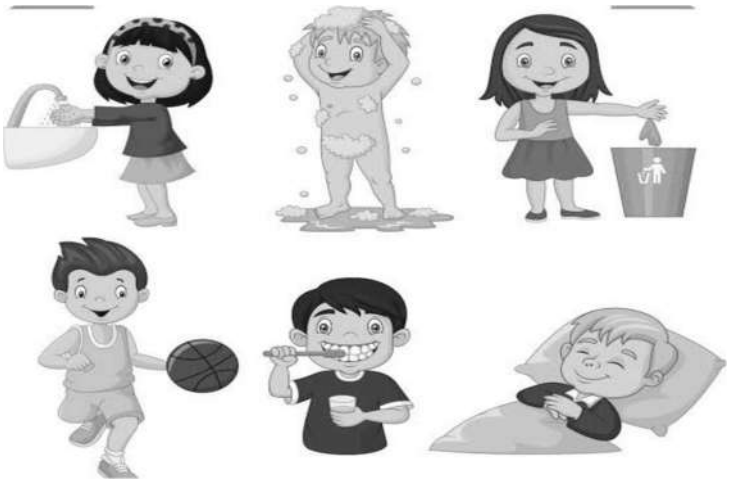

Gita, Nita , Rita and Sonu, Monu and Tonu having all good habits, watch the given picture and write which good habits have seen among these kids.

_____

_____

_____

_____

_____

_____

Q.4 What do you do when you feel tired or get bored in your daily routine?

_____

_____

_____

_____

_____

KENDRIYA VIDYALAYA SANGATHAN, MUMBAI REGION

GRADED WORKSHEET

CLASS: 2 **SUBJECT : EVS** **CHALLENGE - A.**

Name of the KV :- _____Lesson :- SAFETY RULES

Name of the Student: _____Roll No.: -_____Section: _____

Date:_____ Sign of Teacher : _____

Q.1

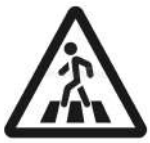

Observe the following pictures and write correct answers.

Zebra crossing, hospital, stop, mobile not allowed,

1. _____

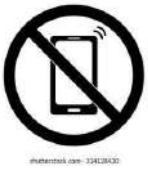

2. _____

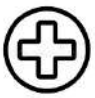

3. _____

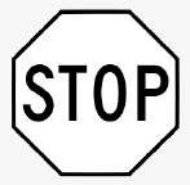

4. _____

Q.2. Match the following pairs.

1. Zebra crossing. 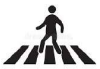

2 Antiseptic cream. 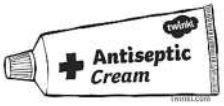

3. Immediate help.

4. In a queue. 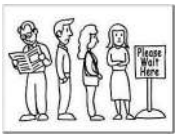

a. First aid 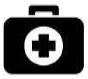

b. Get in a bus 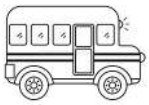

c. cross the street

d. apply on cut and wound

Q.3

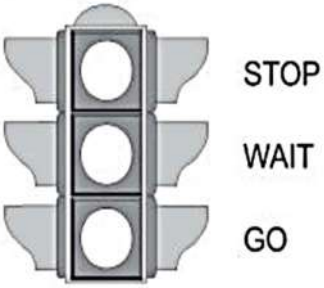

Color the Traffic light by using perfect colors and fill the given blanks with suitable options.

The red light says _____ .

The Yellow Light says _____.

The Green light says _____.

Q 4. Tick the correct options.

1) How many colors are there in Traffic light.

A) one. B) Two. C) Three

2) We should play …… .

A) On the road. B) In the park. C) in kitchen

3) We should Cross the road at…….

A) busy way. B) zebra crossing. C) center of the road

4) We should not play with……..

A) Knife. B) toys. C) games.

Q.5 Have you ever seen a First Aid Box? Draw a first aid box and try to name some things available in it.

KENDRIYA VIDYALAYA SANGATHAN, MUMBAI REGION

GRADED WORKSHEET

CLASS: 2 **SUBJECT : EVS** **CHALLENGE - B**

Name of the KV :- _____**Lesson :- SAFETY RULES**

Name of the Student: _____**Roll No.:** -_____**Section**: _____

Date:_____ **Sign of Teacher :** _____

Q1.

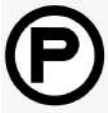

Select the meaning of given sign-

a) Parking allowed b) No Parking c) Do as you like

Q2.

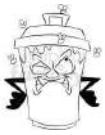

Dustbin should be kept covered to keep away –

a) Butterfly b) snakes c) bees d) houseflies.

Q.3

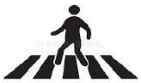

We should always keep on the ……. side of the road.

(right / left/ center)

Q4. We should use _____ to cross road .

(zebra crossing/ elephant crossing)

Q5.

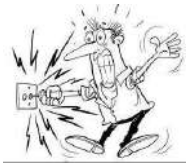

You might get electric shock if you touch any electrical appliance with

_____(Wet hand / wooden scale)

Q 6. Rani's teacher told that , Look both ways while crossing the road . Why did teacher said so?

a) To avoid accident b) to meet accident c) for fun

Q7.

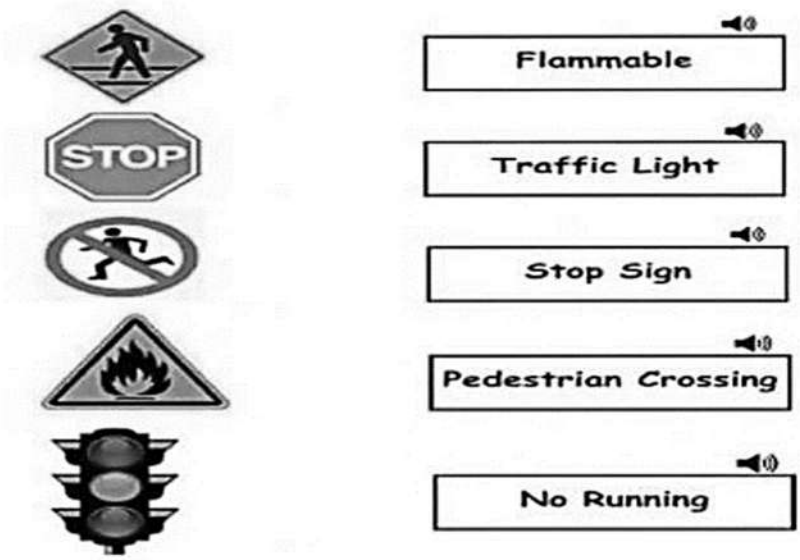

Draw a line from the safety sign to the correct label :

Q8. Unscramble the words given in the bracket to fill in the blanks.

a) Red light on the traffic signal says _____(tops).

b) We should follow _____ rules . (fsetya)

c) We should not _____ the bus driver. (brditus)

Q.9 List some items which should be kept in the First Aid Box.

_____

_____

KENDRIYA VIDYALAYA SANGATHAN, MUMBAI REGION

GRADED WORKSHEET

CLASS: 2 **SUBJECT : EVS** **CHALLENGE - C**

Name of the KV :- _____Lesson :- SAFETY RULES

Name of the Student: _____Roll No.: -_____Section: _____

Date:_____ Sign of Teacher : _____

Q.1 Write the answers of following questions.

A) Why should we follow Safety rules ?

_____

_____

B) Explain two activities that can be harmful to you ?

_____

_____

Q.2

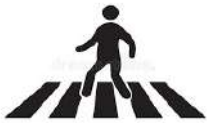

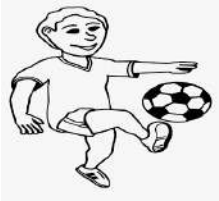

Write two safety measures you should take while walking on a road.

_____

_____

_____

_____

Q.3

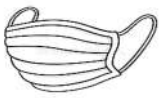

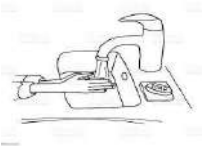

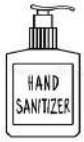

Observe the above picture and Explain the safety rules and precautions related to COVID 19.

Answer :--

_____

_____

_____

_____

Q.4 Who AM I ?

a) I ask the traffic to wait _____

b) I am the path to be walked on whenever you are walking on the road.

_____

c)

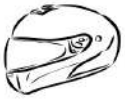

I am friend of motorcycle driver and keep his head safe. …….

d) I am the box having things to be used when you cut your finger. 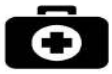

_____

Q.5

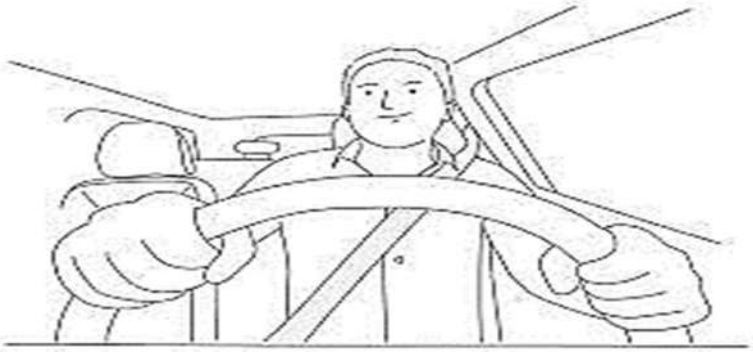

While driving a ……a person should wear safety belt for his ……

Colour the safety belt.

KENDRIYA VIDYALAYA SANGATHAN, MUMBAI REGION

GRADED WORKSHEET

CLASS: 2 **SUBJECT : EVS** **CHALLENGE - A.**

Name of the KV :- _____**Lesson :- MAP READING**

Name of the Student: _____**Roll No.:** -_____**Section**: _____

Date:_____ **Sign of Teacher :** _____

Q.1

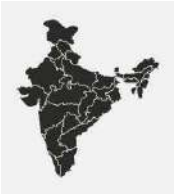

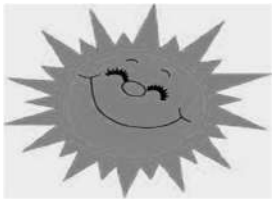

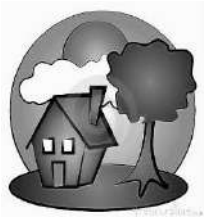

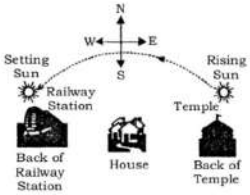

Fill in the blanks with the words given in the bracket.

(direction map rises east reach sun)

a) _____ help us to find a place.

b) _____ is a drawing of a place on paper.

c) The Sun rises in the _____.

d) The _____ sets in the west.

e) Direction helps us to _____ a place.

2.

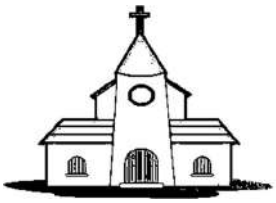

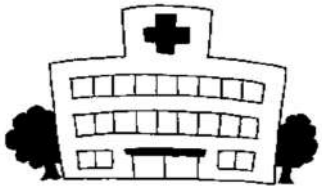

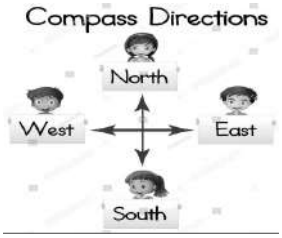

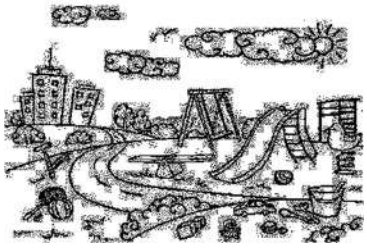

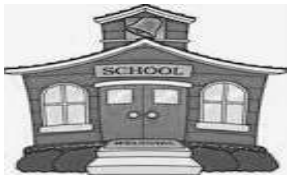

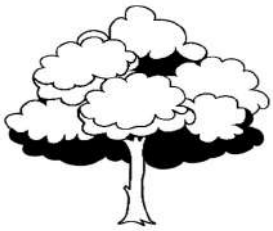

Choose the correct answer after looking at the picture.

a) The church is in _____ direction. (north / south)

b) The park is in _____ direction. (west / east)

c) The school is in _____ direction. (north/ south)

d) The hospital is in _____ direction. (west/ east)

e) The tree is in _____ direction. (north/south)

KENDRIYA VIDYALAYA SANGATHAN, MUMBAI REGION

GRADED WORKSHEET

CLASS: 2 **SUBJECT : EVS** **CHALLENGE - B**

Name of the KV :- _____Lesson :- MAP READING

Name of the Student: _____Roll No.: -_____Section: _____

Date:_____ **Sign of Teacher : _____**

1.

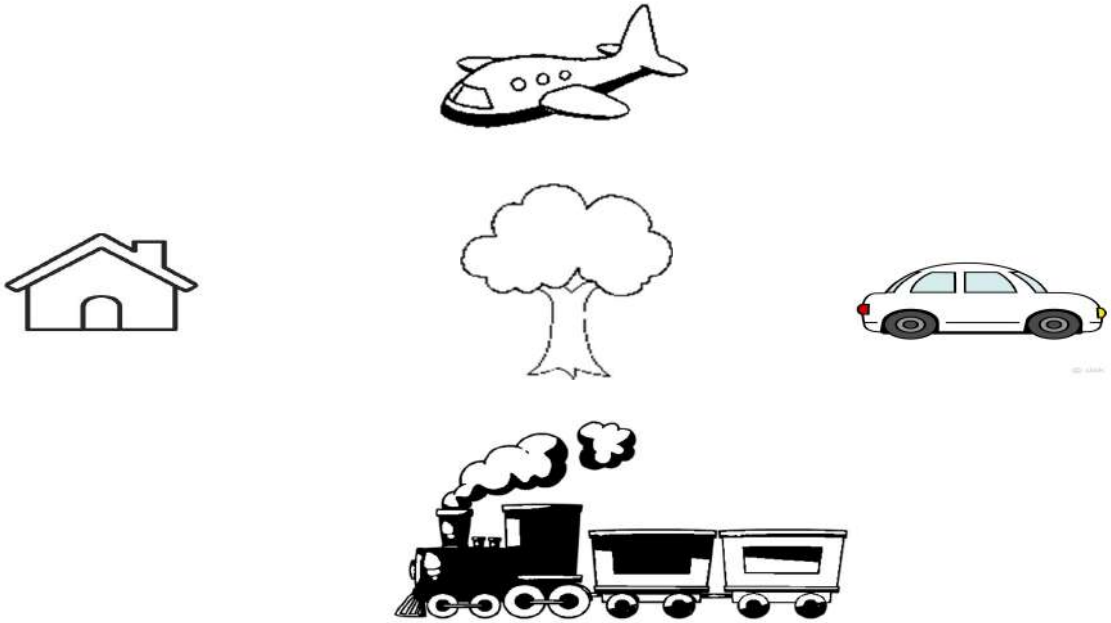

Study the below picture and complete the sentences by using the words given in the box.

North	South	East	West

The tree is in the centre of all the things which are in different directions. You have to find the direction of each object in relation to the tree.

- The aeroplane is to the _____ of the tree.
- The house is to the _____ of the tree.
- The car is to the _____ of the tree.
- The train is to the _____ of the tree.

2.

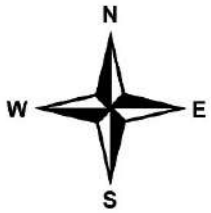

Observe the picture and fill in the blanks.(Hint: The directions are shown as N –North, E-East , W-West and S-South)

1----------,----------,----------,---------- are the four major directions.

2.East is opposite to ----------

3. North is opposite to----------

3.

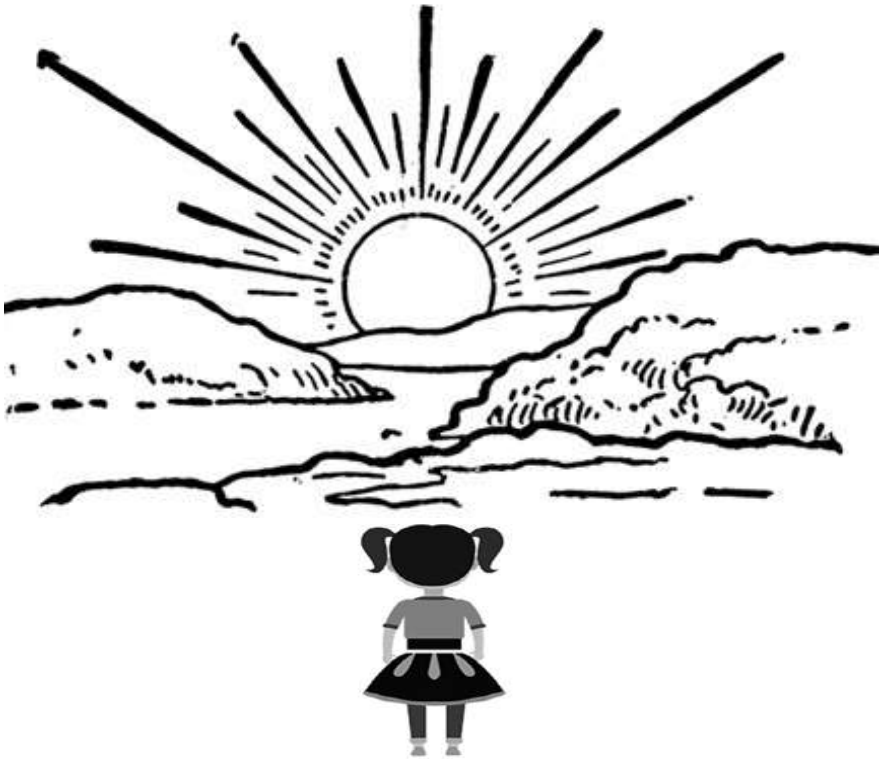

If Riya is standing facing the sun find the direction as given in the sentences.

i) The direction in front of Riya is _____

ii) The direction behind Riya is _____

iii) The direction to left of Riya is_____

iv) The direction to right of Riya is _____

4.

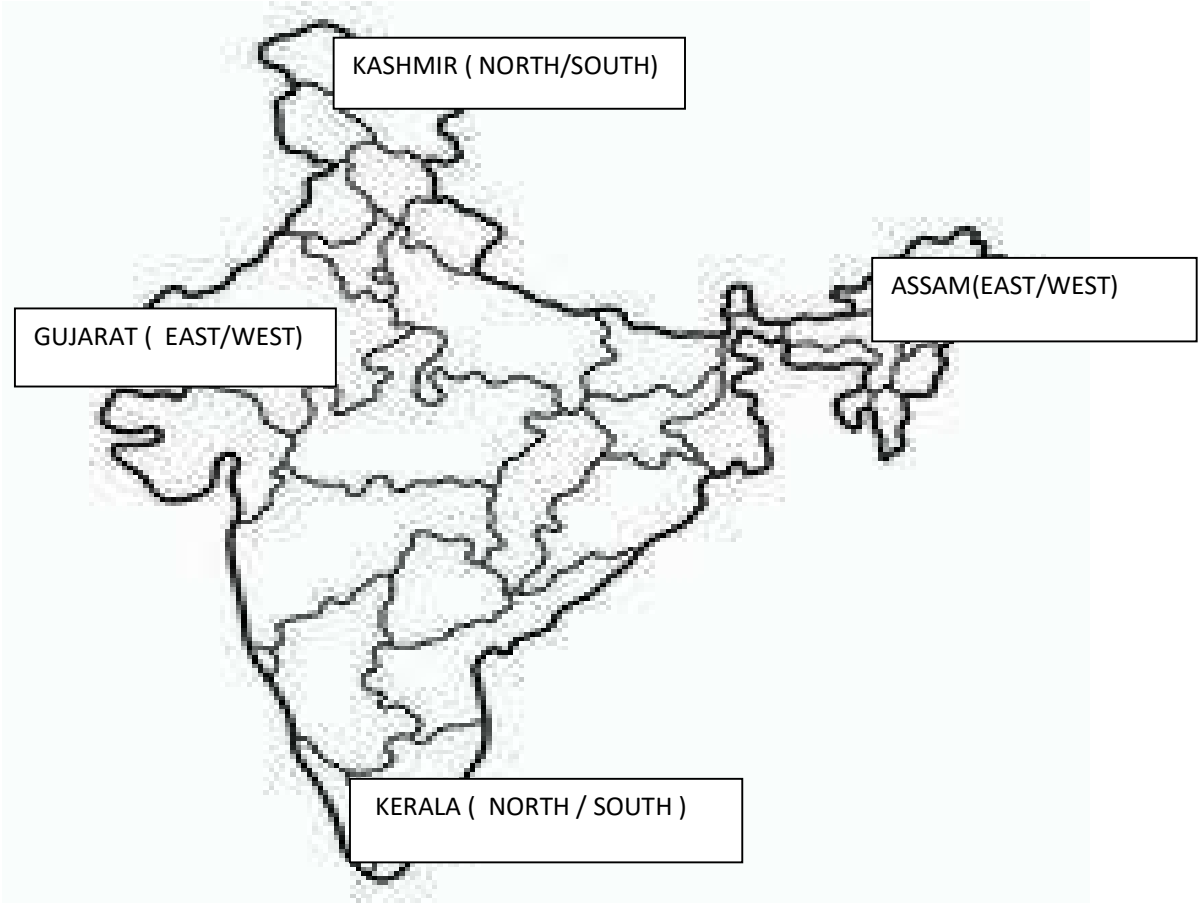

Observe the map of India and circle the correct option of the states given.

KENDRIYA VIDYALAYA SANGATHAN, MUMBAI REGION

GRADED WORKSHEET

CLASS: 2 **SUBJECT : EVS** **CHALLENGE - C**

Name of the KV :- _____Lesson :- MAP READING

Name of the Student: _____Roll No.: -_____Section: _____

Date:_____ Sign of Teacher : _____

Q.1

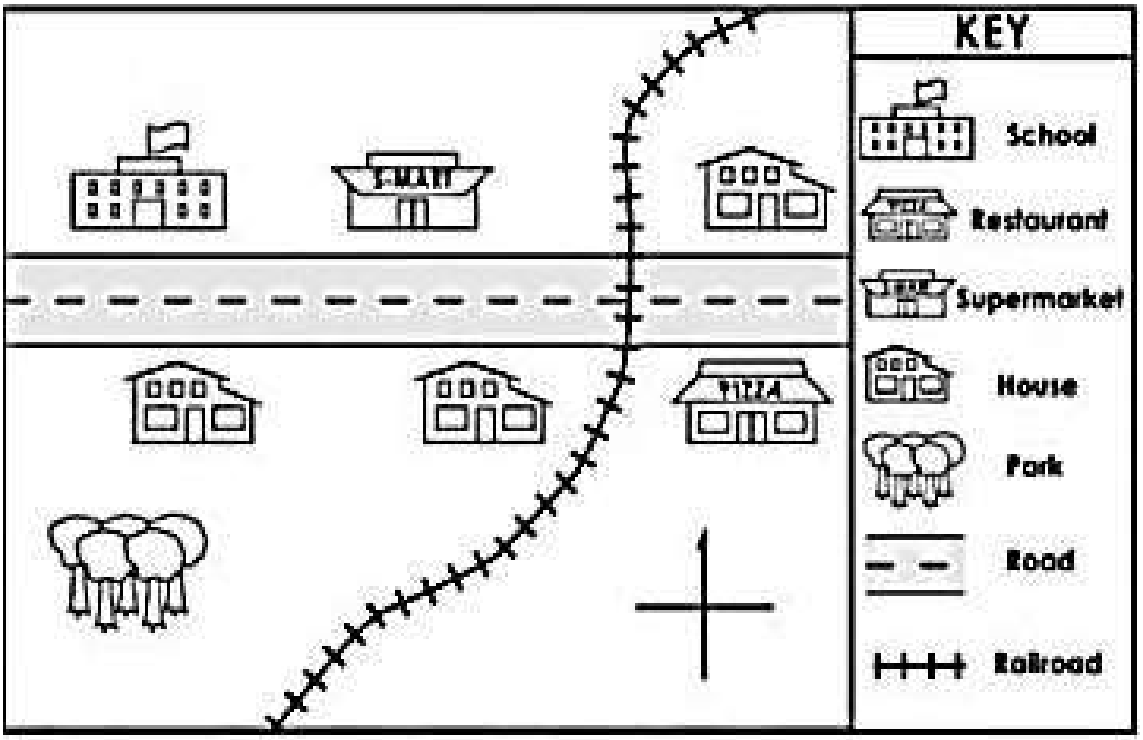

Reading a Map.

Delhi street .

1.Underline the title of the map with black colour.

2. Write N,S,W,S,E on the compass rose.

3.Trace the rail road with purple.

4.Colour the park green.

5. Colour the school red.

6. Colour the mart brown.

7.Colour the pizza hut yellow.

8.Colour the road pink.

9. Lable the road Delhi Street.

10. Colour the house south of the road blue.

11. Colour the house north of the road orange.

Q. 2.

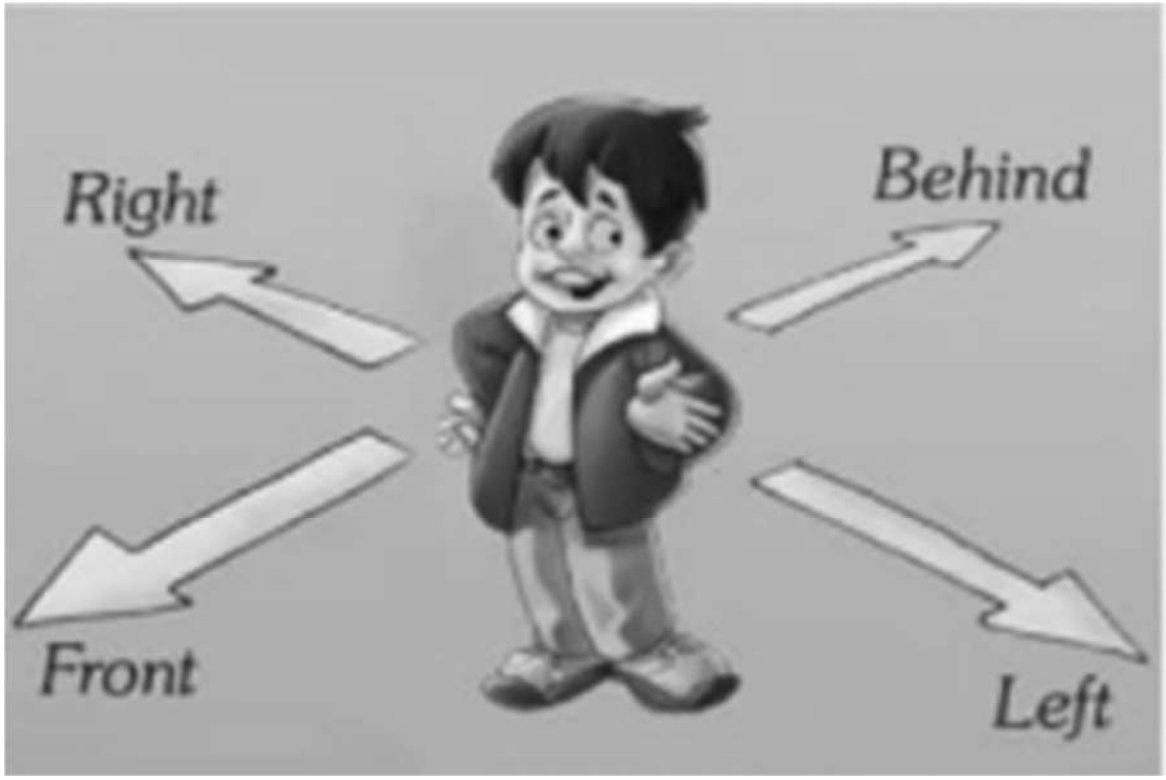

Sourabh is standing facing towards NORTH. Help Sourabh to find the other directions. Fill in the given blanks.

1. When Sourabh stretches his **right hand** ,direction pointed by him is ----------
2. When Sourabh stretches his **left hand** ,direction pointed by him is----------
3. Sourabh is **facing** towards……...
4. Direction at **back** of Sourabh is ----------

Q.3.

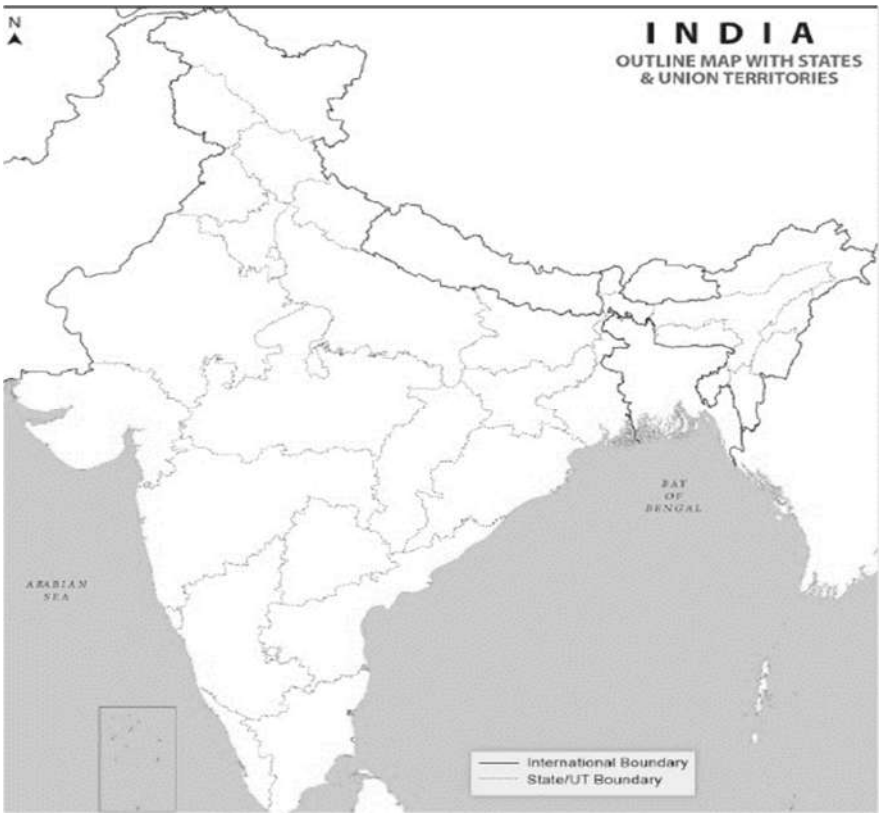

Observe the picture and complete the sentence given below-

a) There are …… main directions. (two/ four)

b) On the map top side is …….. (north/ south)

c) The map is of our country…….. (China/ India)